Year 2 Units of Measurement:

Mass

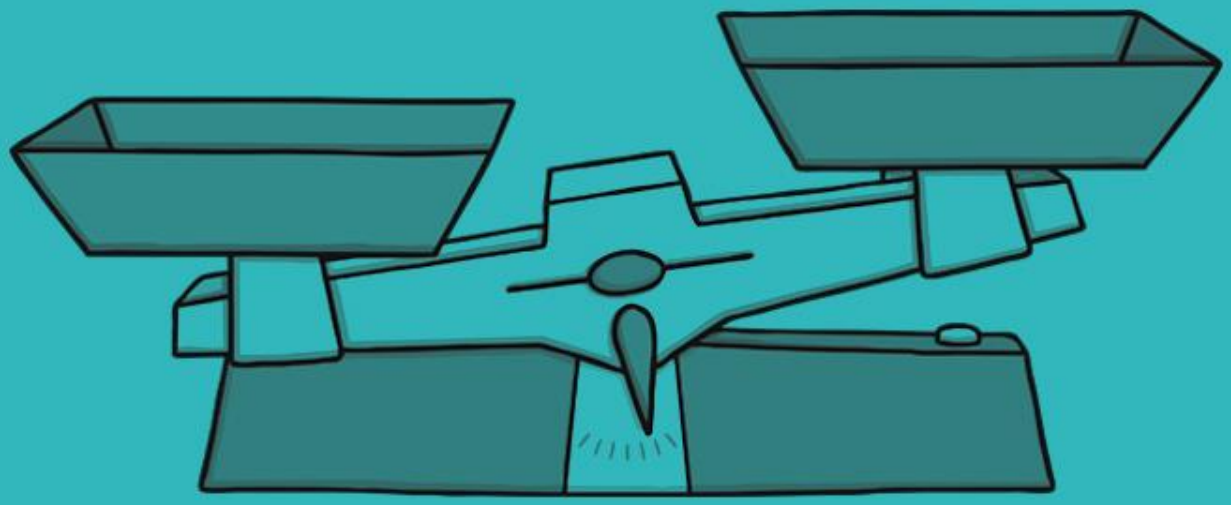

twinkl

twinkl
Quality Standard Approved

Learning Objective

- To identify and compare the mass of objects using balance scales.

Success Criteria

- I can identify the mass of objects by counting uniform informal units.
- I can compare the mass of objects using uniform informal units.

twinkl.com

Mass

the same as

heavier

heaviest

less than

more than

lighter

lightest

equal to

twinkl.com

Find and compare the mass of the objects.

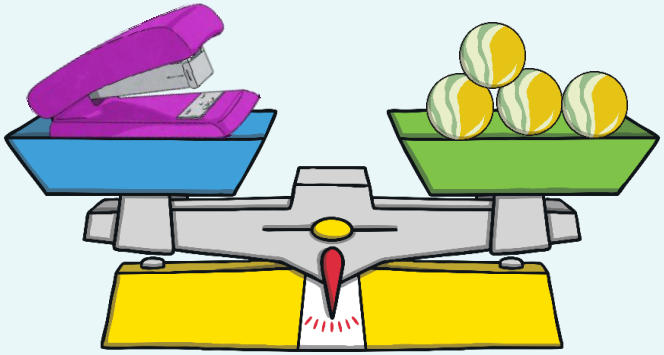

The stapler weighs ___4___ marbles.

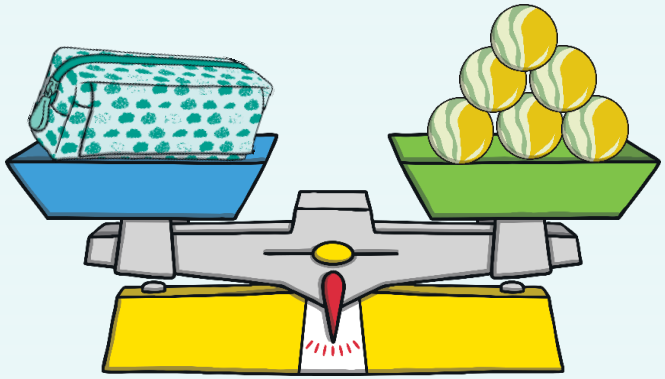

The pencil case weighs ___6___ marbles.

The stapler is ___lighter___ than the pencil case.

twinkl.com

Find and compare the mass of the objects.

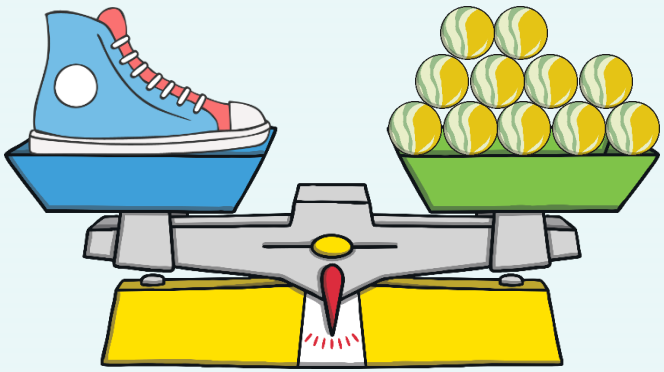

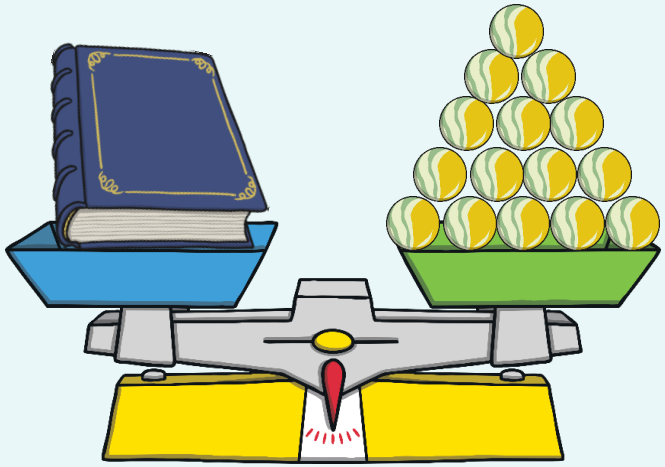

The shoe weighs ___11___ marbles.

The book weighs ___15___ marbles.

The book is ___heavier___ than the shoe.

twinkl.com

Find and compare the mass of the objects.

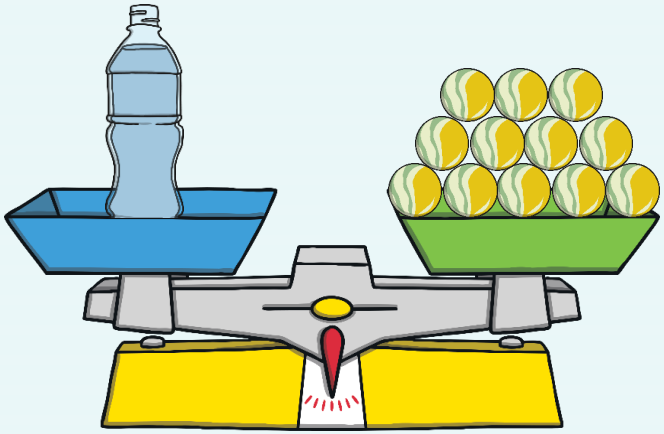

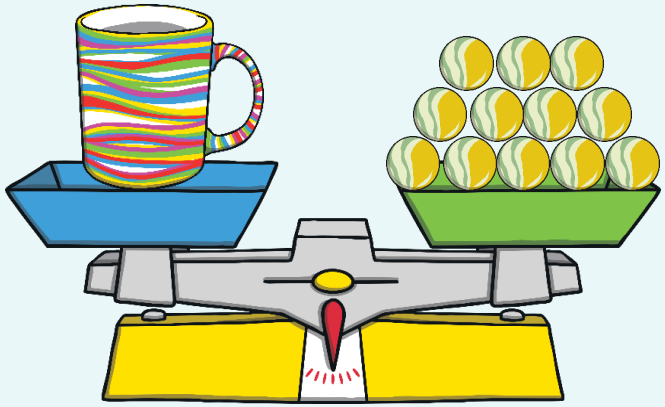

The bottle weighs __12__ marbles.

The mug weighs __12__ marbles.

The mug is __the same as__ the bottle.

twinkl.com

Find and compare the mass of the objects.

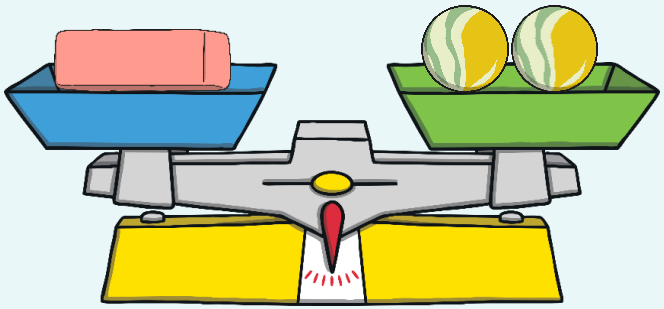

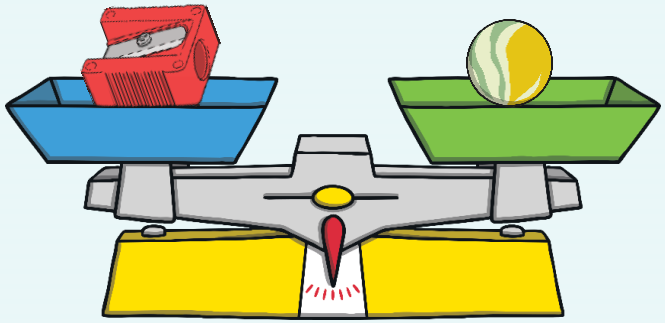

The eraser weighs __2__ marbles.

The sharpener weighs __1__ marble.

The eraser is __heavier__ than the sharpener.

twinkl.com

Find and compare the mass of the objects.

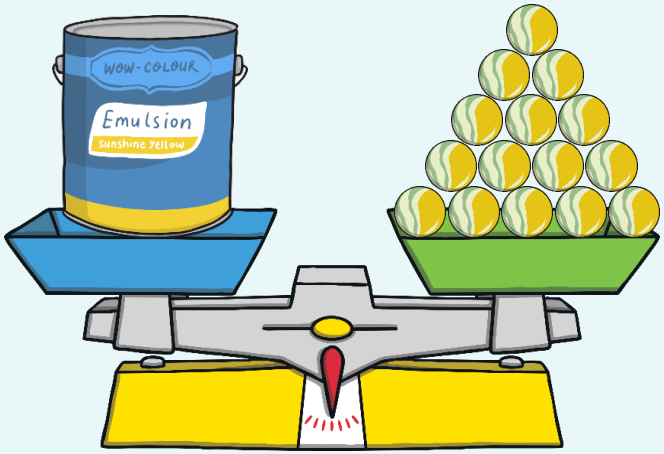

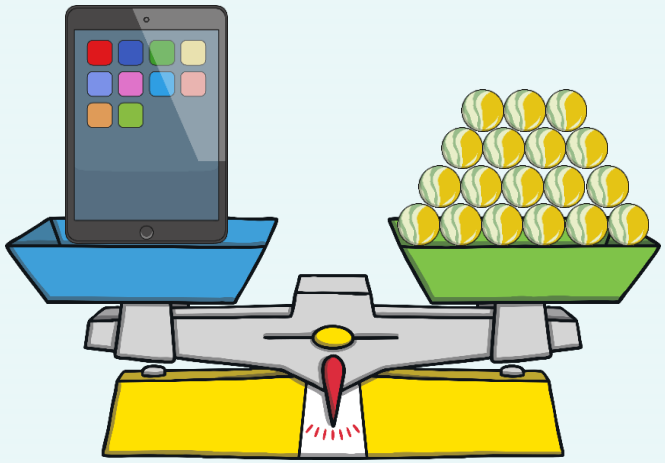

The paint tin weighs **15** marbles.

The tablet weighs **18** marbles.

The tablet is **heavier** than the paint tin.

twinkl.com

Find and compare the mass of the objects.

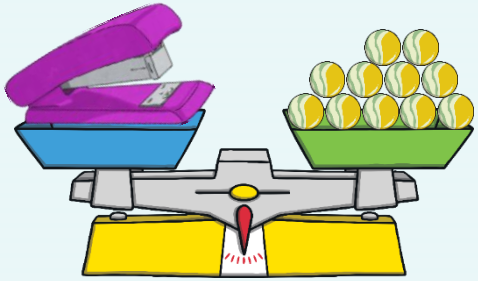

The stapler weighs **11** marbles.

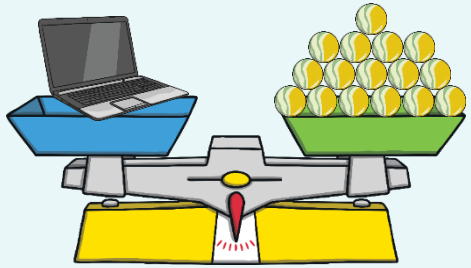

The laptop weighs **16** marbles.

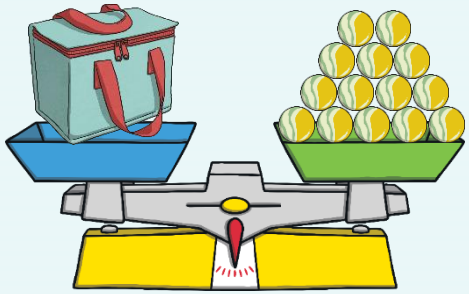

The lunch box weighs **14** marbles.

The stapler is the **lightest**.

The laptop is the **heaviest**.

twinkl.com

twinkl

twinkl
Quality Standard
Approved