Lesson 5

WALT: Multiply by 4
S2S: I can

- represent groups of 4 in different ways
- count on in 4s
- multiply by 5

1. Complete the multiplications

Complete the sentences.

a)

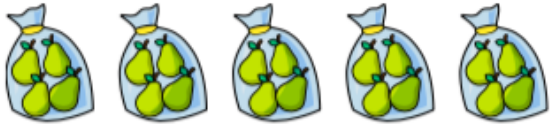

There are ☐ bags of pears.

There are ☐ pears in each bag.

There are ☐ pears in total.

b)

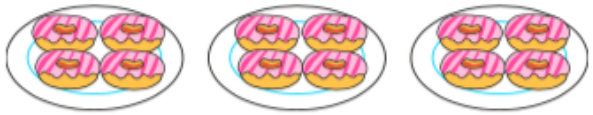

There are ☐ plates.

There are ☐ doughnuts on each plate.

There are ☐ doughnuts in total.

2.

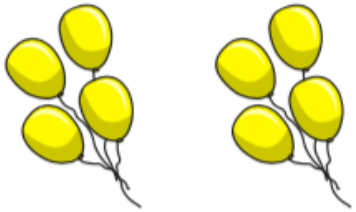

Complete the multiplication.

☐ × ☐ = ☐

3.

Match the representations to the number sentences.

Complete the number sentences.

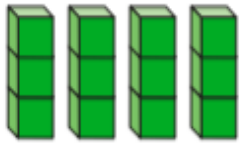

4 × 2 = ☐

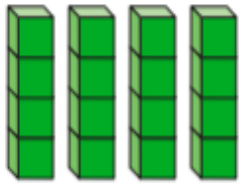

4 × 3 = ☐

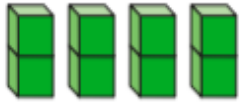

4 × 4 = ☐

4.

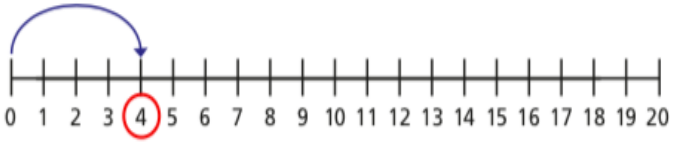

Starting from zero, circle the numbers in the 4 times table

5.

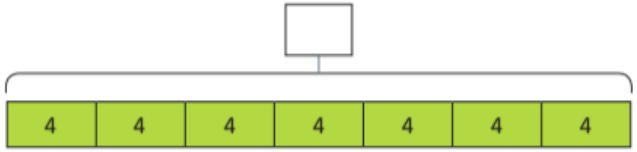

Fill in the missing numbers

What multiplication is represented?

Complete the multiplication.

☐ × ☐ = ☐

6.

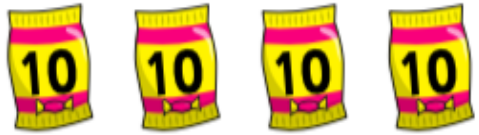

Teddy has 4 bags of 10 sweets.

How many sweets does Teddy have?

Teddy has ☐ sweets.

Problem Solving

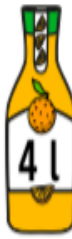

A bottle contains 4 litres of juice.

Mrs Wilson needs 30 litres of juice for a party.

She has 12 bottles.

Does she have enough juice?