Lesson 3

Walt: Multiply by 8

S2S: I can

- represent groups of 8 in different ways
- count on in 8s
- multiply by 8

1. Complete the number sentences

a)

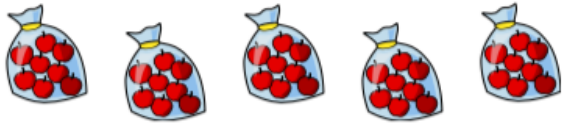

There are ☐ bags of apples.

There are ☐ apples in each bag.

There are ☐ apples in total.

b)

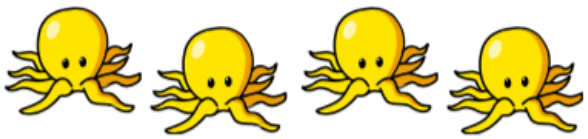

There are ☐ octopuses.

There are ☐ arms on each octopus.

There are ☐ arms in total.

2. Use counters (or objects) to represent 2 x 8

Draw your representation.

3. Work out how many cubes there are in total
Complete the multiplication sentences

a)

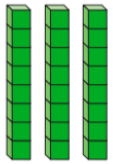

☐ × ☐ = ☐

b)

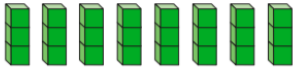

☐ × ☐ = ☐

What is the same about your answers? What is different?

4.

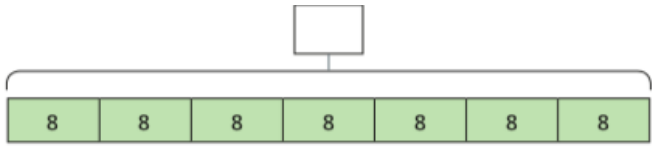

a) What multiplication is represented by the bar model?

☐ × ☐

b) Label the bar model with the whole.

c) Draw a bar model to represent 3 × 8

5.

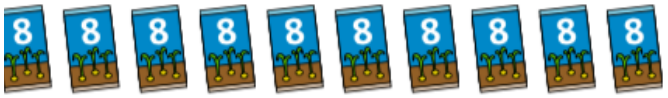

Whitney has 10 packets of seeds.

a) How many seeds does Whitney have in total?

6.

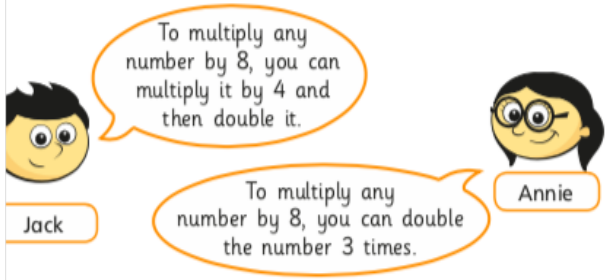

Problem solving

Jack and Annie are practising their 8 times-table.

a) Who do you agree with? _____