Good Morning
Year 2
Monday 1st February 2021

Term 3 Week 5

Time Table

Morning

- Tricky fingers
- Phonics/Spelling shed
- Maths
- Assembly (zoom recording)

- Break

- Zoom call check in 10.45am
- English

Afternoon

- Lunch

- Independent Reading/Read your spellings
- Foundation subject
- Times tables practice

- Home time

Tricky Fingers
8.40-9am

Get your fingers working!

- Play with some Lego or similar

Or

- Draw/colour a picture

- Sing and dance our “Wake up, Shake up” routine

Phonics 9-9.30am

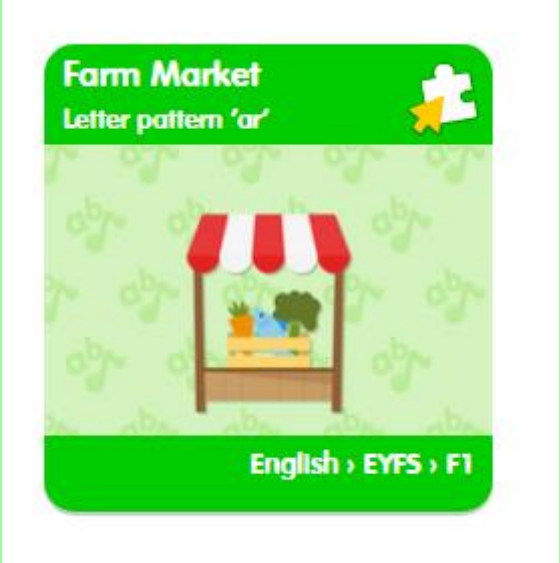

Practise and learn these spellings from our **common exception** word list. They are on spelling shed to play there too. They sound like the digraph 'ar' but do not have the letter r in the spelling.

after, fast, last, past, father, class, grass, pass

Log into Education City.
Your Pass word is on your blue sheet. It was with your books that you collected.
Find the class work section that has been set for you.
Look for the Bee phonics icon
Term 3 Week 5.
Then select the Farm Market
Write down 5 words that use the 'ar' spelling pattern.

Maths
9.30-10.15am

- Follow the link here for recording of Maths input
- Share recording with viewers: https://us02web.zoom.us/rec/share/26_Y9CJ3XLCiqBXSHnWlk08wcugGSIr2GYL_MEGjpQf_vxNHGpAEEkeMnOUkAh7T.k6yaTV0chubLsynn
- Passcode: f6p=Ae&0

- The sheets are on the class website but you can just write your answers in the back of your home learning book.

Week 5 Lesson 1 Multiplying

WALT make equal groups

S2S I can

- Say what equal means
- Make equal groups
- Draw equal groups

Starter: Put objects in the middle of the tables (e.g. coloured pencils, cubes, etc).
Make equal groups with the objects on the table (e.g. 4 groups with 3 pens in each group)
What makes the groups equal?
They have the same number in them.

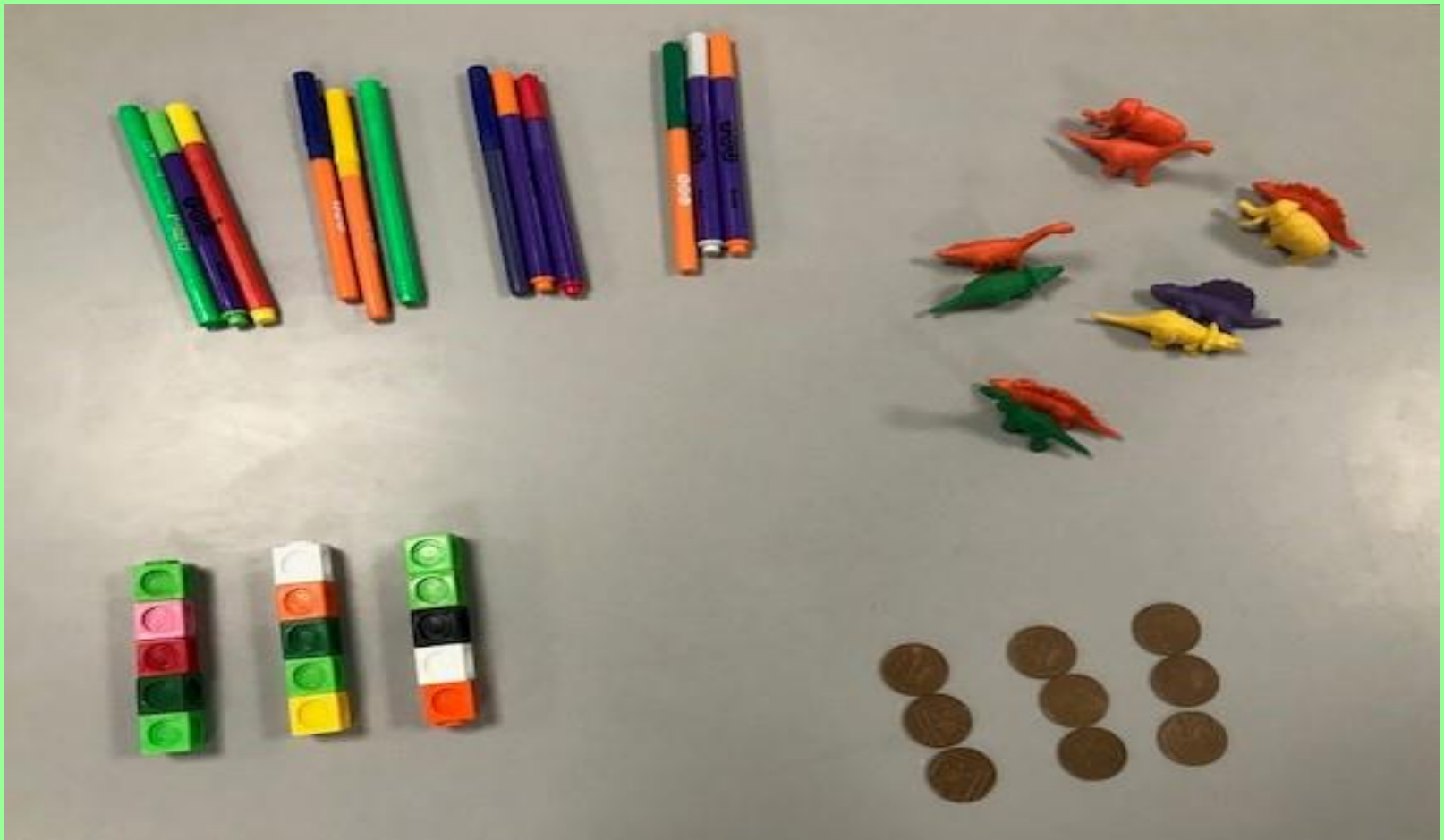

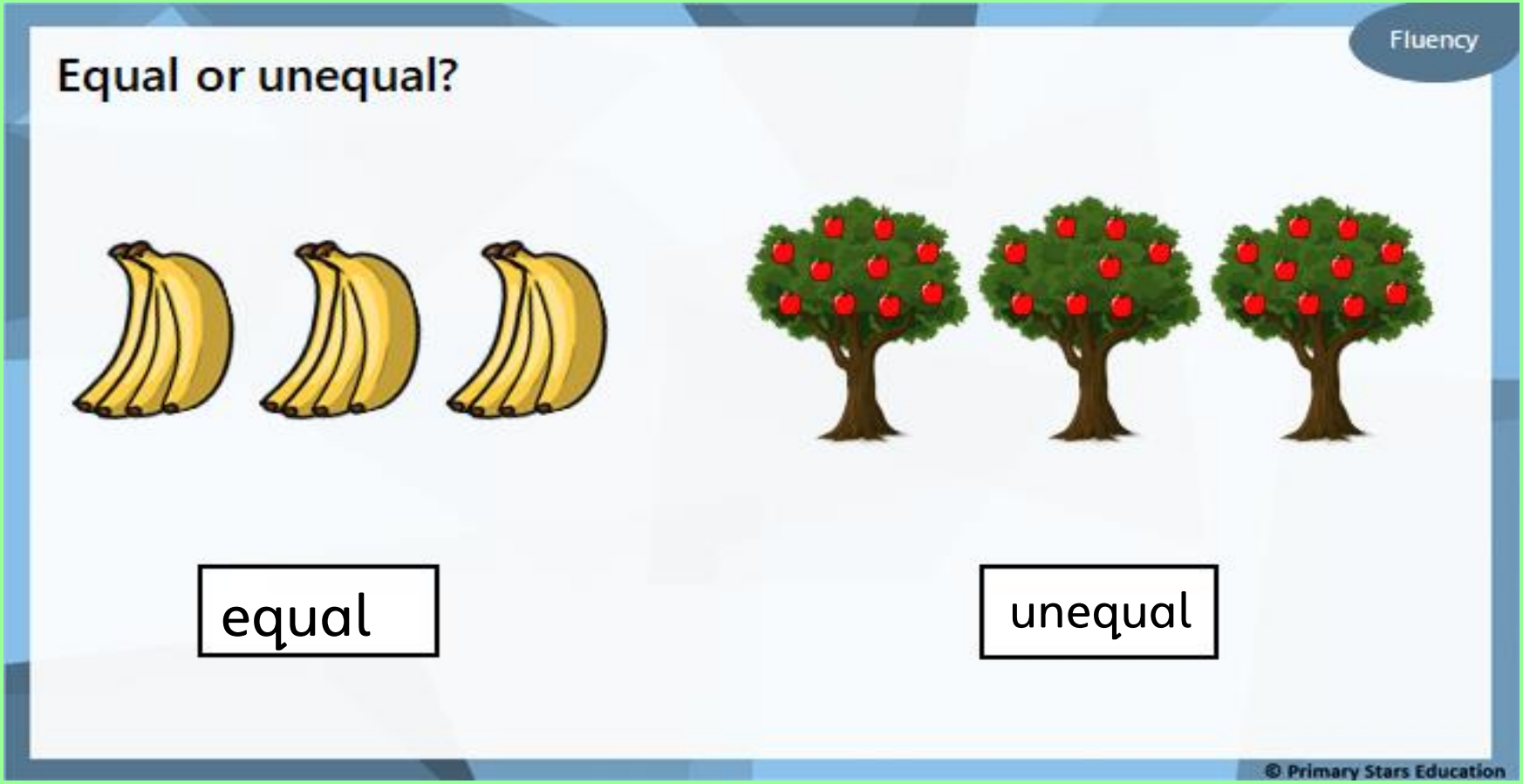

Let’s look at these groups. Are they equal or unequal? Look carefully at the apples in the tree.

Equal or unequal?

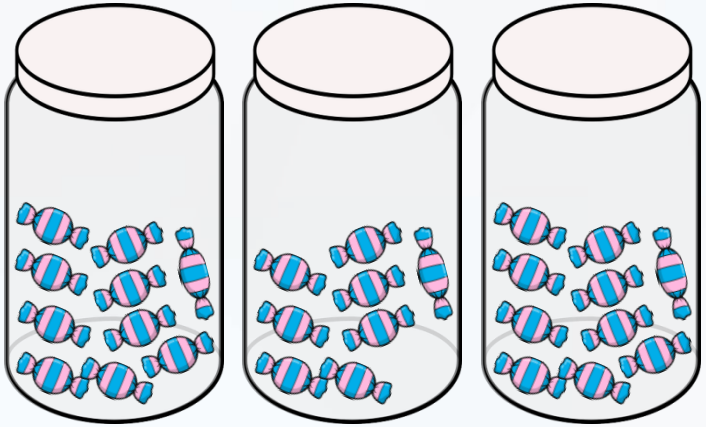

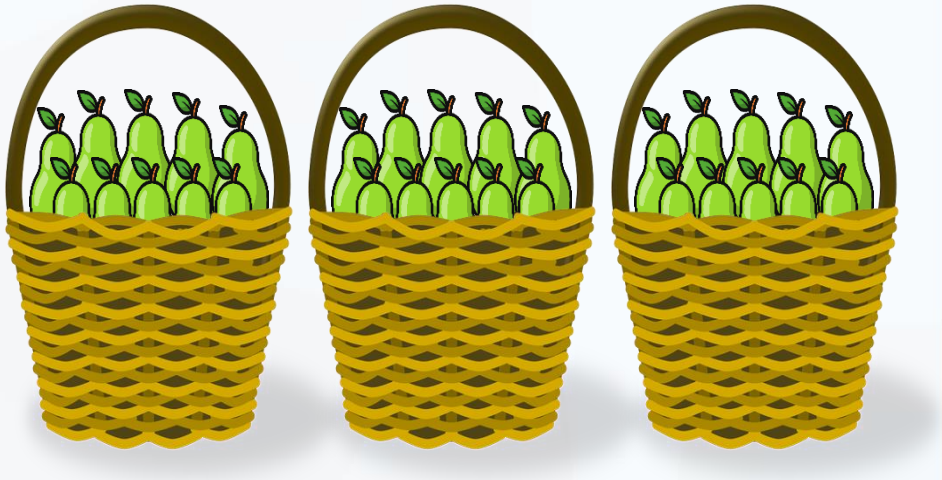

unequal

equal

© Primary Stars Education

Let’s look at these equal groups. What can you tell me about them?

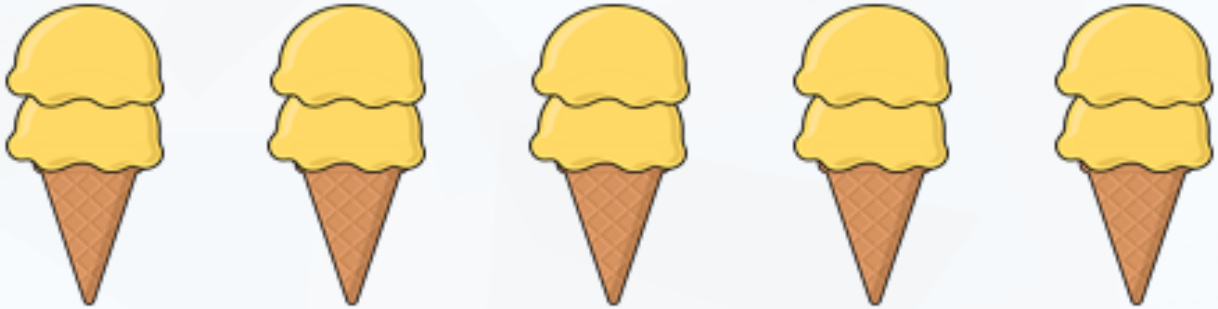

Fluency

Complete the sentences.

There are __5__ groups, each with __2__ ice cream scoops.

© Primary Stars Education

Fluency

Complete the sentences.

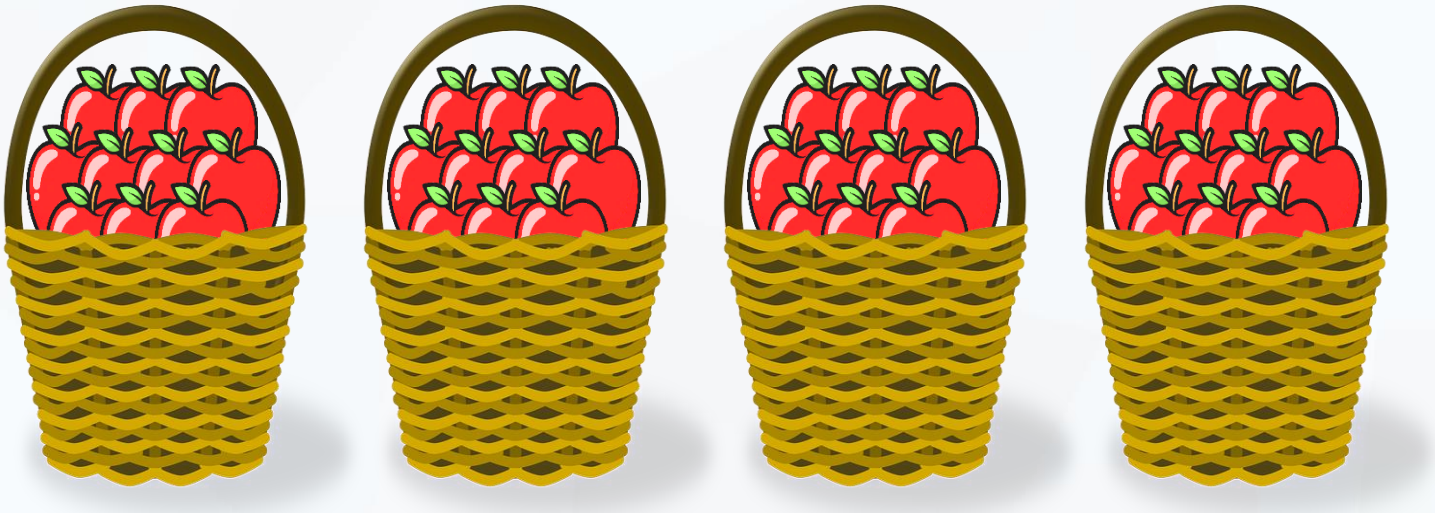

There are 4 groups of 10 apples.

© Primary Stars Education

Fluency

Complete the sentences.

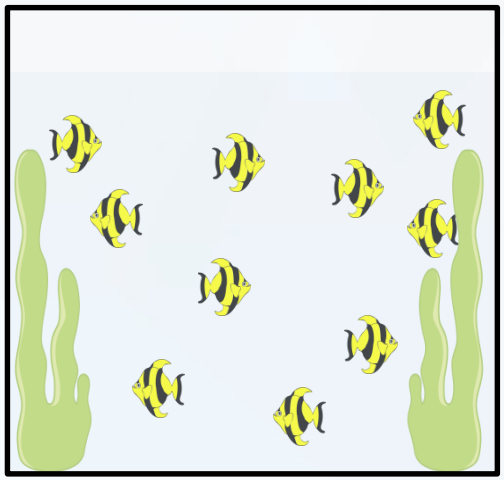

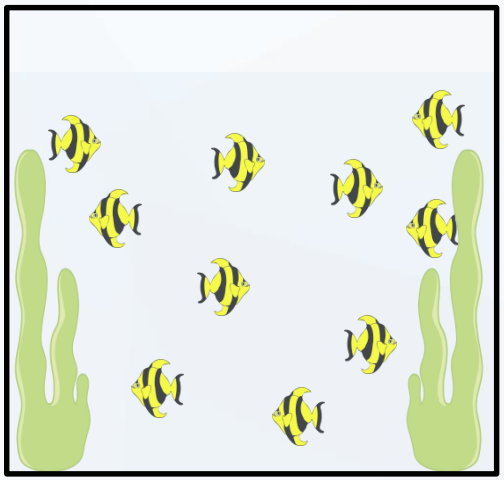

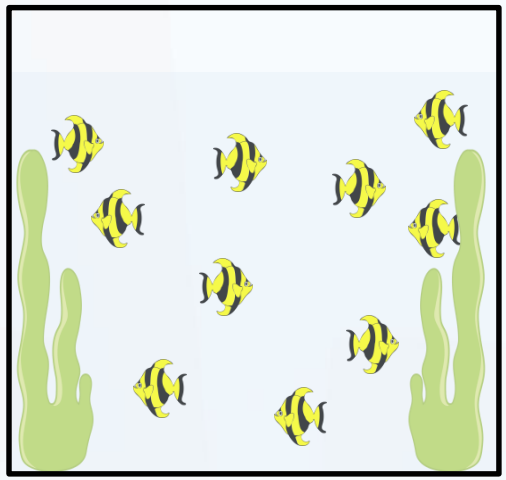

There are ___3___ groups of ___10___ fish.

© Primary Stars Education

Fluency

Complete to make equal groups.

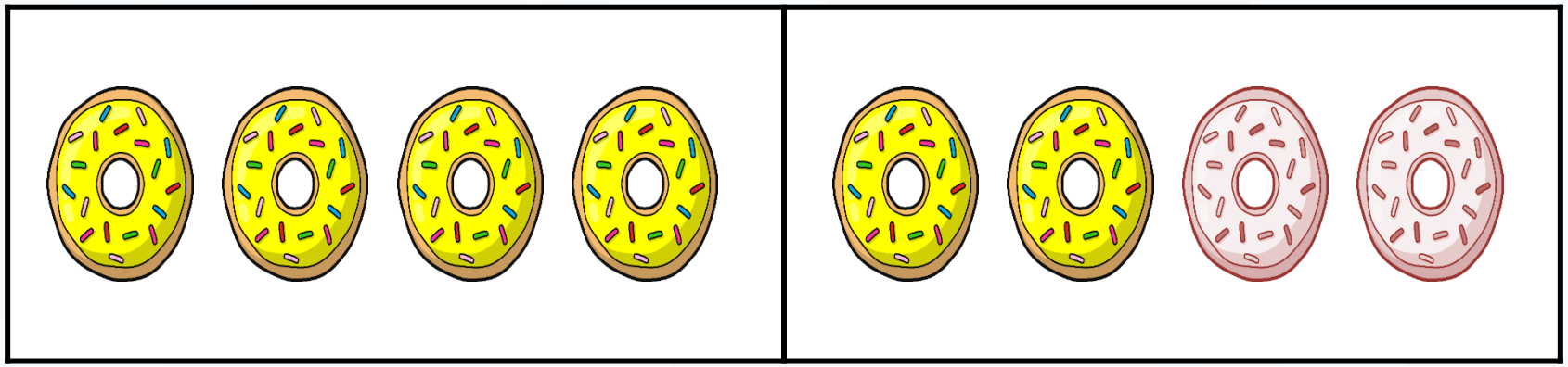

© Primary Stars Education

Fluency

Complete to make equal groups.

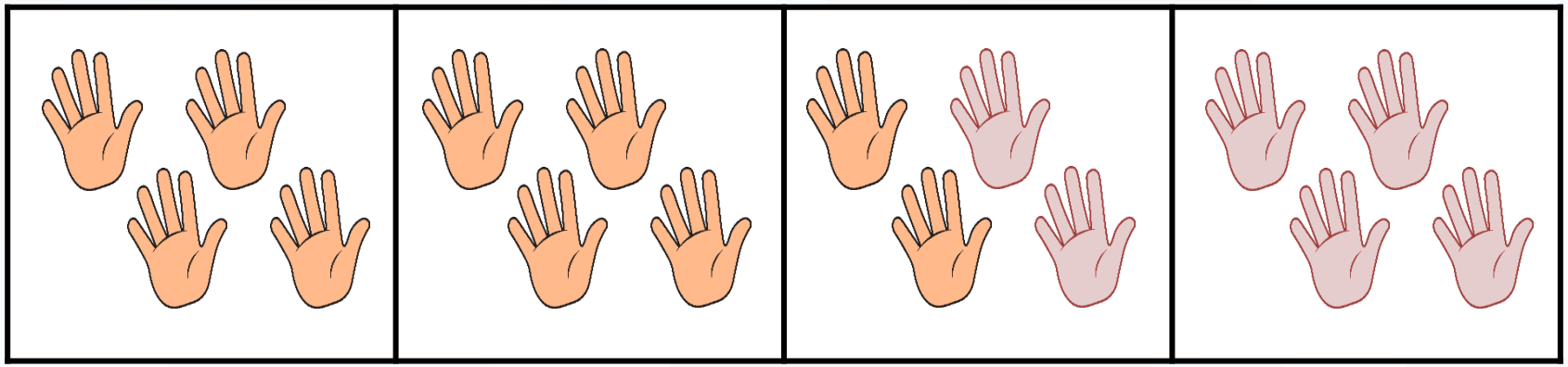

© Primary Stars Education

Here is our learning for today, which you can draw in your book if you prefer.

1 Complete the sentences.

a

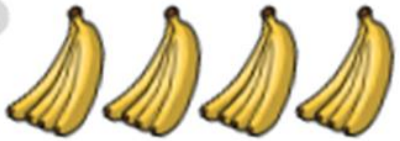

There are _____ groups of _____ bananas.

b

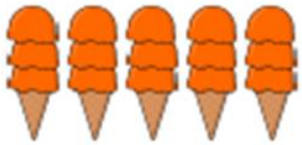

There are _____ groups of _____ ice-cream scoops.

c

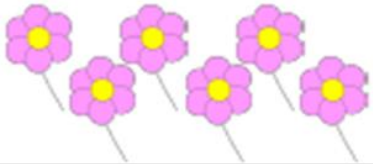

There are _____ groups of _____ flower petals.

d

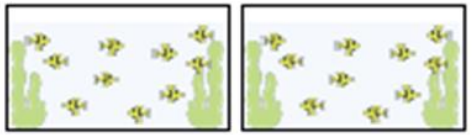

There are _____ groups of _____ fish.

2 Continue drawing the equal groups.

a

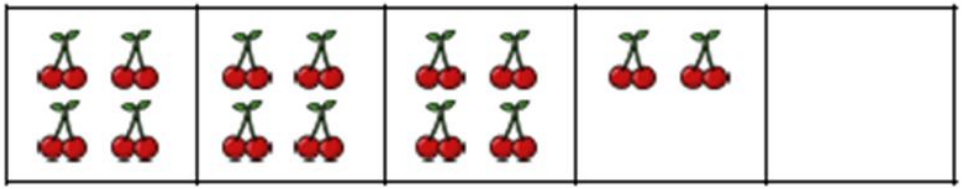

b

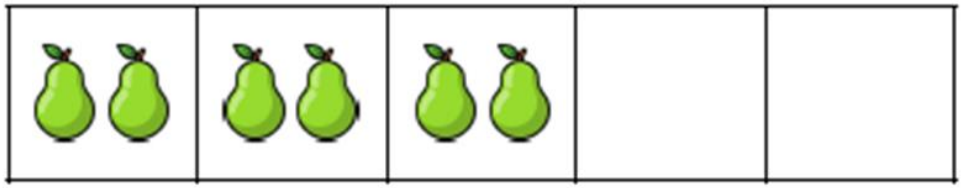

c

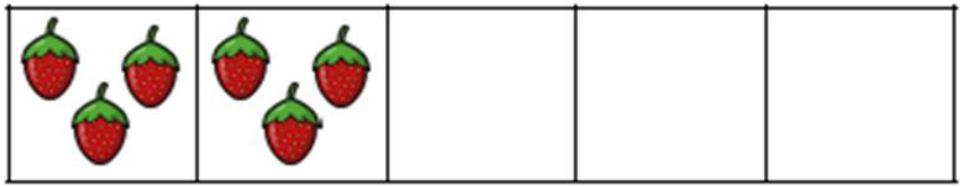

Challenge: reasoning. Talk to your grown up. Do you think it's true or false?

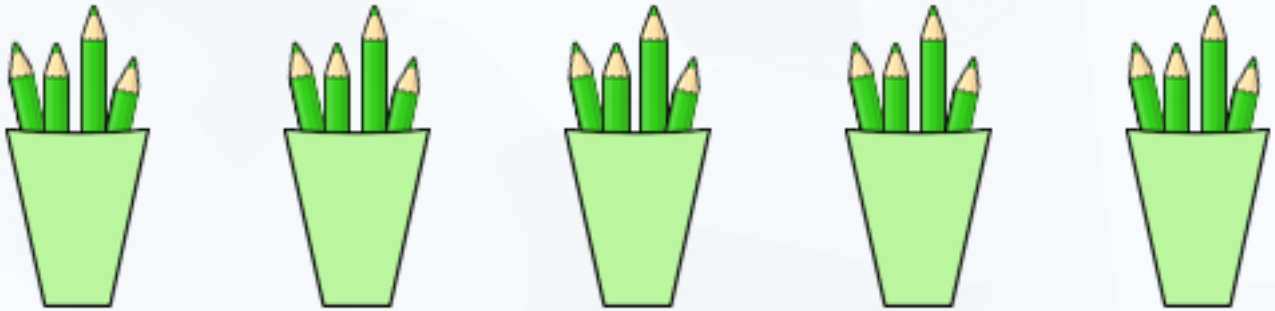

Reasoning

True or false?

There are 4 groups of 5 pencils.

Explain your answer.

© Primary Stars Education

Assembly

- **Watch Mrs Crittenden's assembly when the link comes through**

Break
10.30-10.45am

- **Have a walk or play with some toys**
- **Have a drink of water and a fruit snack**

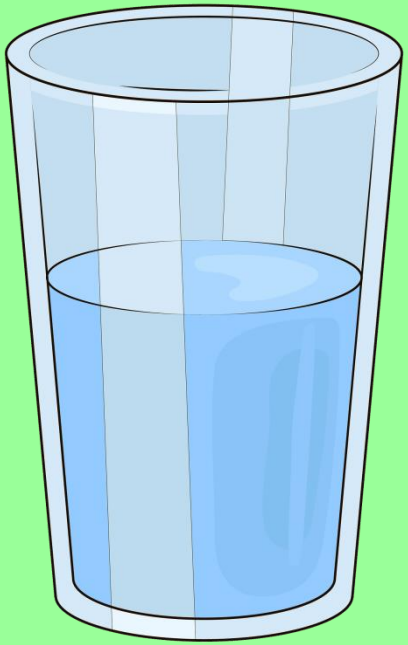

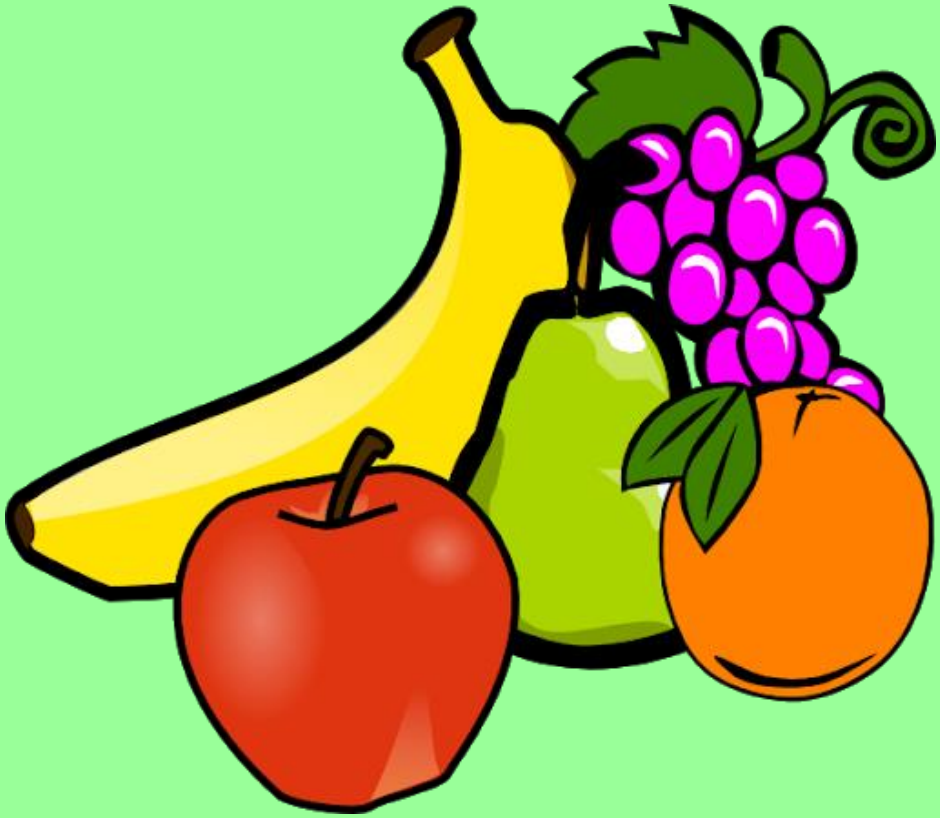

Zoom Call Check in 10.45-11am

- Hello Year 2 how are you doing today?
- Zoom link on parentmail

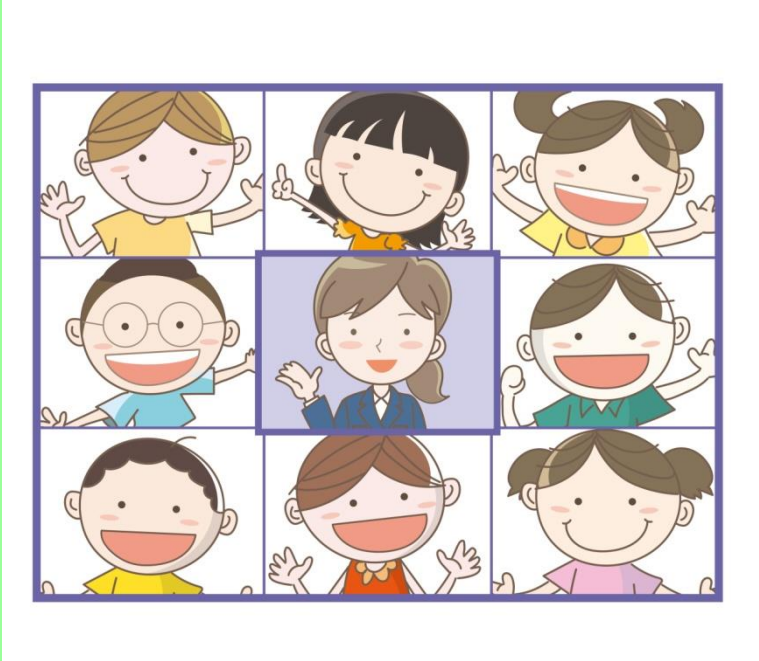

English
11am-12pm

English Input video :

Share recording with viewers:

Meeting Recording:

https://us02web.zoom.us/rec/share/YOsuTP0dh_URqYgYzjnGKwPXV82TSJueRWJHkknRYBoqhDxoEZDvhjefVQ33p29X.zkUdXXAyYs4mv5uP

I have taken the passcode function off so hopefully it is easier to view!!!!!!

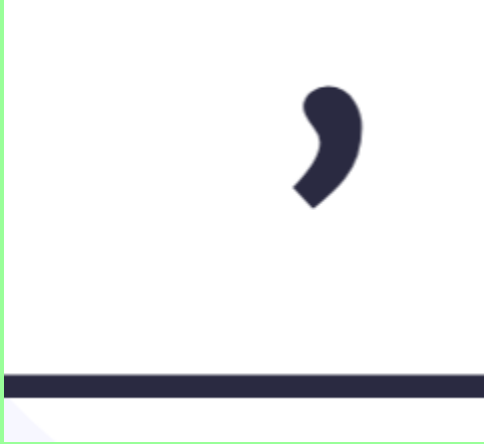

Monday 1st February 2021

WALT (we are learning to): use apostrophes

S2S (steps to success): I can

- use apostrophes for missing letters (contractions)
- use apostrophes to show possession
- write an apostrophe correctly

Log onto Education City

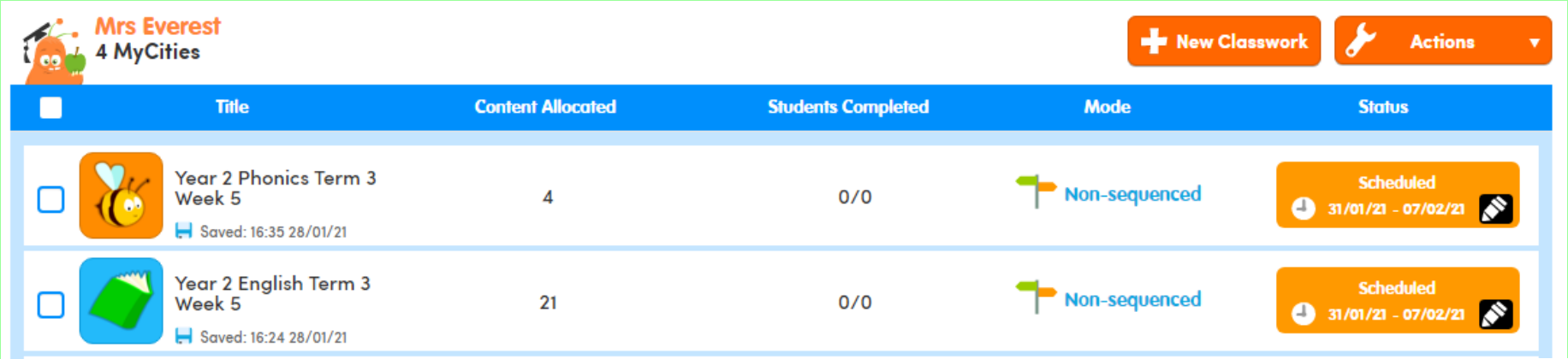

https://www.educationcity.com/

- Select English term 3 week 5
- Then click on the learn screens and activities

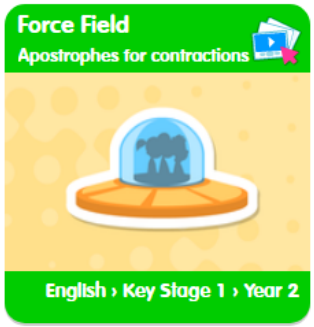

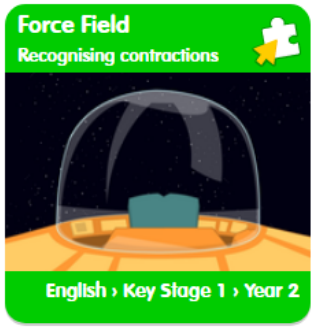

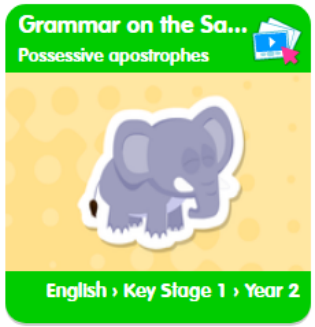

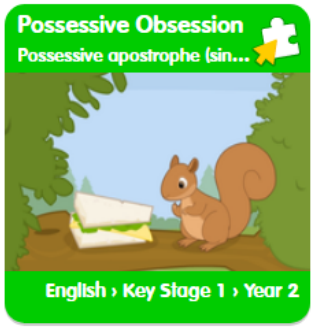

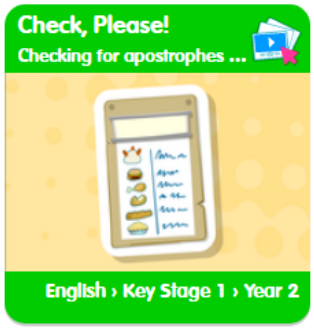

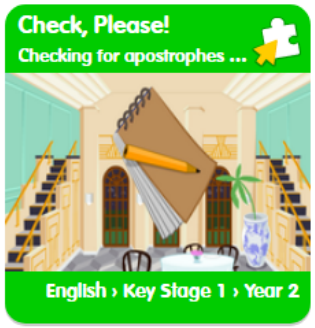

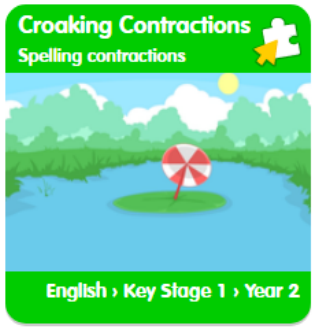

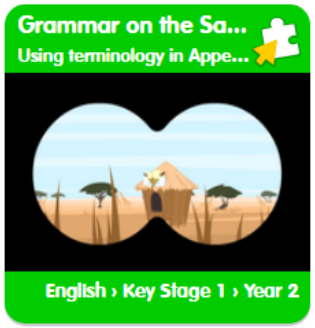

Follow the learn screens and complete the activities.

The **activity sheets** are **only** there as extras if you want them another time. I do not expect you to do all in one day!!!

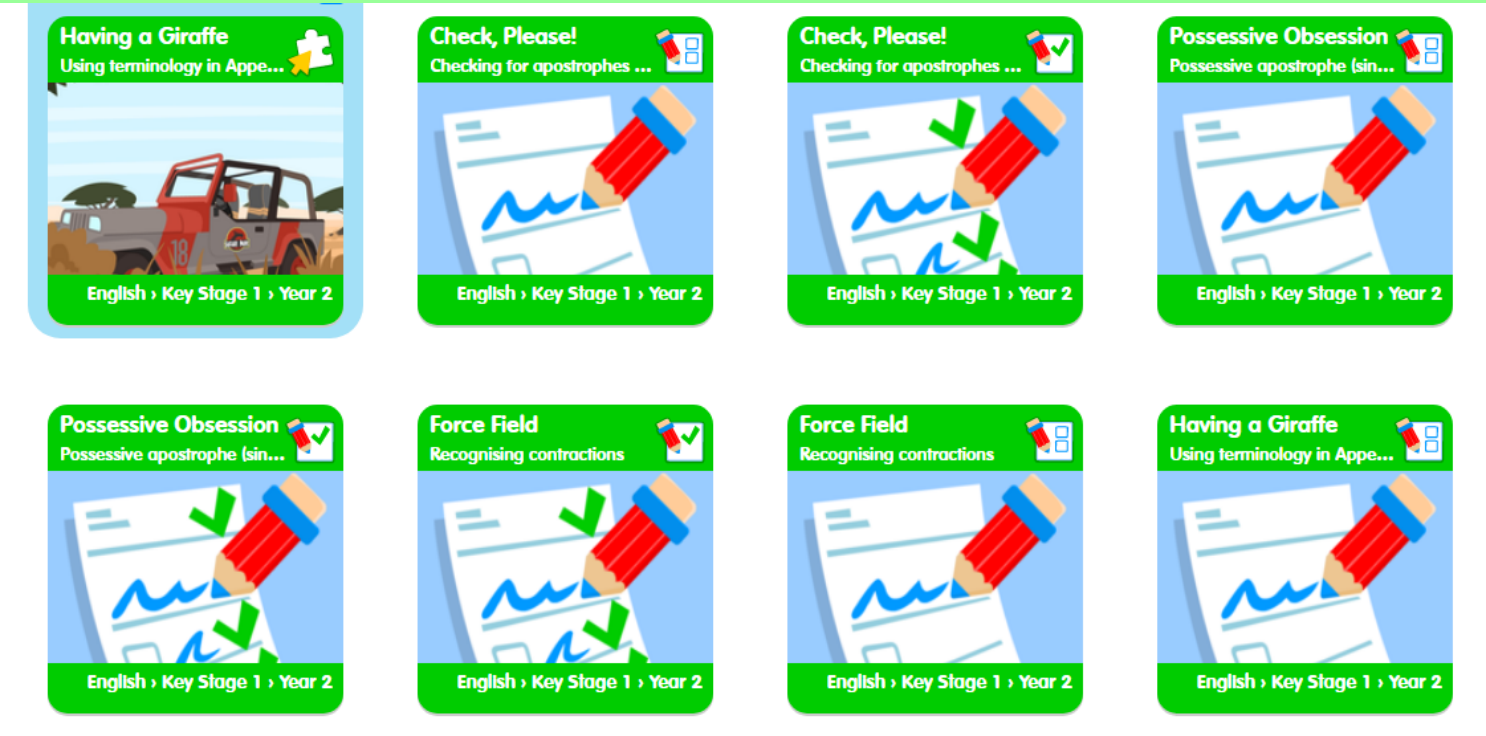

I can use apostrophes for missing letters.

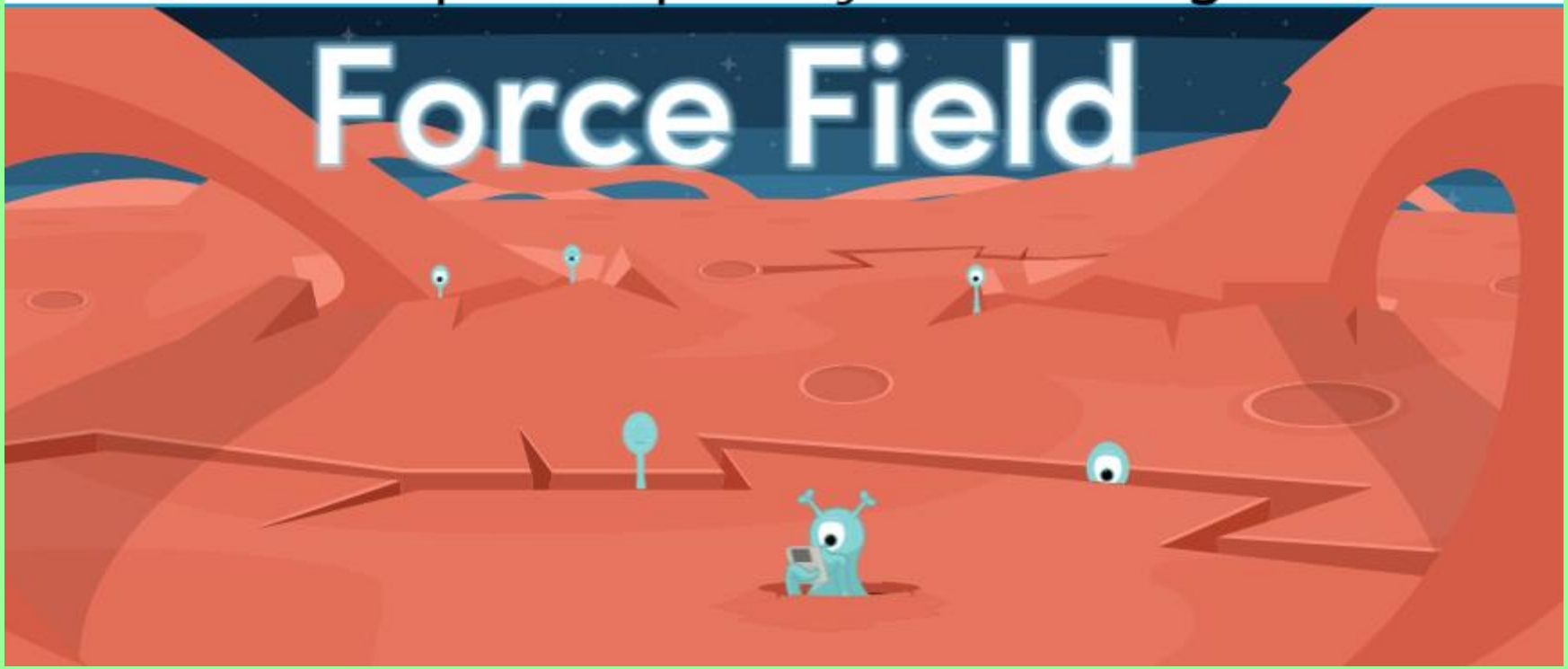

I do not think I can make the landing area.

I don't think I can make the landing area.

Here are some more examples

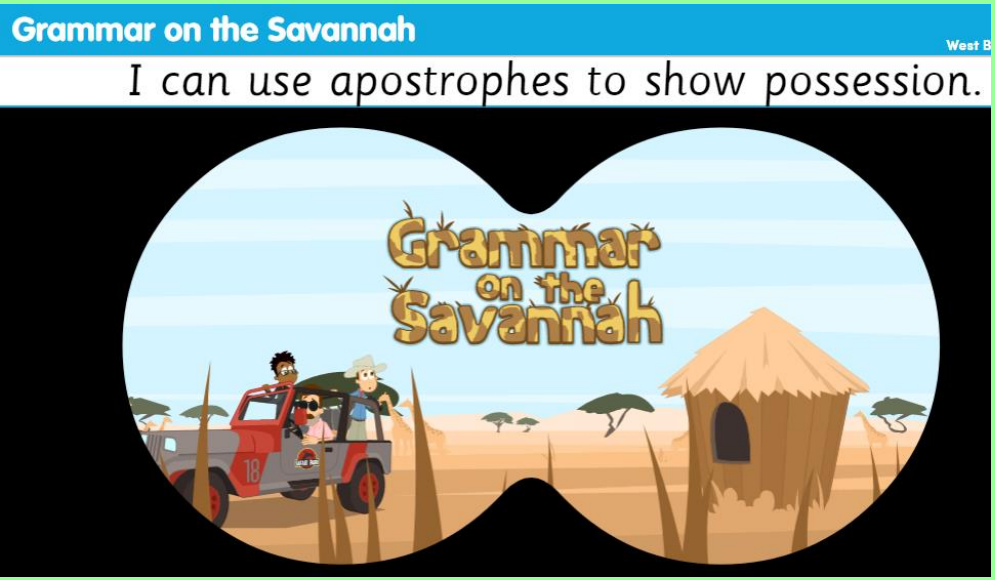

could not	couldn't
there is	there's
does not	doesn't
should not	shouldn't

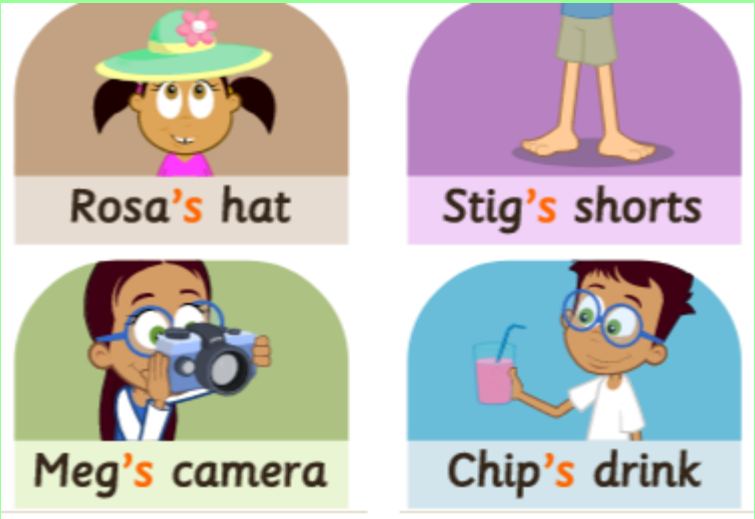

The binoculars belong to Sten.

The binoculars belong to Sten.

Stens binoculars

The binoculars belong to Sten.

Sten's binoculars

These are Sten's binoculars.

Apostrophes for Missing Letters

Apostrophes show where letters are missing from a word.

I am → I'm I will → I'll There is → There's

① **Circle** the correct version of the **underlined word** in each sentence.

It hasn't / has'nt rained yet.

I think she's / shes' brave.

Ill' / I'll help you.

We've / Wev'e got lots to do.

② **Draw lines** to match the **pairs** of words to the **shortened** words.

you + are → they'll

they + will → we've

we + have → you're

③ **Shorten** these words using an **apostrophe**.

we are → _____ did not → _____

I have → _____ do not → _____

"I can use **apostrophes** for missing letters."

© CGP — Not to be photocopied

Apostrophes for Possession

An **apostrophe** and **s** show that something **belongs**.

Nina's book. ← This means the book belongs to Nina.

① **Add** an **apostrophe** to show possession in each of these phrases.

Pritis hat the clowns nose

Gwens ball that dogs bone

Tonis cat the mouses cheese

② **Fill in** the gaps using the person's name with an **apostrophe** and **s**.

The pencil belongs to Manu. It's Manu's pencil.

The dragon belongs to Alan. It's _____ dragon.

The jumper belongs to Raj. It's _____ jumper.

The DVD belongs to Sal. It's _____ DVD.

"I can use **apostrophes** to show possession."

© CGP — Not to be photocopied

Complete Pages 16 and 17 in your CGP work book that you collected.

Complete pages 14 and 15 in the CGP book as the challenge task.

Lunch
12-1pm

- **Have a walk, draw a picture or play with some toys**

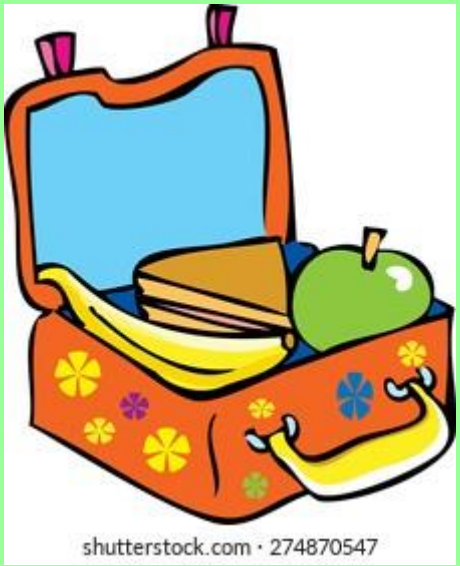

- **What will you eat for lunch today?**

Reading and Story time 1-1.30pm

- Own independent Reading 1pm-1.15pm

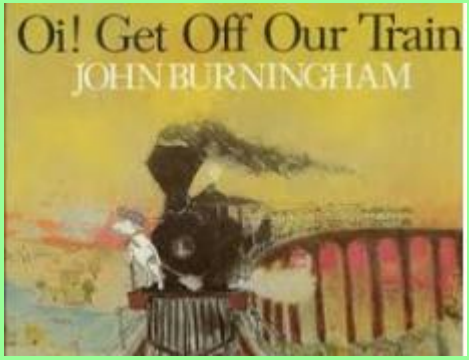

- Follow the link below and listen to our class story for this week. Oi! Get off our train.
- Listen to story Oi! Get off our train

- Can you spot any apostrophes??????

Science

1:30-2.30pm

- Follow the link below to the interactive fourth lesson on materials.
- **https://classroom.thenational.academy/lessons/which-materials-are-absorbent-6tk3er**
- **Lesson 5**
- **Which materials are absorbent?**
- Follow the lesson and complete the tasks.
- What you have learnt today about Materials?
- There is also a start and end quiz too.

Before you start Science test...

1. Ask your parent or carer if you can use water to test absorbency.

2. Make sure any valuable items are far away.

3. Make sure you are in a space which you don't mind getting wet!

4. Pour a very small amount of water onto the object. Does the material take in/absorb the water?

Experiment

Draw this table

You can change the objects if you want to.

Object:	Sponge Or cloth	Plastic bag or cup	foil	Cardboard or paper	Cotton balls or tissue
Absorbent					
Waterproof					

Challenge Questions

- What have you learnt from our experiment today?
-
- Which was the most absorbent?
-
- Which was the least absorbent?
-
- Why do we need towels to be absorbent?
-
- Why do we need umbrellas, wellies and glass to be water proof?

There is a sheet on the website/class dojo portfolio but you can just write the table and the answers straight into your book.

Monday 1st February 2021 Science

WALT: identify materials and their properties

SCS: I can

- Predict if an object will be absorbent or waterproof
- Observe my experiment and analyse my results
- Say why objects need to be absorbent or waterproof

https://classroom.thenational.academy/lessons/which-materials-are-absorbent-6tk3er

Follow the link to the Science lesson 5

You can choose more objects to test if it is absorbent or waterproof

Draw this table

You can change the objects if you want to.

Object:	Sponge Or cloth	Plastic bag or cup	foil	Cardboard or paper	Cotton balls or tissue
Absorbent					
Waterproof					

Challenge

What have you learnt from your experiment today?

Which was the most absorbent?

Which was the least absorbent?

Why do we need towels to be absorbent?

Why do we need umbrellas, wellies and glass to be water proof?

Results

ANSWERS

You can change the objects if you want to.

Object:	Sponge Or cloth	Plastic bag or cup	foil	Cardboard or paper	Cotton balls or tissue
Absorbent	✓	✗	✗	✓	✓
Waterproof	✗	✓	✓	✗	✗

Times tables Maths

- Times tables Coconut multiples
- click here 1
- week 5: x2

Home time
3pm

- I hope you had a wonderful day ☺
- Enjoy your time at home

- See you tomorrow

- Year 2 Team ☺