"Good Morning Year 3"

Tuesday 2nd February 2021

Maths
Week 5

fppt.com

Maths - Week 5
Lesson 2

fppt.com

How are you feeling today?

confused

relaxed

excited

sleepy

happy

curious

fppt.com

Starter – to warm up our brains

1)

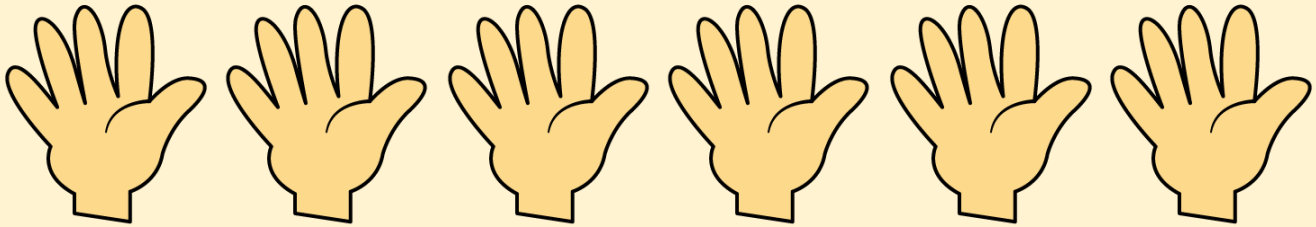

How many fingers?

2) Which set does **not** show 25?

a)

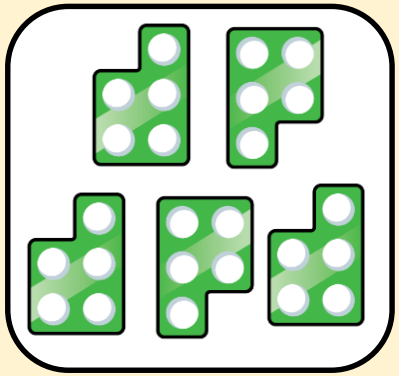

b)

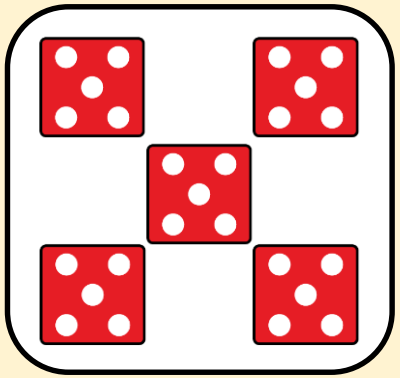

c)

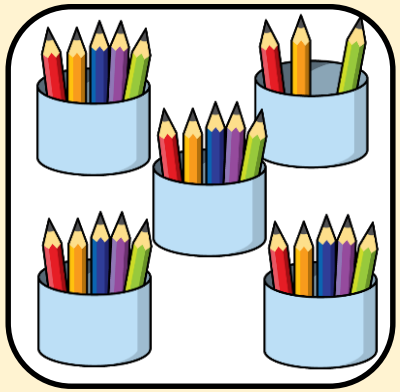

3)

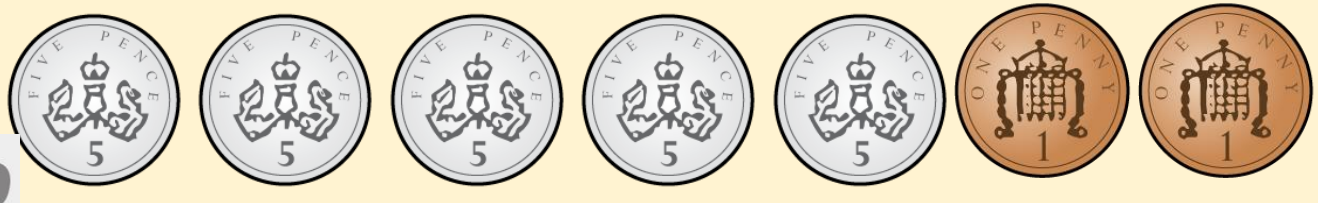

How much?

Walt: make tally charts

S2S: I can

- draw presentable lines
- use comparative vocabulary
- use a tally chart to record data systematically

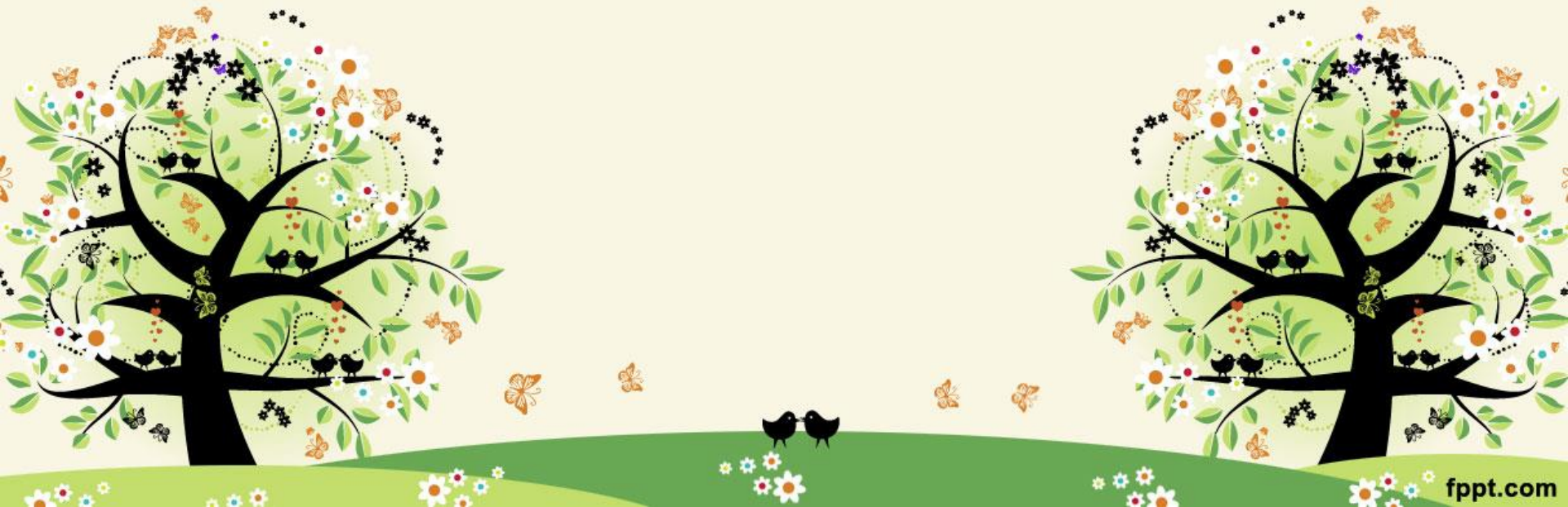

Let’s learn

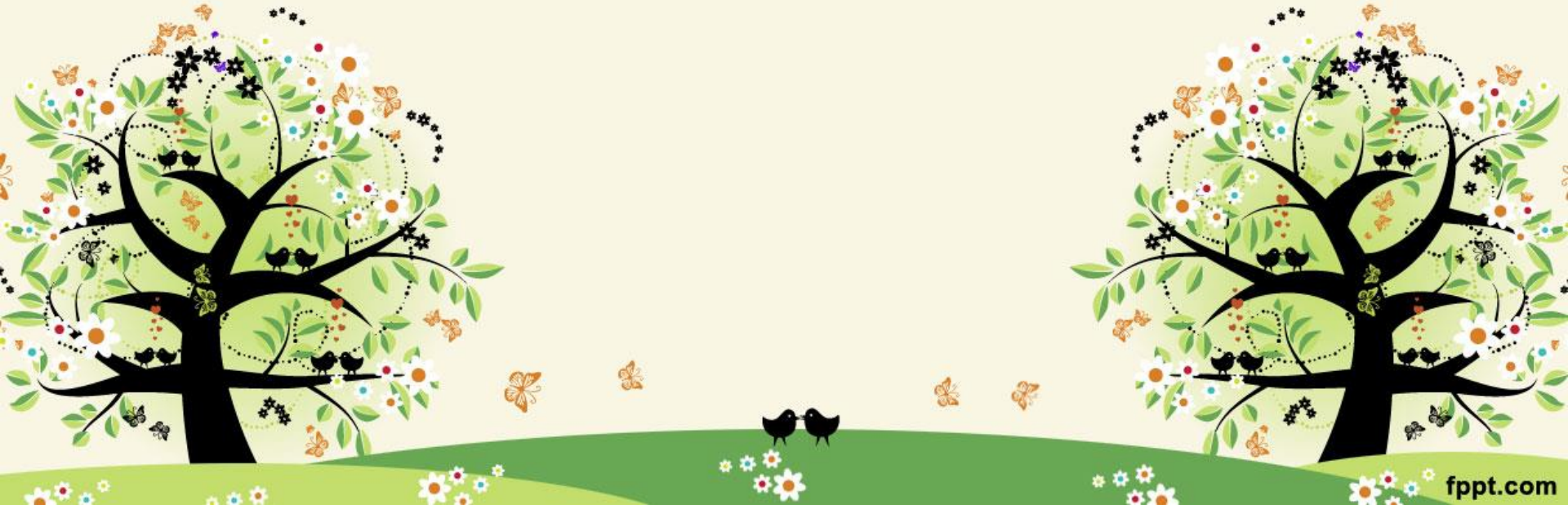

How many of each fruit can you see?

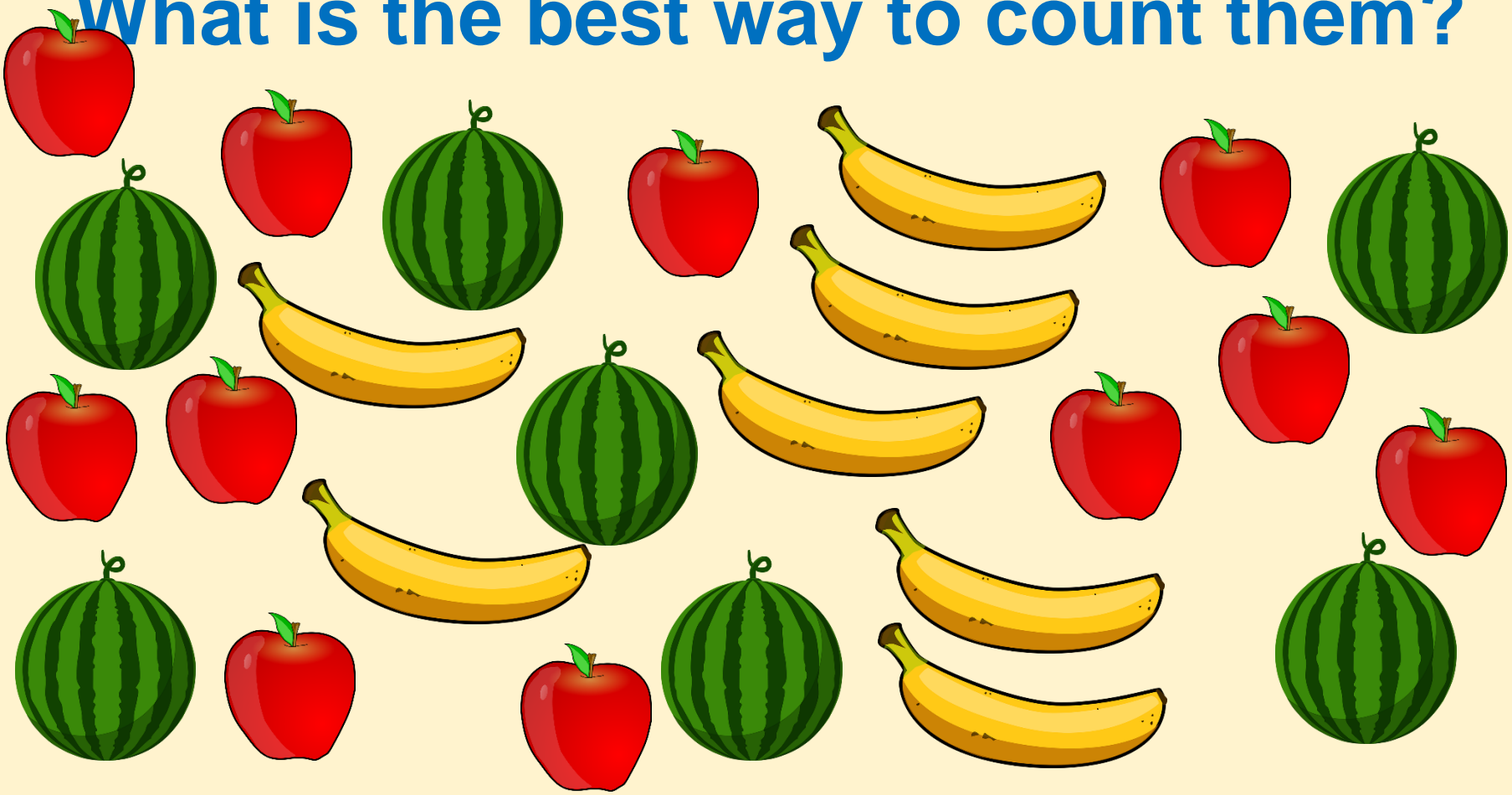

What is the best way to count them?

Is there an easier way to count them?

We can group them in 5s.

		Total
bananas	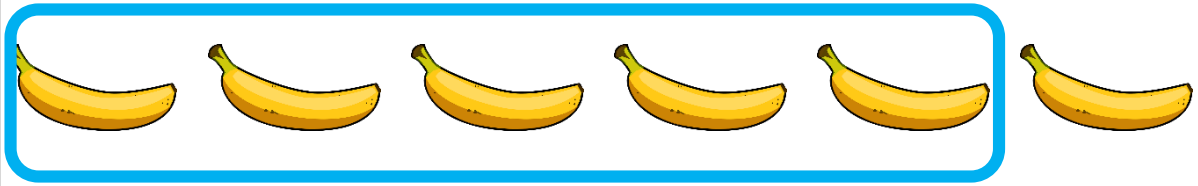	
water-melons	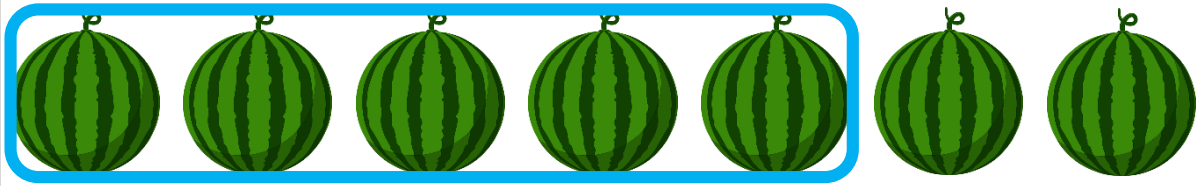	
apples	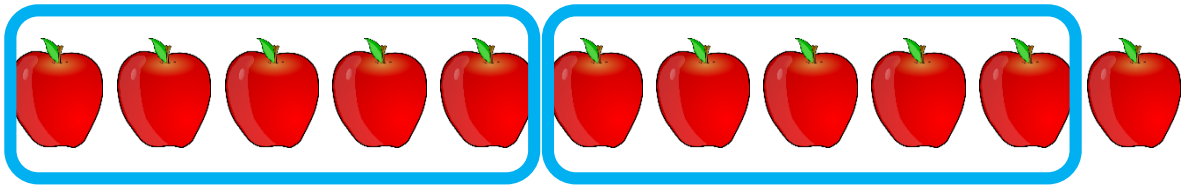	

Draw a tally to represent each type of fruit

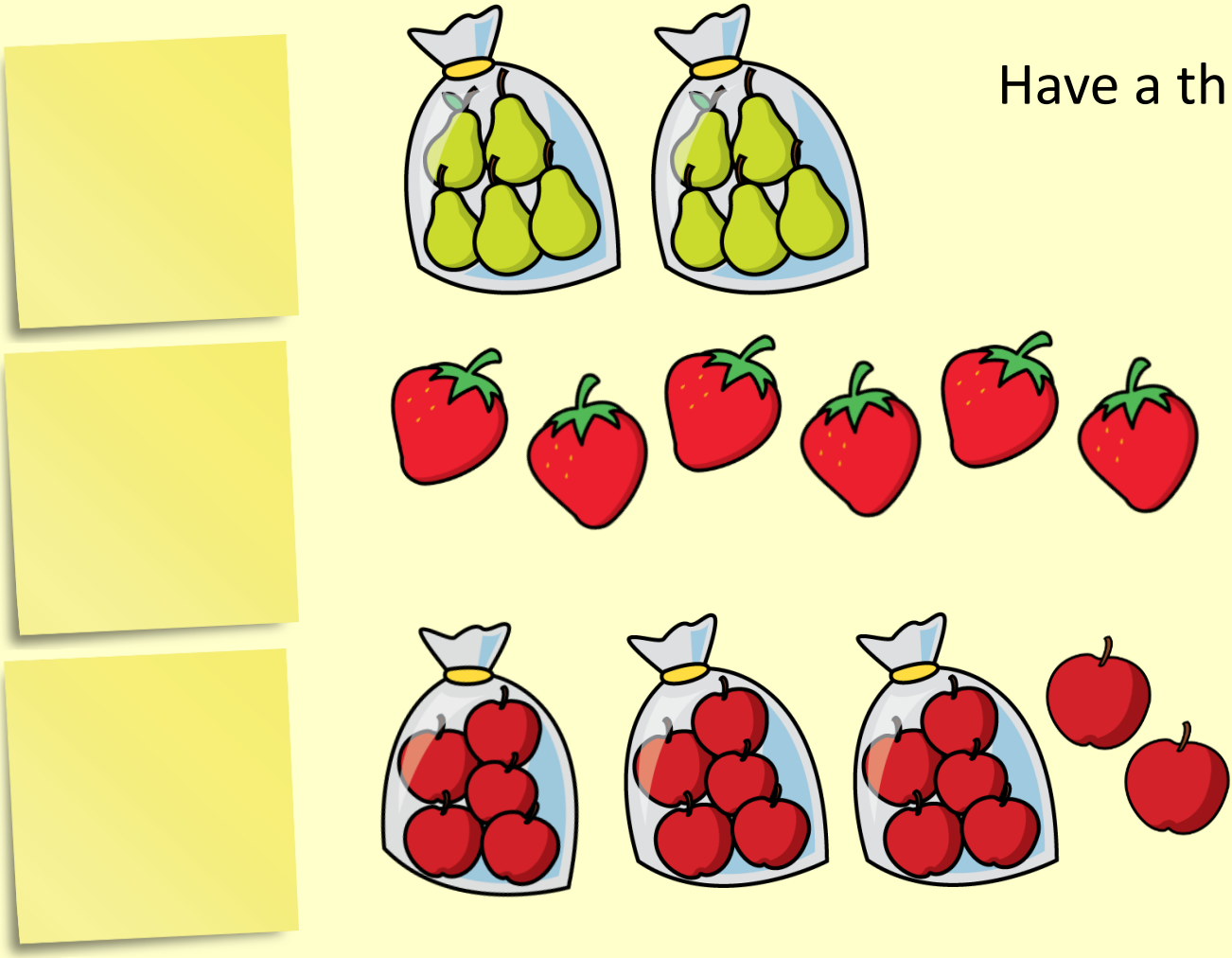

Have a think

Guided Practise

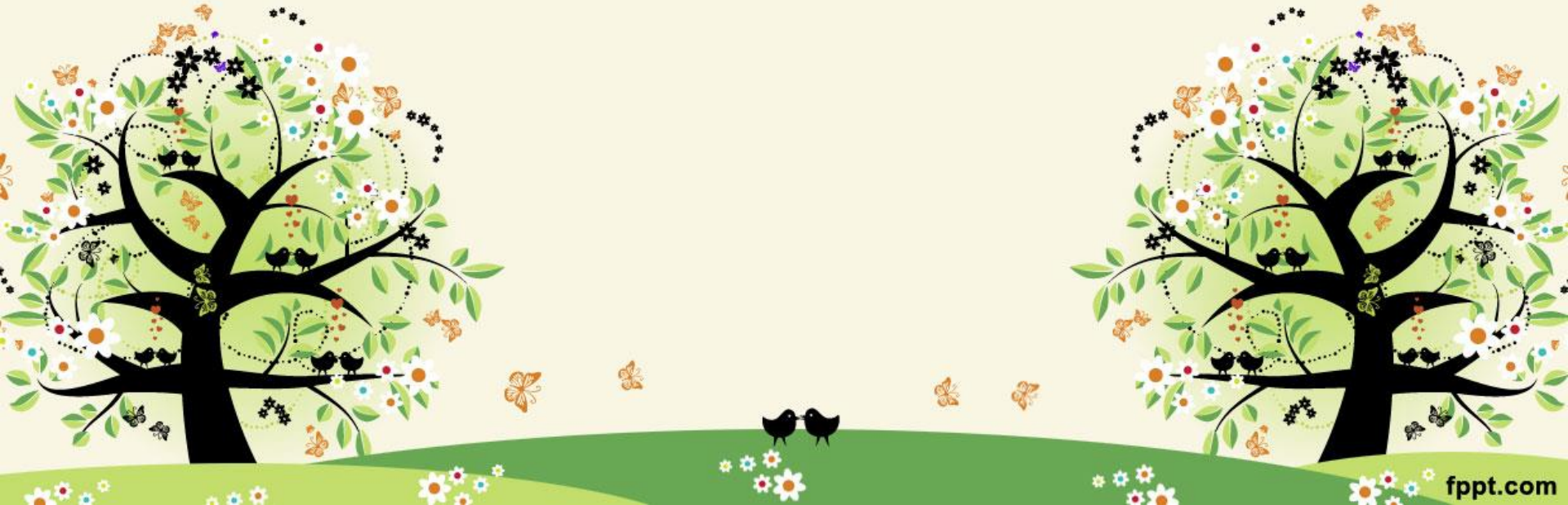

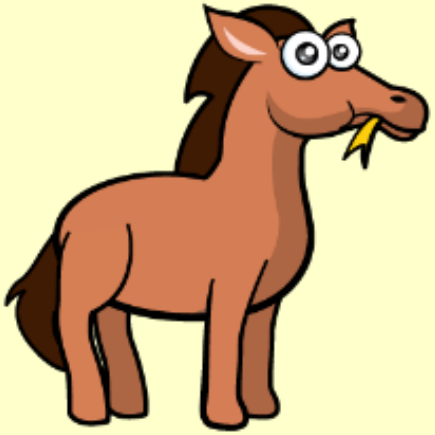

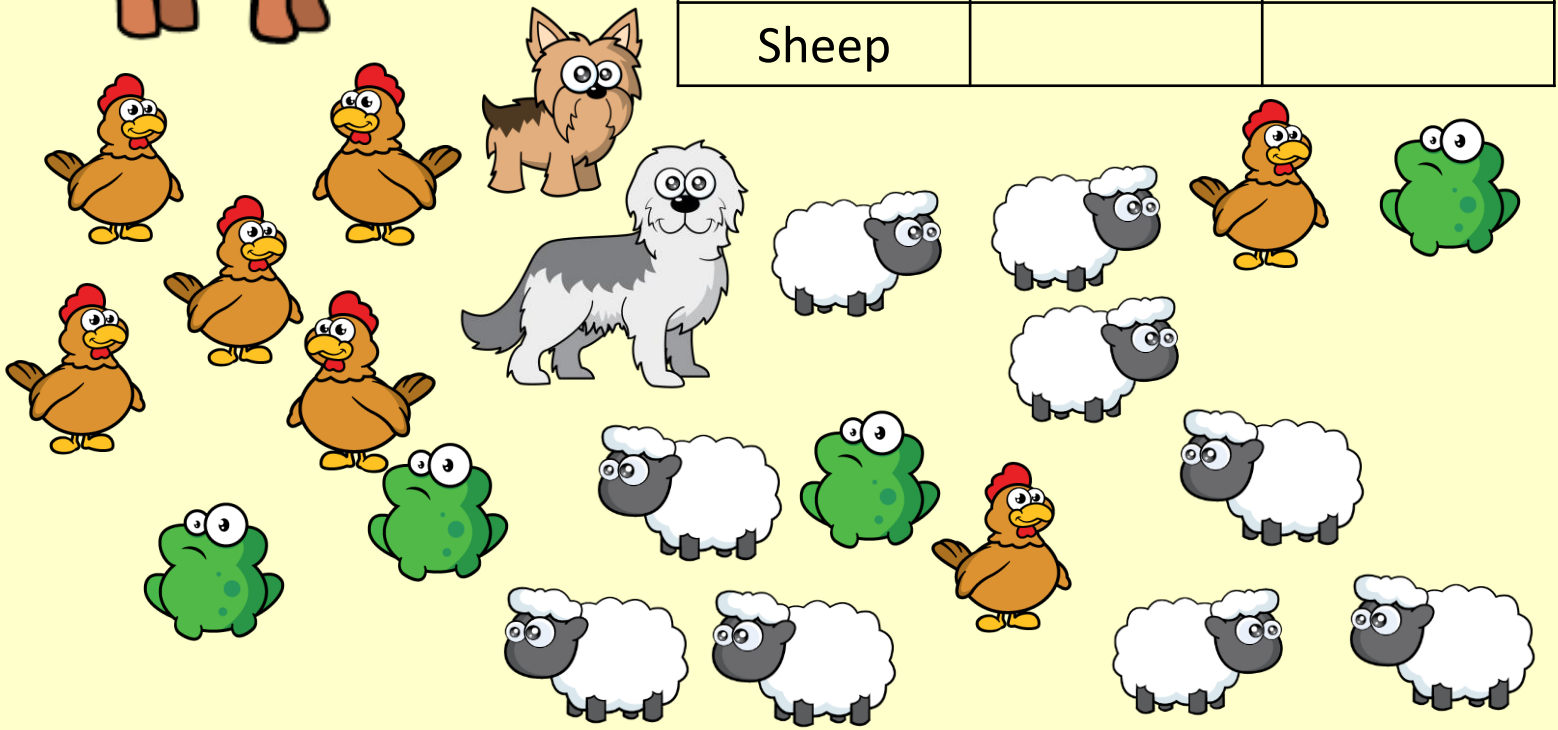

Animals	Tally	Total
Horses		
Dogs		
Chickens		
Frogs		
Sheep		

Which set of fruit matches the tally chart?

Fruit	Tally
apples	III
pears	~~IIII~~
lemons	~~IIII~~ II

Have a think

a)

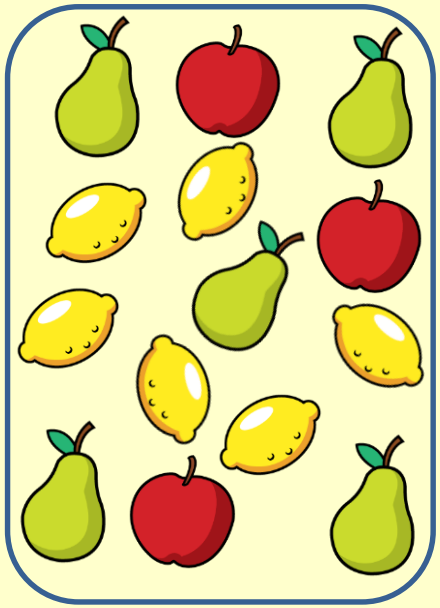

b)

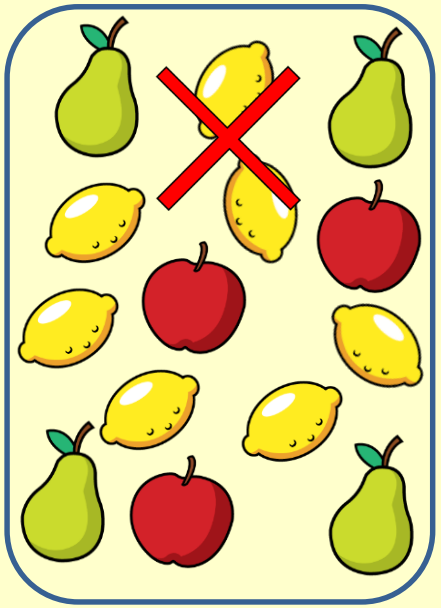

c)

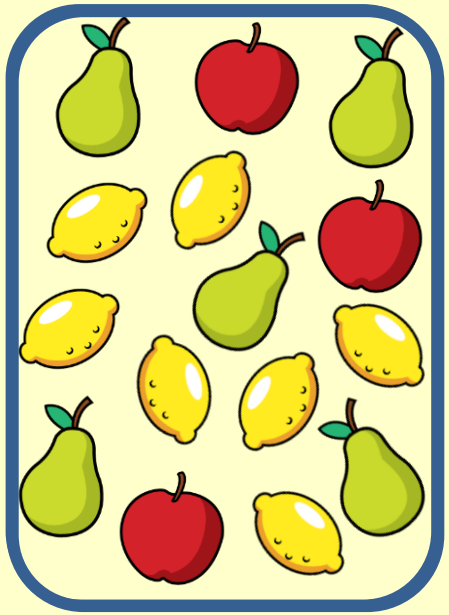

Is there an easier way to draw and count them?

We can use sticks or tallies to represent the fruit.

		Total
bananas	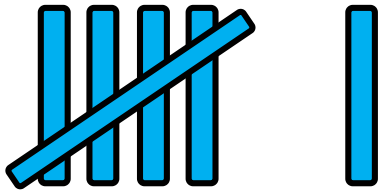	
water-melons	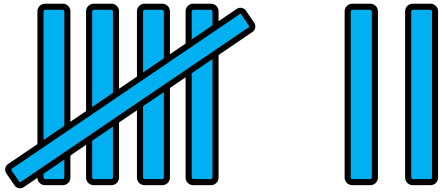	
apples	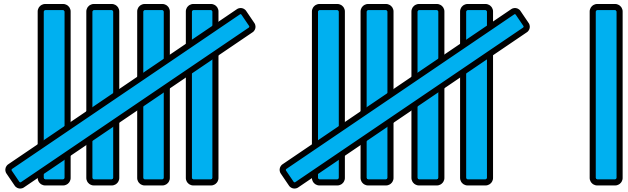	

Which was the most popular?

Colour	Tally	Total
blue		
green		
red		

_____ is the most popular.

Which is the odd one out?
Can you explain why?

Snack	Tally	Total
cookie	𝍸 𝍸 𝍷	
crisps	𝍸 𝍸 𝍷	
apple	𝍸 𝍸 𝍸 𝍸 𝍷	
muffin	𝍸 𝍸 𝍷	

Over to you - Independent questions

fppt.com

Problem Solving

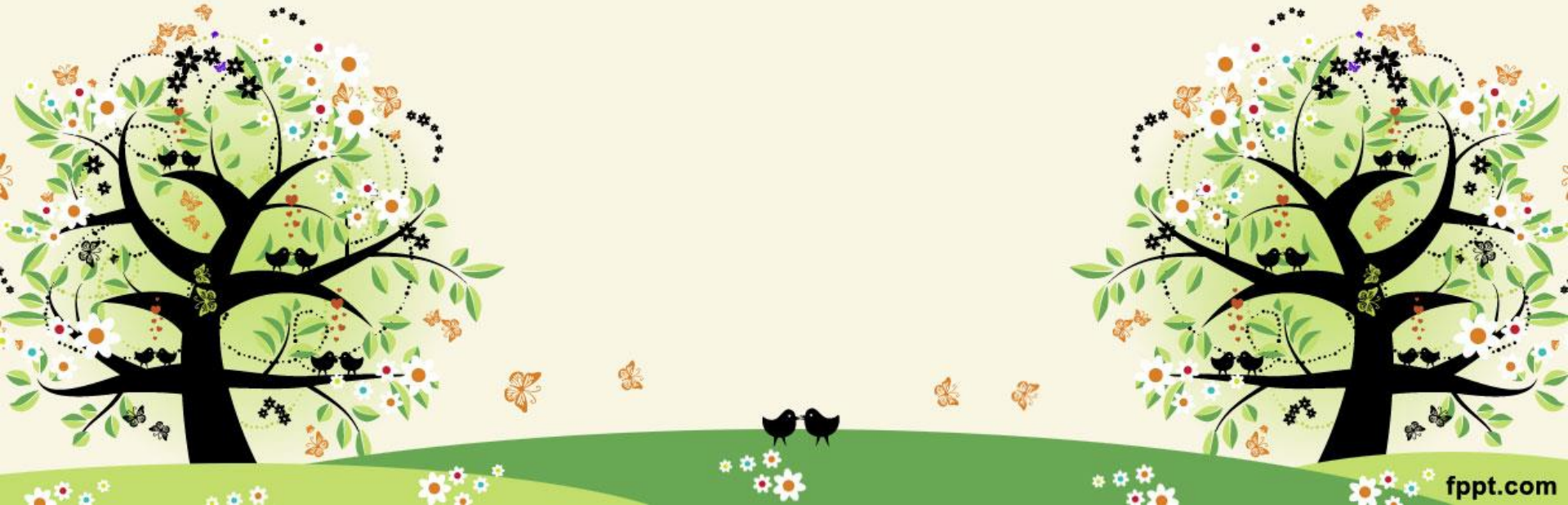

True or false?

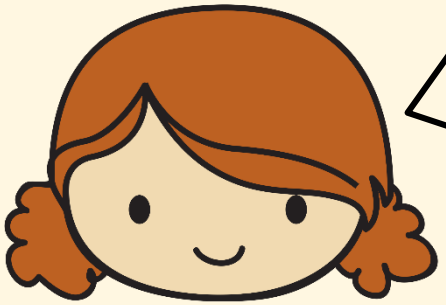

I saw more cars than bikes and buses together.

Vehicle	Tally	Total
Bikes	𝍸 𝍸 𝍷	
Cars	𝍸 𝍸 𝍸 𝍸 𝍸	
Buses	𝍸 𝍸 𝍷	

Reflection – Traffic Lights

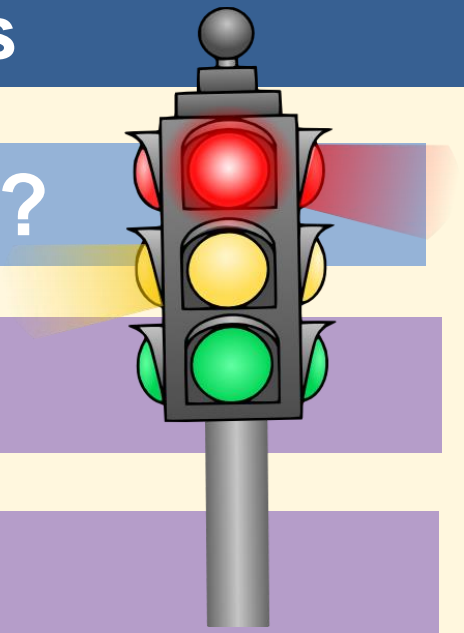

Where did I get to today?

I can now.....

I need more practice with…

I still need to learn how to .....

… count in 5's.

… use comparative vocabulary.

… use a tally chart to record data systematically.