"Good Morning Year 3"

Tuesday 9th February 2021

Maths
Week 6

Maths - Week 6
Lesson 2

How are you feeling today?

confident

relaxed

excited

sleepy

happy

curious

Walt: Draw a bar chart

S2S: I can

- include a title
- label the axis
- evenly space about numbers
- use a ruler to draw the bars

1) How many does each tally represent?

a) 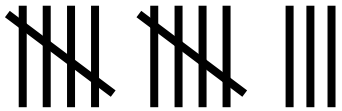

b) 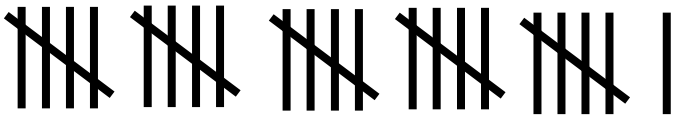

2) What comes next in each sequence?

a) 2, 4, 6, 8, 10, ___, ___, ___, ___, ___

b) 5, 10, 15, 20, 25, ___, ___, ___, ___, ___

c) 10, 20, 30, 40, 50, ___, ___, ___, ___, ___

3) What is the difference between

a) 8 and 12

b) 25 and 40

LET'S LEARN

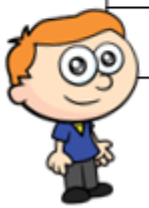

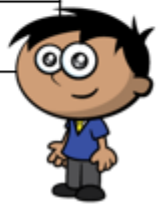

Type of vehicle	Tally	Total
car	𝍸 𝍸	10
bus	||	2
lorry	𝍸 |	6
motorcycle	||||	4

Day	Dogs seen
Monday	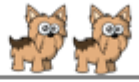
Tuesday	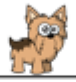
Wednesday	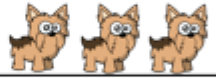
Thursday	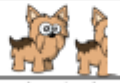
Friday	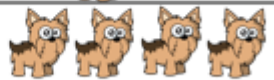

Key 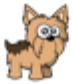 = 10 dogs

Player	Goals scored
Alex	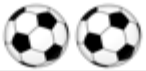
Jack	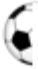
Mo	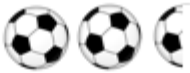
Rosie	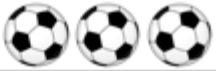
Whitney	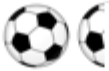

Key 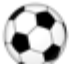 = 2 goals

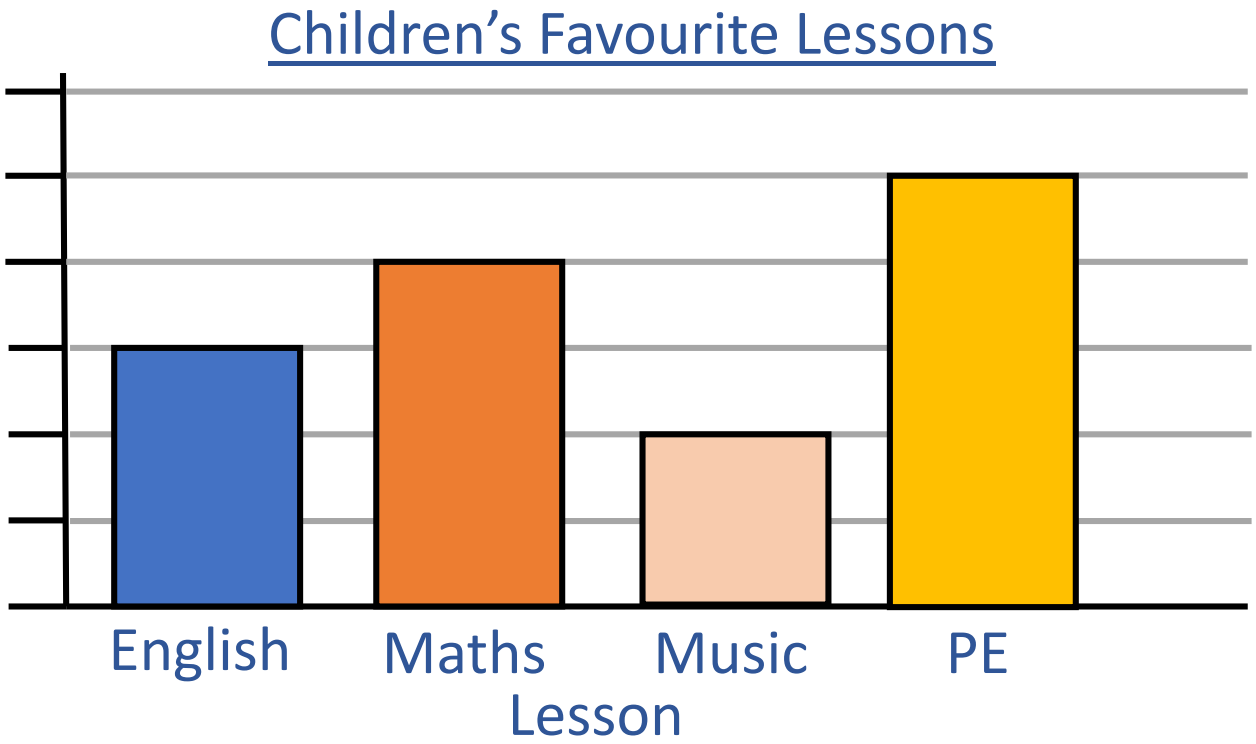

What do you notice?

The most popular lesson is ____.

____ is the least popular lesson.

More children voted for _____ than _____.

What other information would be useful?

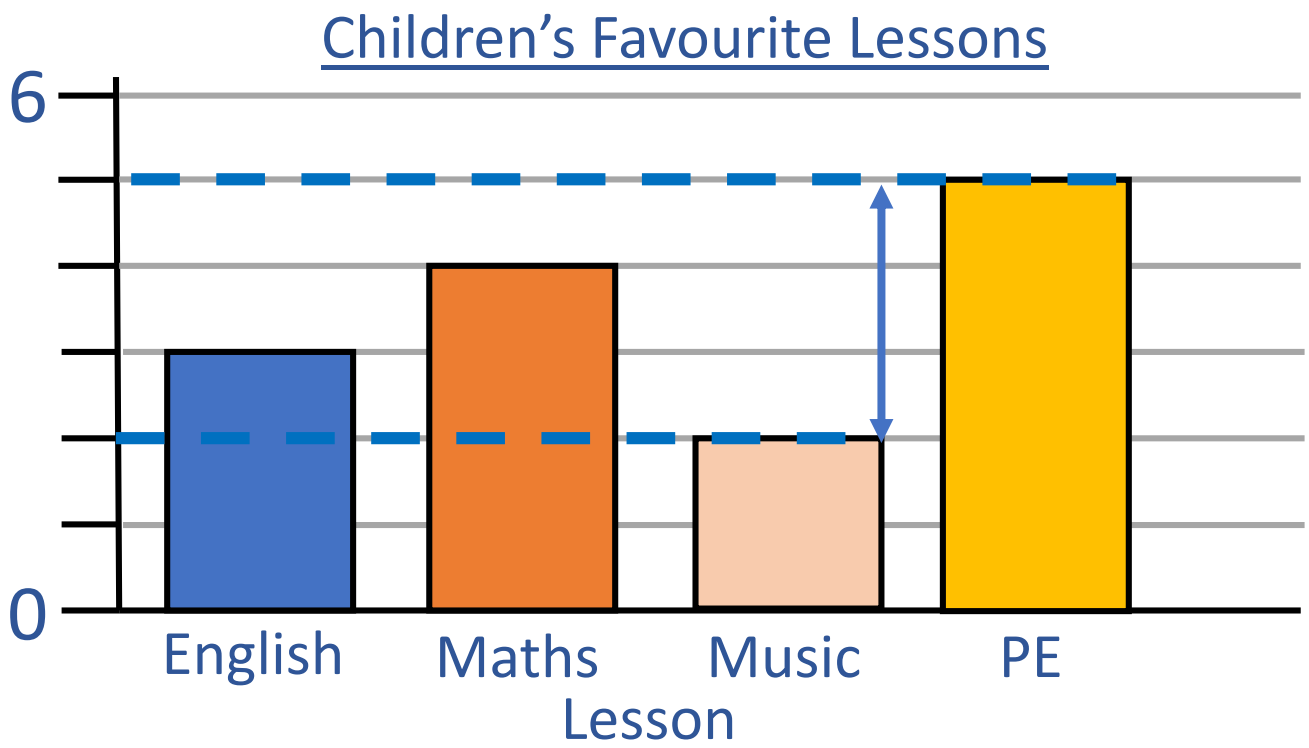

___ children chose PE.

____ children chose music.

___ more children chose PE than music.

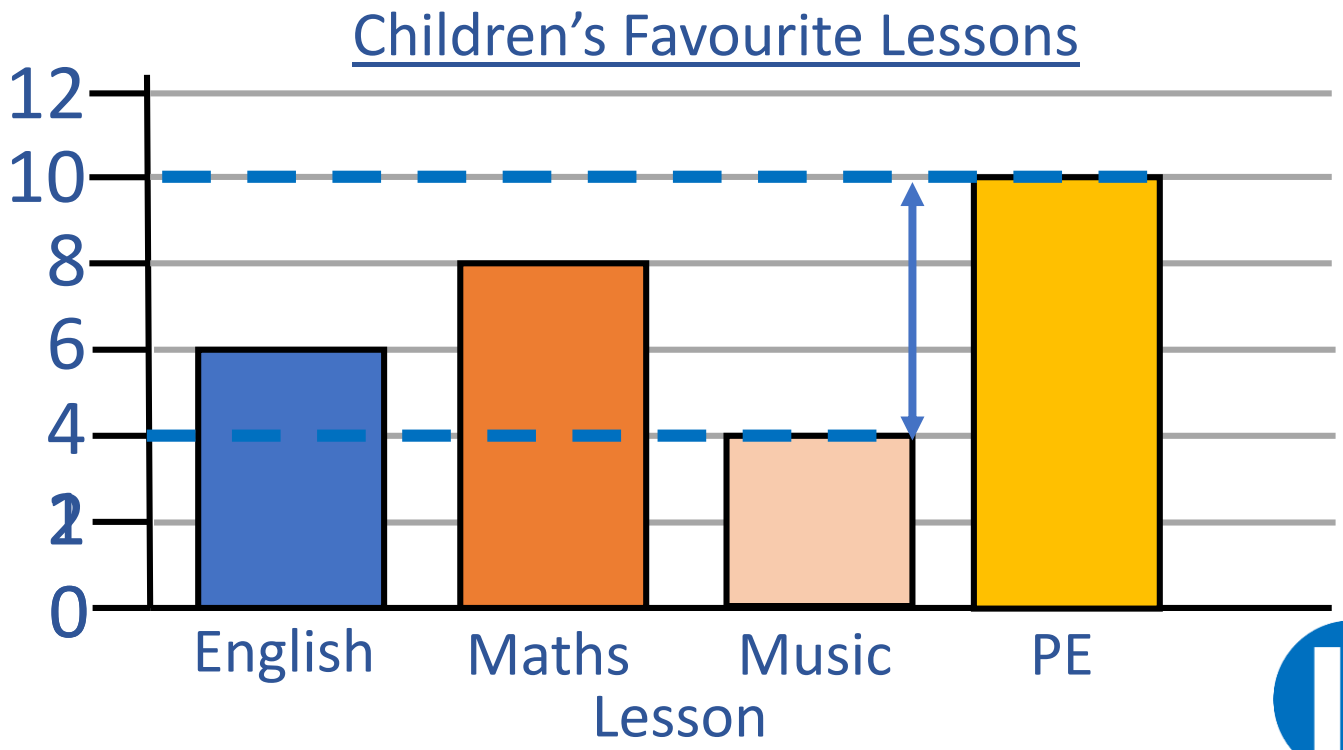

Have a think

How many children chose PE? ___

How many children chose music? ___

How many more children chose PE than music? ___

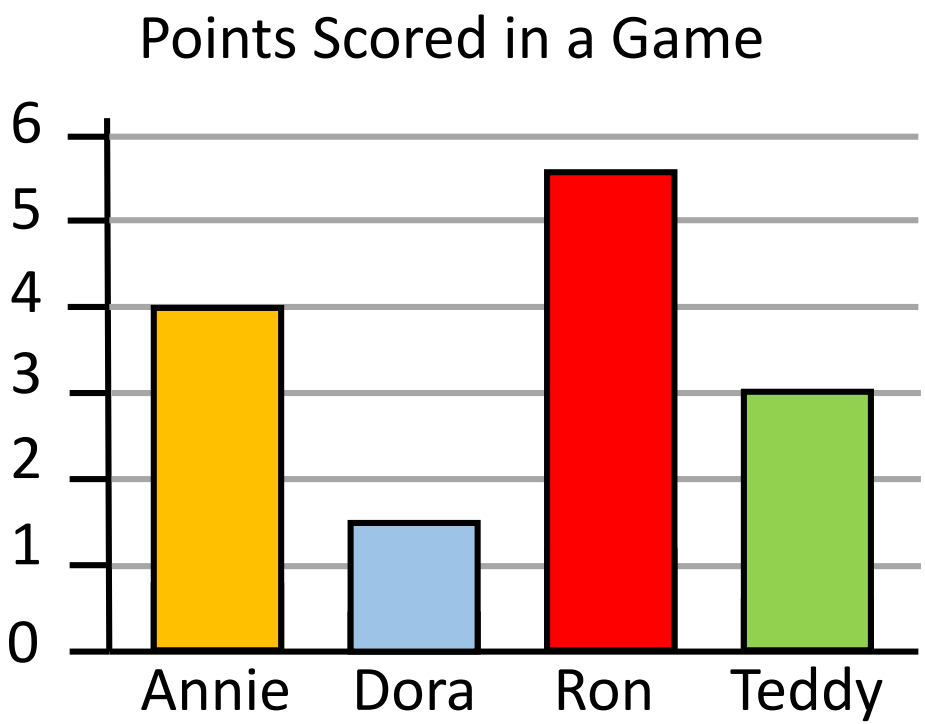

Player	Points
Annie	8
Dora	3
Ron	11
Teddy	6

Have a go

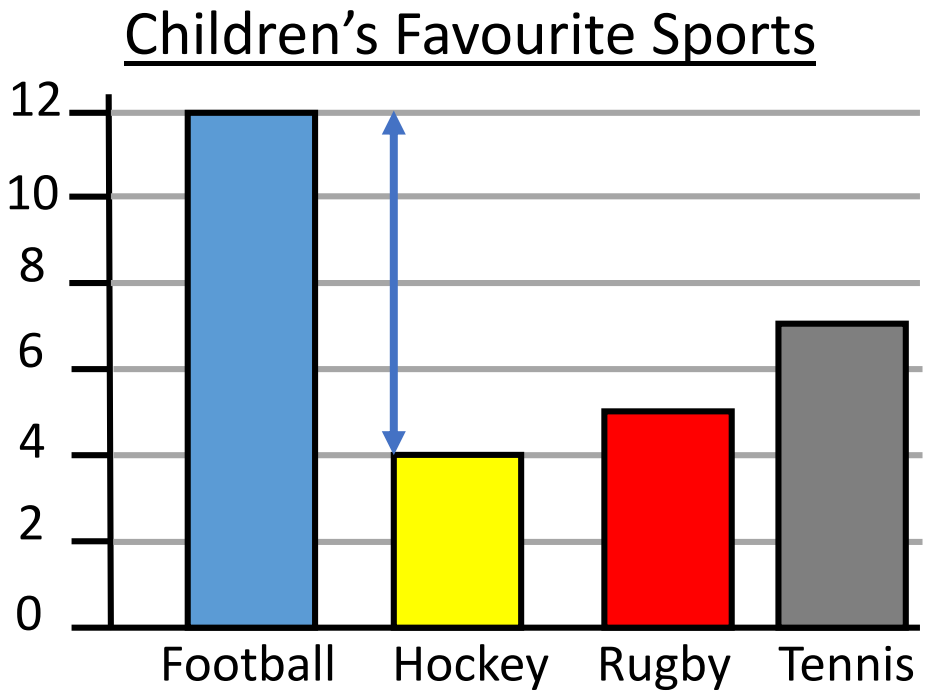

Draw a bar chart for this data.

Sport	Children
Football	卌 卌 ||
Hockey	||||
Rugby	卌
Tennis	卌 ||

Have a think

Have a think

1) Which sports were preferred by an odd number of children? _____ and _____

2) How many fewer children chose hockey than football? __

3) How many children were asked for their favourite sport? _____

Reflection – Traffic Lights

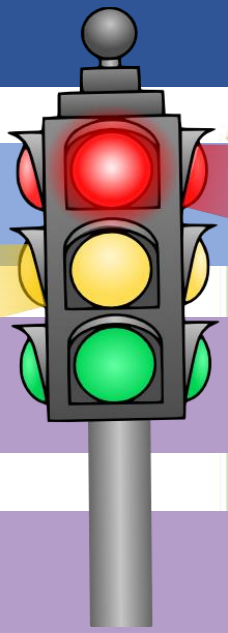

Where did I get to today?

I can now.....

I need more practice with…

I still need to learn how to .....

… include a title and label the axis

… use a ruler to draw the bars

…out evenly space out numbers

Sport	Children
Football	𝍸 𝍸 ||
Hockey	||||
Rugby	𝍸
Tennis	𝍸 ||

Draw a bar chart for this data. - **answers**

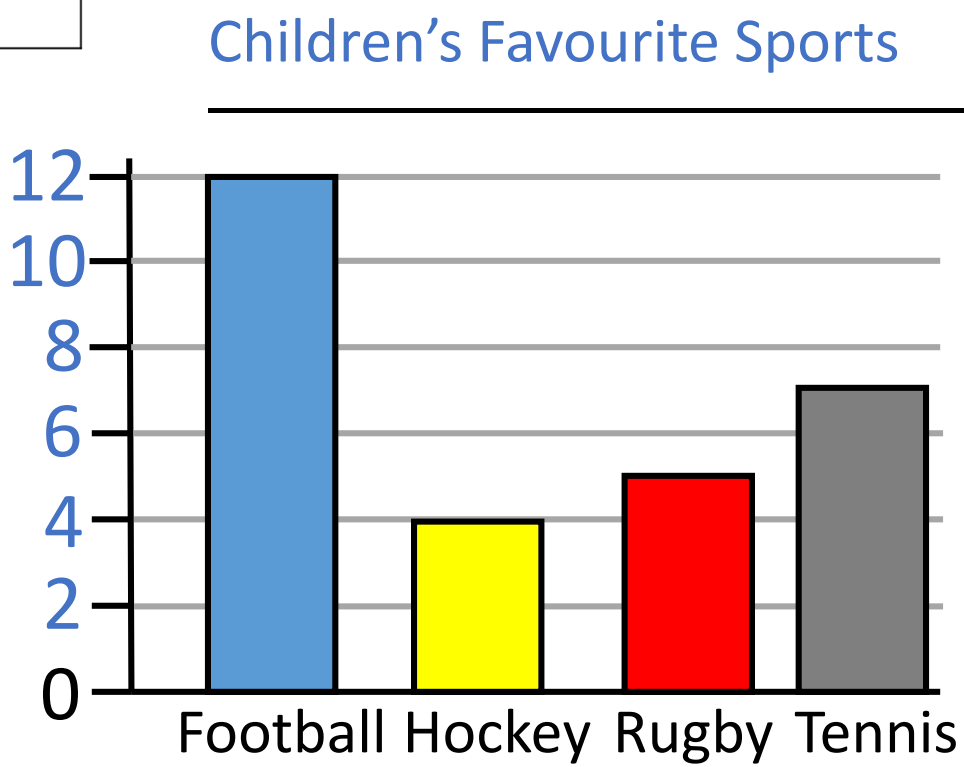

Have a think