Good Morning
Year 2
Friday 26th February 2021

Term 4 Week 1

Time Table

Morning

- Tricky fingers
- Spelling shed/
- Maths
- Recorded Assembly

- Break

- Zoom call check in
- English

Afternoon

- Lunch

- Independent Reading/ spelling test

- Foundation subject
- Times tables practice

- Home time

Tricky Fingers
8.40-9am

Get your fingers working!

- Play with some Lego or similar

Or

- Draw/colour a picture

- Sing and dance our “Wake up, Shake up” routine

Phonics 9-9.30am

Practise and learn these spellings from our **common exception** word list. They are on spelling shed to play there too.
https://www.spellingshed.com/en-gb/

eye, could, should, would, who, whole, any, m

Spelling Test

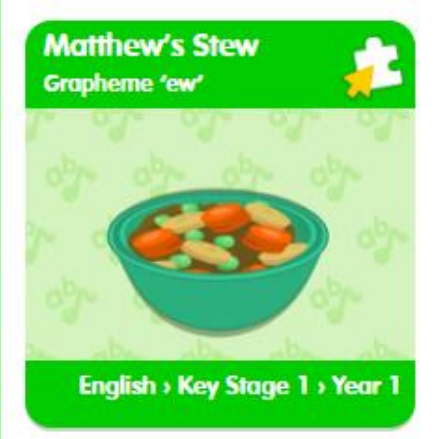

Log into Education City.
Your Pass word is on your blue sheet.
Find the class work section 'My City' that has been set for you.
Look for the Bee phonics icon
Term 4 Week 1.
Then select the Matthew's stew
Write down 5 words that use the 'ew' spelling pattern.

Maths
9.30-10.30amish

- Follow the link here for recording of Maths input
- Share recording with viewers: https://us02web.zoom.us/rec/share/FmK5cfEdI4rVAWr7LCrrcZlJUMBHNUX-GPw8K36jQCVh254VKjbK3P0EwMSbhZLw.xn9P9xggHdP-vVJ2

Friday 26th February 2021

WALT: solve problems involving multiplication.

S2S: I can

- Identify important words and numbers.
- Work out the number sentence I need to use.
- Answer the question.

Can you remember how to solve a word problem?

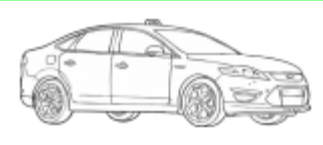

- Read the question carefully.

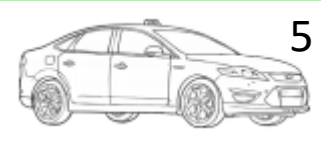

3 taxis arrive at the cinema. Each taxi has 5 people in. How many people are there altogether?

- Underline any important words and numbers.

3 taxis arrive at the cinema. Each taxi has 5 people in. How many people are there altogether?

- Decide which operation you need to use.

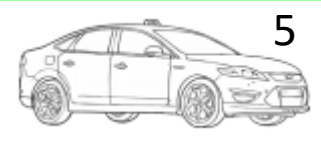

3 x 5 =

- Solve the number sentence.

3 x 5 = 15

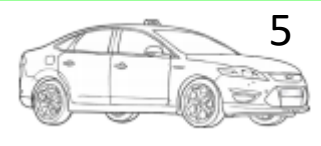

- Answer the question.

There are 15 people altogether.

Have a go.

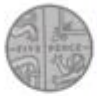

I have three 5p coins in my purse. How much money do I have altogether?

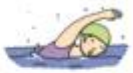

In a relay race, 4 children swim 2 lengths each. How many lengths are swum altogether?

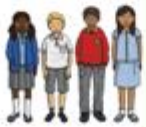

4 groups of children go on a school trip. There are 10 children in each group. How many children go on the trip?

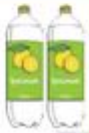

I buy 6 bottles of lemonade. If there are 2 litres in each bottle, how many litres of lemonade have I bought?

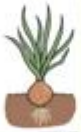

I plant my onions in 6 rows and put 10 onions in each row. How many onions do I plant?

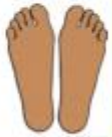

How many toes are there on 5 children?

- If you are finding this tricky try watching the power point that is on the class dojo.

Challenge Yourself

1. Would you rather have 3 boxes with 10 biscuits in or 5 boxes with 5 biscuits in? Explain your reasoning.

2.

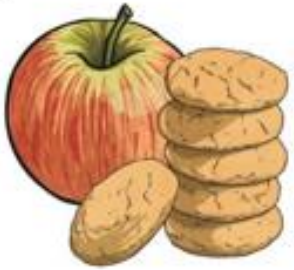

Would you rather have 4 trays with 5 apples in or 2 trays with 10 apples in? Explain your reasoning.

3.

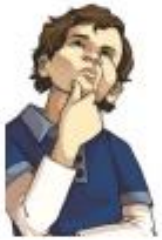

True or false? Explain your reasoning!

$2 \times 10 = 5 \times 4$

$2 \times 6 = 3 \times 5$

$5 \times 5 = 10 \times 3$

Answers

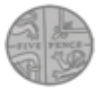

I have three 5p coins in my purse. How much money do I have altogether?

3 x 5p = 15p

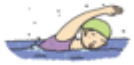

In a relay race, 4 children swim 2 lengths each. How many lengths are swum altogether?

4 x 2 = 8 lengths

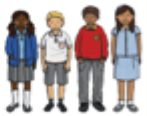

4 groups of children go on a school trip. There are 10 children in each group. How many children go on the trip?

4 x 10 = 40 children

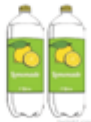

I buy 6 bottles of lemonade. If there are 2 litres in each bottle, how many litres of lemonade have I bought?

6 x 2 = 12 litres of lemonade

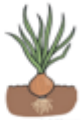

I plant my onions in 6 rows and put 10 onions in each row. How many onions do I plant?

6 x 10 = 60 onions

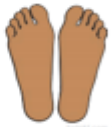

How many toes are there on 5 children?

5 x 10 = 50 toes

Challenge

3 boxes of 10 as that equals 30 which is more than 5 boxes of 5.

1. **Would you rather have 3 boxes with 10 biscuits in or 5 boxes with 5 biscuits in? Explain your reasoning.**

2.

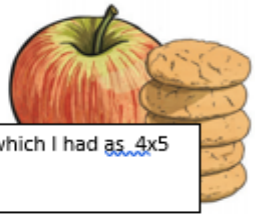

Would you rather have 4 trays with 5 apples in or 2 trays with 10 apples in? Expla reaso

I wouldn't mind which I had as 4x5 is equal to 10 x 2.

3.

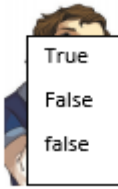

True or false? Explain your reasoning!

True

False

false

$2 \times 10 = 5 \times 4$

$2 \times 6 = 3 \times 5$

$5 \times 5 = 10 \times 3$

Extra power point slides to look at.

Multiplication Word Problems

×2, ×5 and ×10

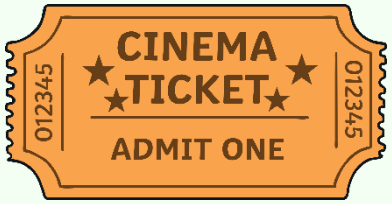

Tom buys **three cinema tickets** costing **five pounds each**.
How much does he spend?

Let's look at how you would work this out.

You could add…
Each ticket is £5 so you would add 5 for each cinema ticket.

5 + 5 + 5 = 15

If you are repeating the same number in an addition number sentence, this is a multiplication.

5 × 3 = 15
You can read this as '5 three times'.

Multiplication Word Problems

×2, ×5 and ×10

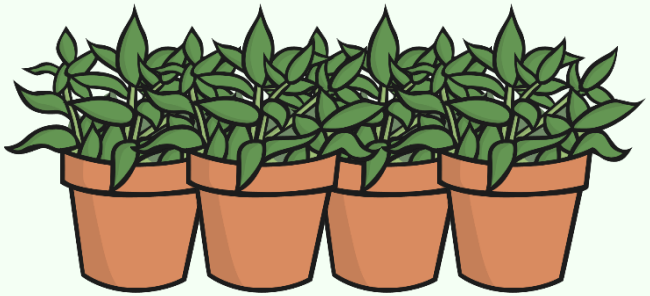

Sam has **four plant pots**.
She wants to plant **two beans in each pot**.
How many beans must she buy?

Let's look at how you would work this out.

You could add…
Sam wants to plant 2 beans in each pot.

2 + 2 + 2 + 2 = 8

If you are repeating the same number in an addition number sentence, this is a multiplication.

2 × 4 = 8
You can read this as '2 four times'.

Multiplication Word Problems

×2, ×5 and ×10

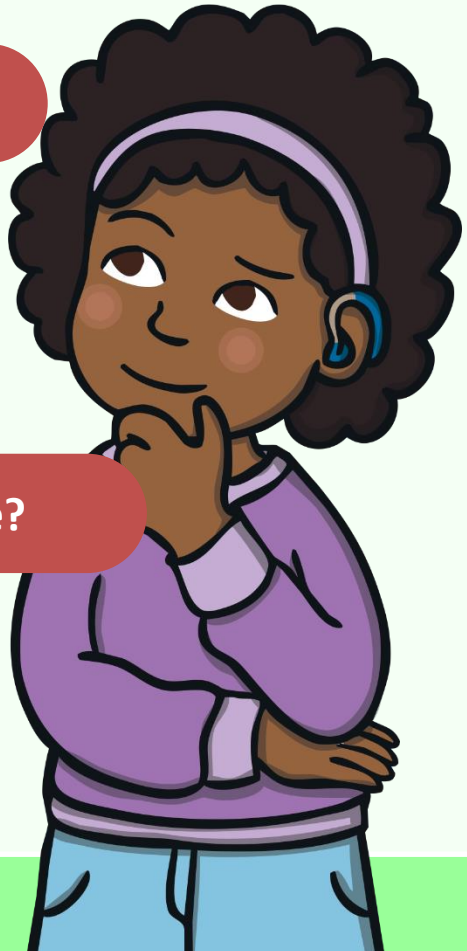

Five judges each give Mark a score of ten.
How much did he score altogether?

Can you show this as an addition number sentence?

Check your answer

10 + 10 + 10 + 10 + 10 = 50

Can you show this as a multiplication number sentence?

Check your answer

10 × 5 = 50
You can read this as '10 five times'.

Multiplication Word Problems

×2, ×5 and ×10

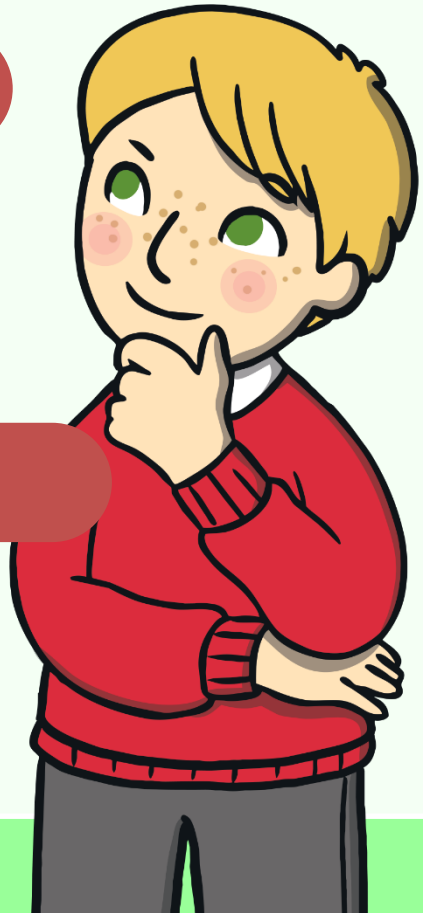

There are **six sunflowers** in the garden. Each sunflower has **five petals**. How many petals do the sunflowers have altogether?

Can you show this as an addition number sentence?

Check your answer

5 + 5 + 5 + 5 + 5 + 5 = 30

Can you show this as a multiplication number sentence?

Check your answer

5 × 6 = 30

Multiplication Word Problems

×2, ×5 and ×10

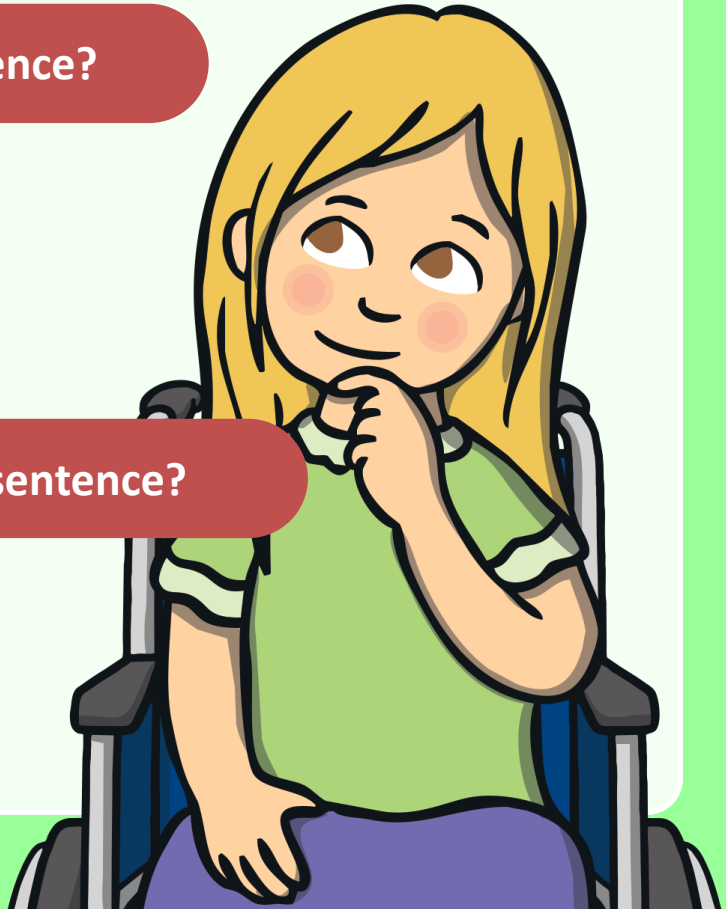

A large taxi can carry **ten people** to the party. If **three taxis** arrive at the same time. How many people arrive at the party?

Can you show this as an addition number sentence?

Check your answer

10 + 10 + 10 = 30

Can you show this as a multiplication number sentence?

Check your answer

10 × 3 = 30

Assembly

- **Watch Mrs Crittenden's assembly when the zoom link comes through**

Break
10.30-10.45am

- **Have a walk or play with some toys**
- **Have a drink of water and a fruit snack**

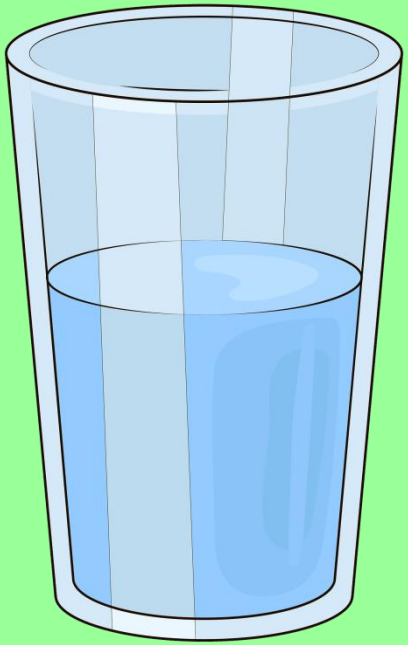

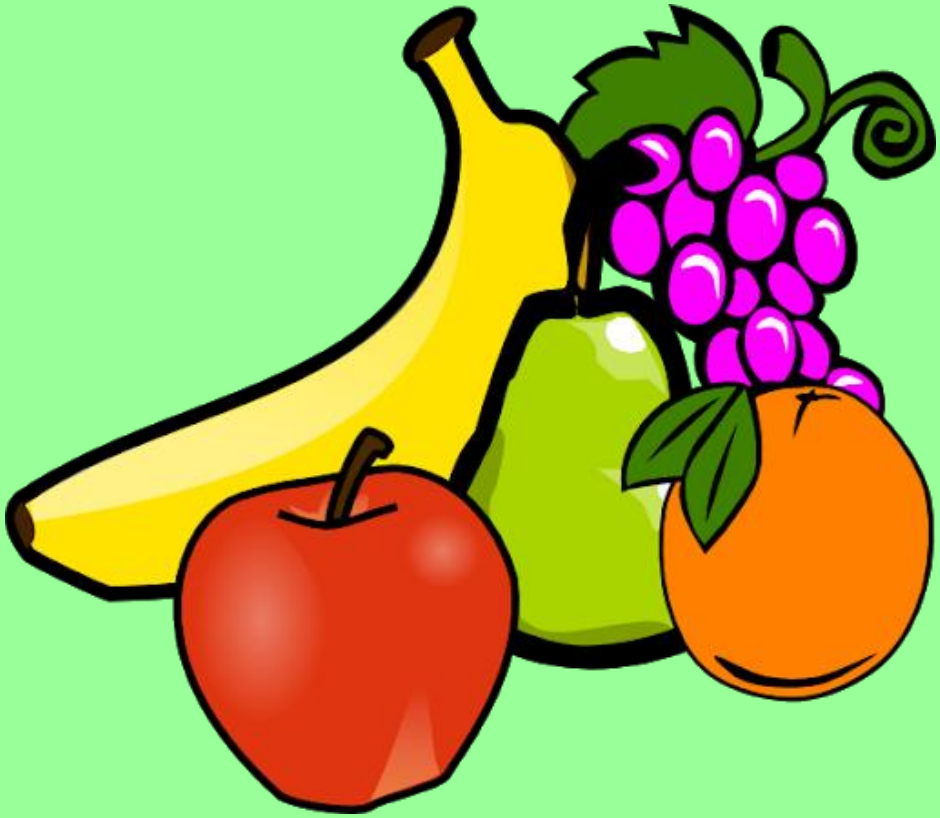

Zoom Call Check in 10.45-11am

- Hello Year 2 how are you doing today?
- Zoom link on parentmail

English
11am-12pm

English Input video

Share recording with viewers:

https://us02web.zoom.us/rec/share/yFvOnUNy7P9D2GFzq8uNINWK2kmu5rETtyL-RxymzsigpZxY-DBSIAhksMVQHpJK.AqshYH8ELfM5SFLL

Continued from Thursday

Friday 26th February 2021

WALT: write a non-chronological report

S2S: I can

- use features of a report
- write facts
- write accurate sentences

Over the last couple of days we have learnt a lot about cats.

Complete your own non-chronological report about cats.

Title: _____

Introduction:

_____

_____

_____

_____

_____

Sub-heading: _____

_____

_____

Sub-heading: _____

_____

_____

_____

Fun Fact!

Sub-heading: _____

_____

_____

Check your writing

- Read through your writing
- Check it makes sense
- Go through the checklist
- Have you got all full stops and capital letters?

Did I...
use a title?
write an introduction?
put information into sections?
give each section a sub-heading?
use facts?

If you have completed your own report about cats and need something else to do. Then complete this comprehension about tigers.

Is it a good Non-chronological report?

What features can you find as you read it?

Tigers

What Do Tigers Look Like?

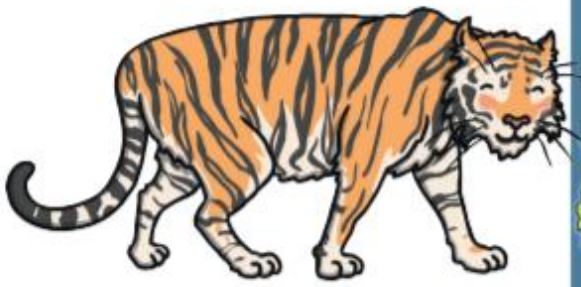

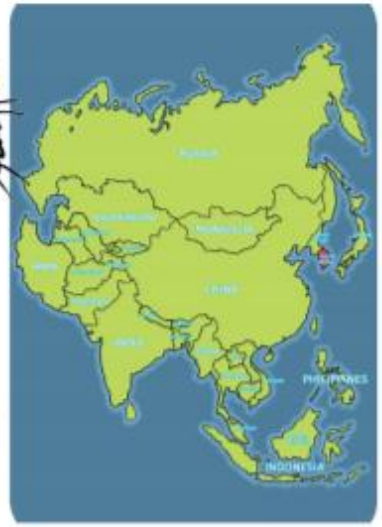

Tigers are the biggest of the big cats. Most tigers have orange fur with black stripes. Some tigers have black or white fur with light brown stripes. The stripes help the tigers to hide from other animals when they are hunting. They have long legs to help them run fast and sharp claws to catch and kill their food. They also have a very long tail.

Where Do Tigers Live?

Most tigers live in Asia. Some live in the cold parts of the north, others live in the south where it is hotter. Tigers live in forests. They like to be on their own

What Do Tigers Eat?

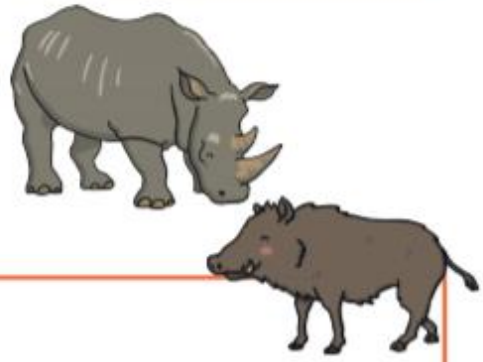

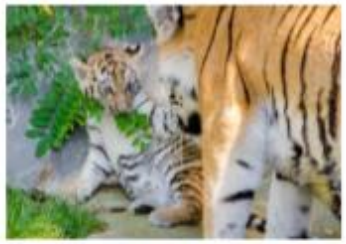

Tigers eat meat. They hunt for food at night. They creep up on the animal and bite it with their strong, sharp teeth. Tigers eat rhinos, horses and other animals.

Did You Know...?
Baby tigers are called cubs.

Questions

1. What do tigers have on their fur? Tick one.

   - ○ stripes
   - ○ spots
   - ○ flowers

2. Which word describes a tiger's tail? Tick one.

   - ○ curly
   - ○ short
   - ○ long

3. Where do most tigers live? Tick one.

   - ○ Africa
   - ○ America
   - ○ Asia

4. What is a baby tiger called? Tick one.

   - ○ a piglet
   - ○ a calf
   - ○ a cub

5. What do tigers eat? Tick one.

   - ○ meat
   - ○ fish
   - ○ eggs

Answers

Answers

1. What do tigers have on their fur? Tick one.
   - ✓ stripes
   - ○ spots
   - ○ flowers
2. Which word describes a tiger's tail? Tick one.
   - ○ curly
   - ○ short
   - ✓ long
3. Where do most tigers live? Tick one.
   - ○ Africa
   - ○ America
   - ✓ Asia
4. What is a baby tiger called? Tick one.
   - ○ a piglet
   - ○ a calf
   - ✓ a cub
5. What do tigers eat? Tick one.
   - ✓ meat
   - ○ fish
   - ○ eggs

Lunch
12-1pm

- **Have a walk, draw a picture or play with some toys**

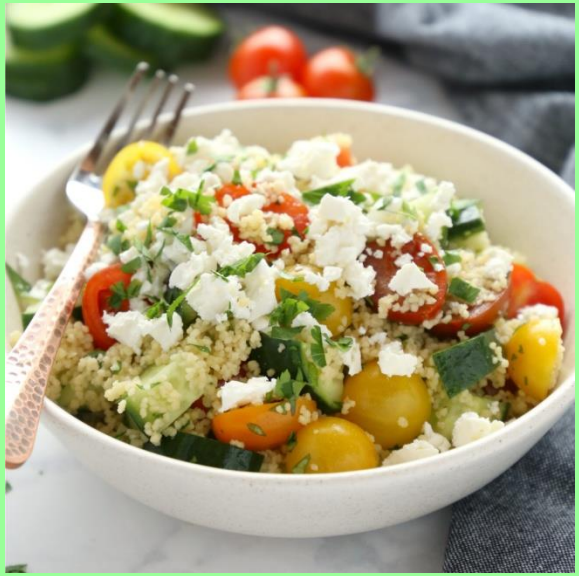

- **What will you eat for lunch today?**

Reading and Story time 1-1.30pm

- Own independent Reading 1pm-1.15pm
- Follow the link below and choose a story to listen
- https://www.bbc.co.uk/iplayer/episodes/b00jdlm2/cbeebies-bedtime-stories

D&T Textiles Sewing

1:30-2:30pm

Watch and follow the tutorial videos as an introduction to learn the basics of sewing.

- https://www.youtube.com/watch?v=RycqcXvRZvc
- How to thread a needle and tie a knot.
- https://www.youtube.com/watch?v=s4yicT3Edbs
- How to sew a running stitch.
- https://www.youtube.com/watch?v=c7oQfYXqF4M
- Learn to do a running stitch.

- Use any piece of material you have available. An old t shirt could be used to practise a running stitch. Or you could cut up an old pair of socks.
- If you do not have the resources then just watch the videos. ☺
- Next week we will try to sew two pieces of material together to make something.

Art

1:30-2.30pm

WALT: sketch

- Have a go at drawing a cat. Do your best from memory.
- After you have drawn your cat then draw another following this tutorial video.
- https://www.youtube.com/watch?v=YPB2R8YqWXc

I'd like to see a picture of your two drawings side by side.

Times tables Maths

- Times tables Rock Stars https://ttrockstars.com/
- We've been practising x2 x5 x10 tables all week so good luck.
- Write your times tables and the divisions on a piece of paper. Then you can refer to the divisions when on TTRS as it can be a bit tricky at first.

Home time
3pm

- I hope you had a wonderful day ☺
- Enjoy your time at home
- Thank you for sending your learning on Class Dojo.

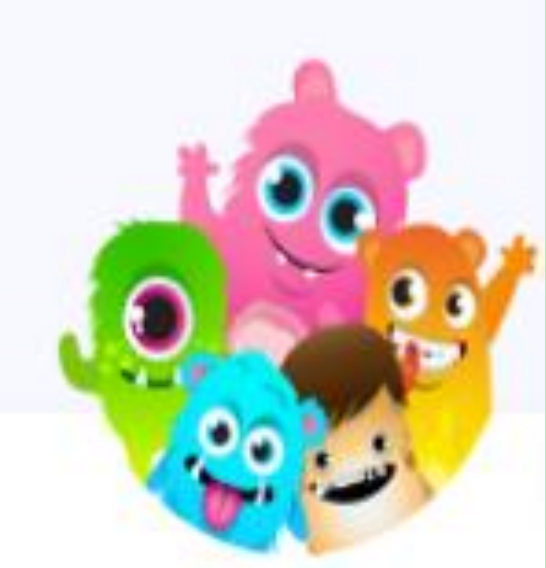

- See you tomorrow

- Year 2 Team ☺