Maths Learning Measurement: Length and Height

Term 4 week 2 lesson 3

We are learning to...

WALT: compare lengths and heights S2S

(steps to success):

I can:

- use objects to compare taller and shorter
- use objects to compare longest and shortest
- compare the heights of my friends

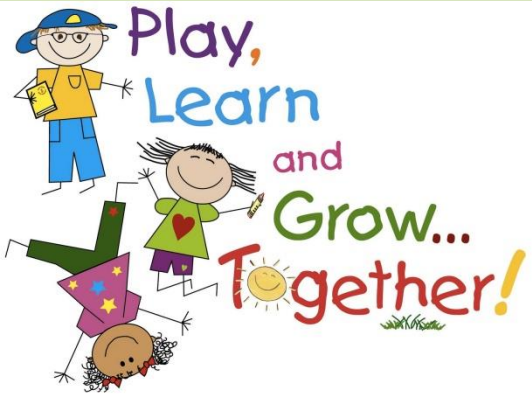

In focus...

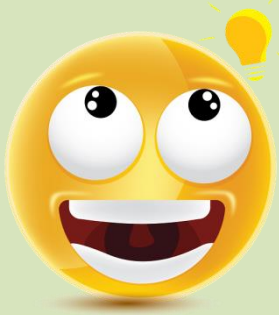

Practise your counting...
Can you count in the following ways?
0 to 50 in 1's and back down
0 to 20 in 2's and back down
0 to 100 in 10's and back down
0 to 50 in 5's and back down

Keep practising the ones you are finding tricky. Can you count even further?

Lets learn

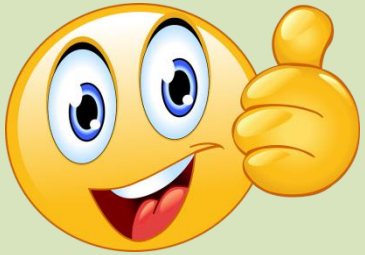

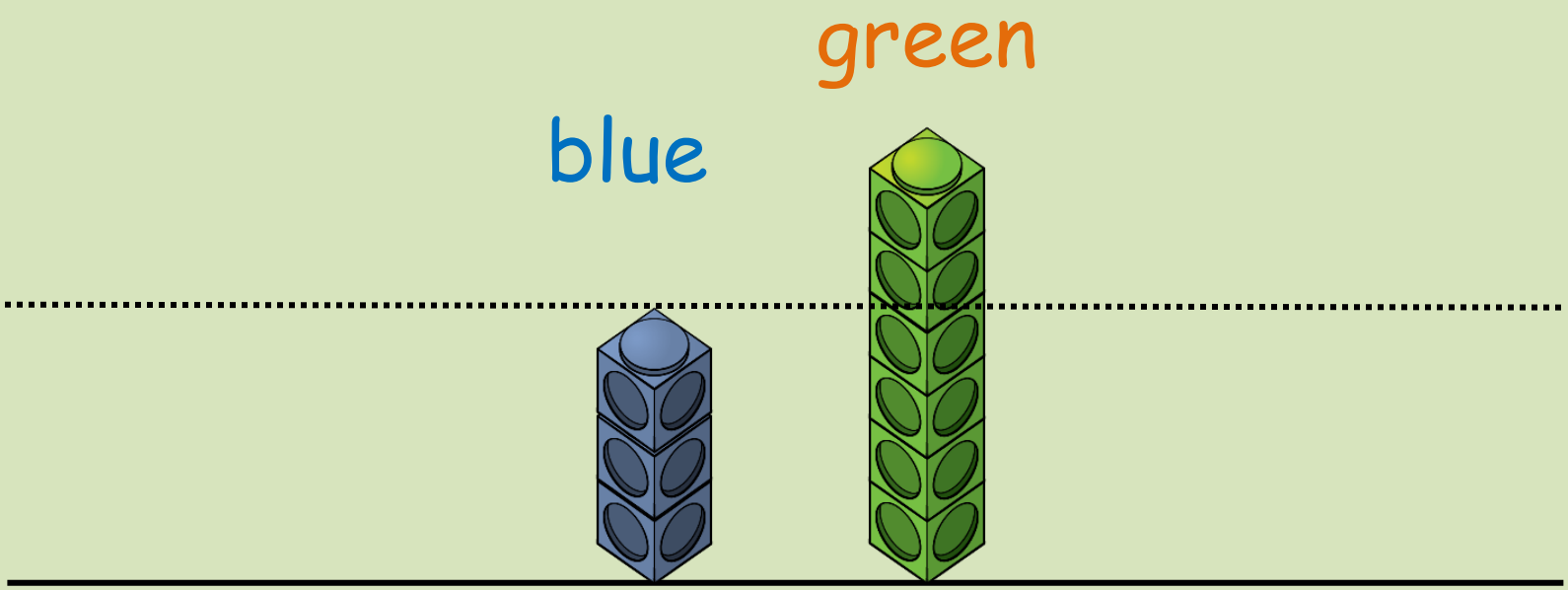

Let's compare...

Have a think

The tower is taller.

The tower is shorter.

Let's compare height
Who is shorter?

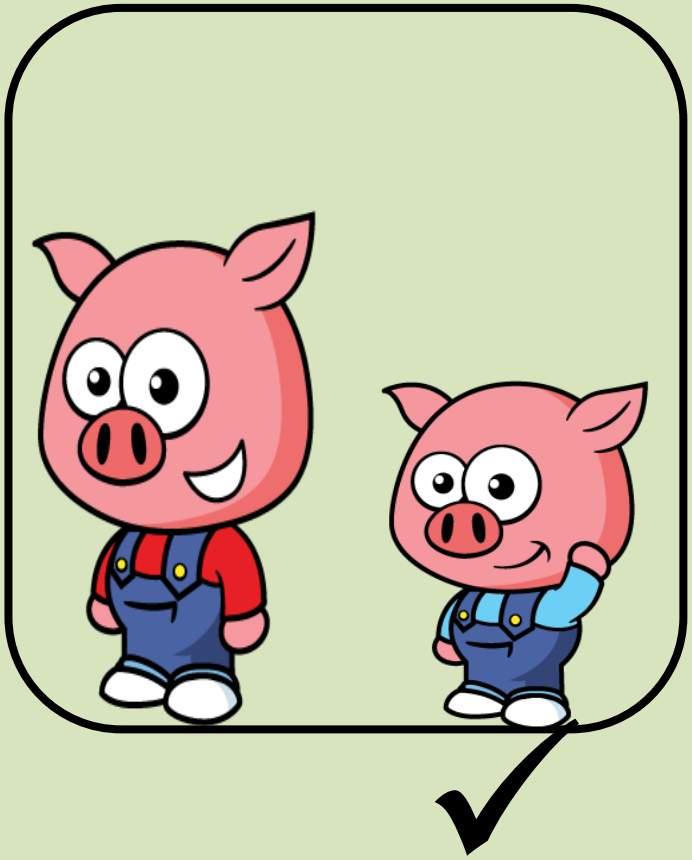

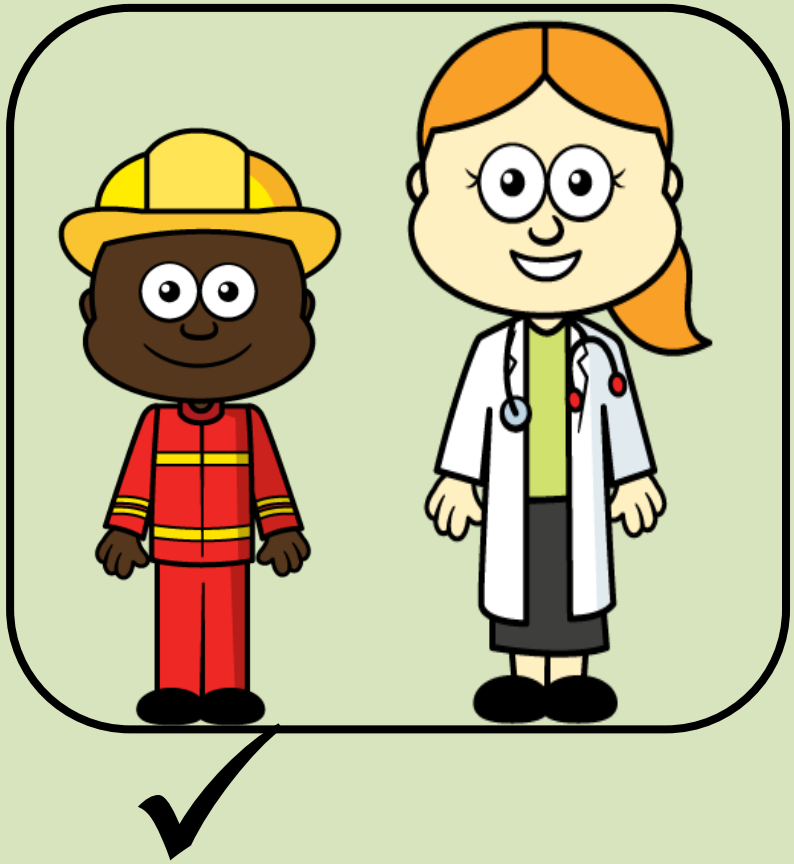

Let's compare height

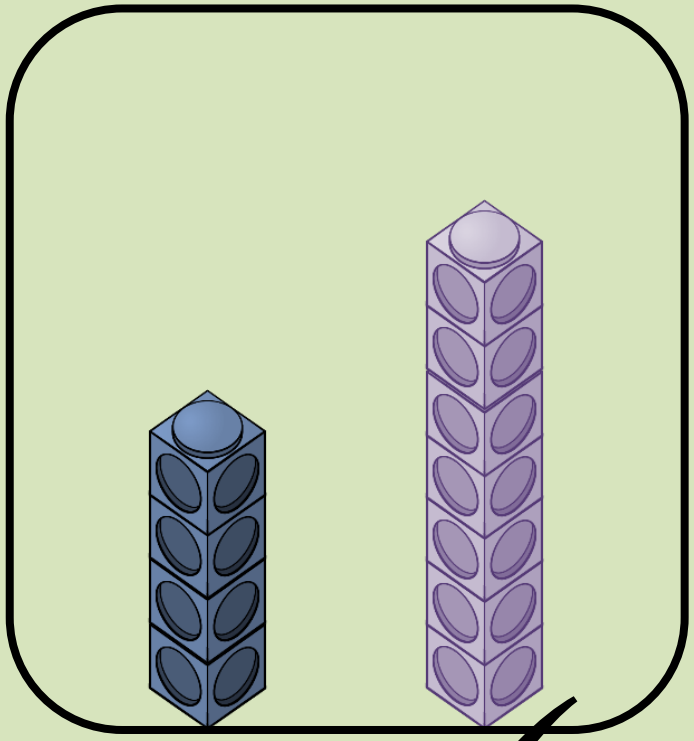

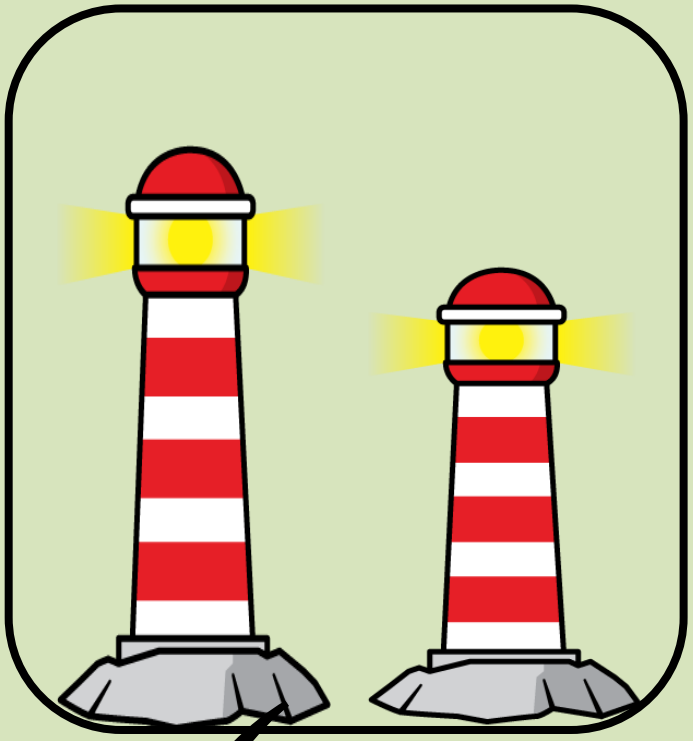

Have a think

Which is taller?

Let's compare length!

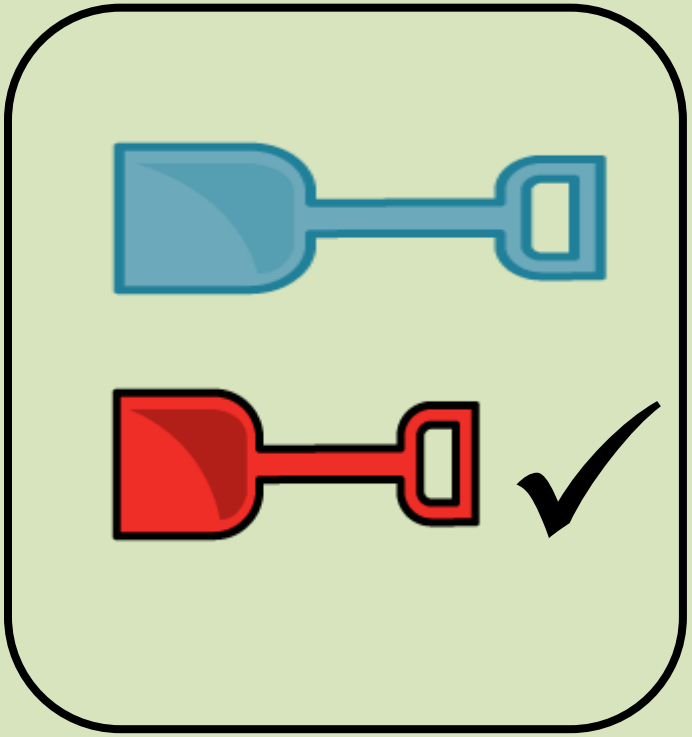

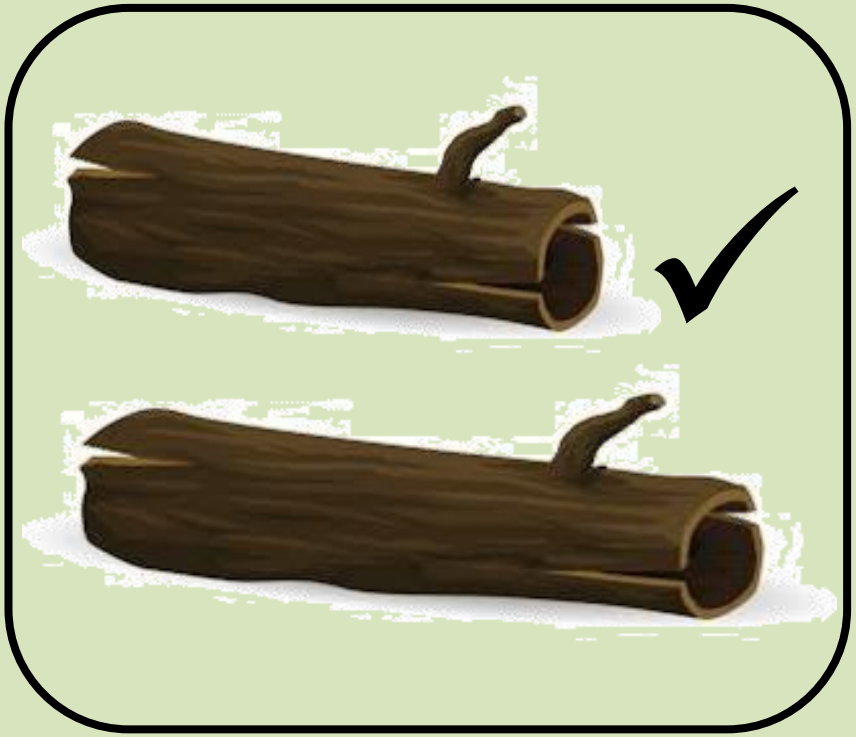

Have a think

Which is shorter?

Which is longer?

Which is shorter?

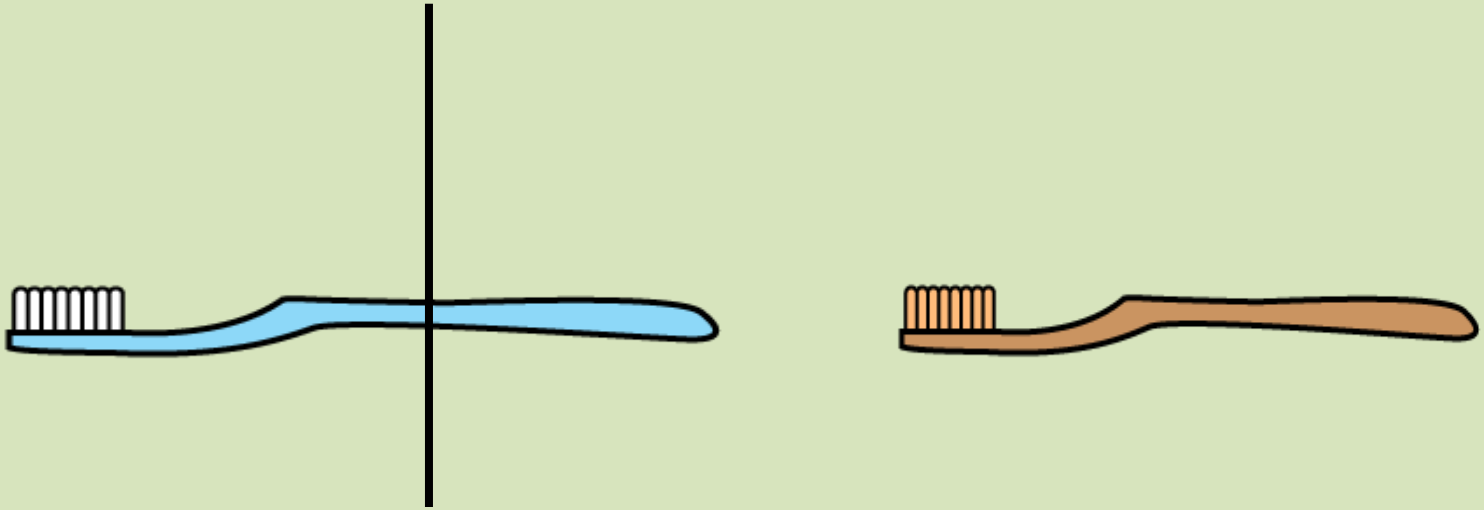

The blue toothbrush is longer.

The green toothbrush is shorter.

Guided practise

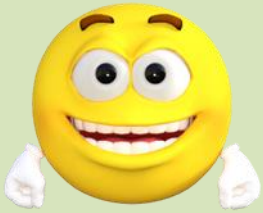

Let's compare...

Have a think

Can you put these in order from shortest to tallest?

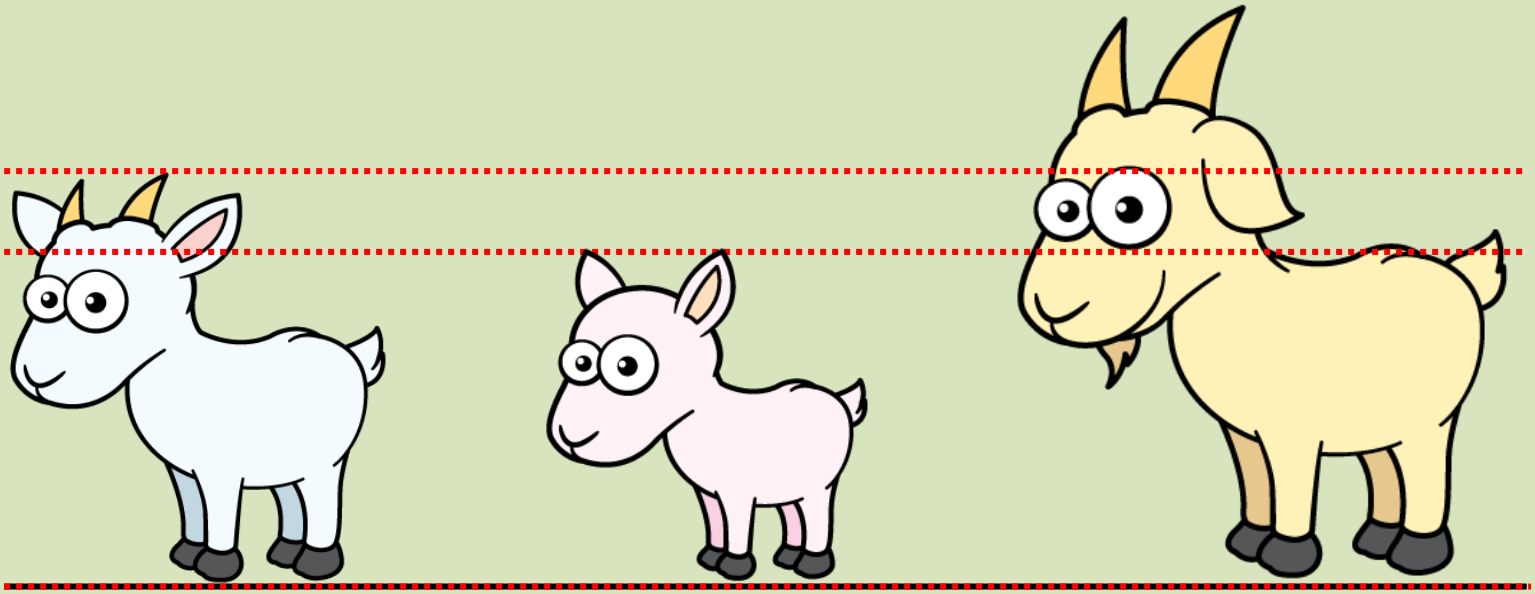

shortest

tallest

Can you put these in order from longest to shortest?

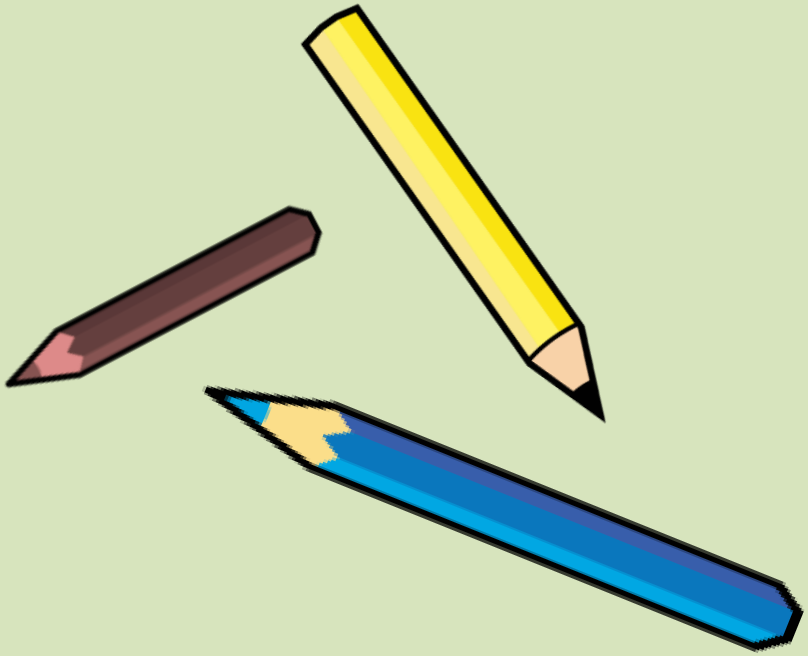

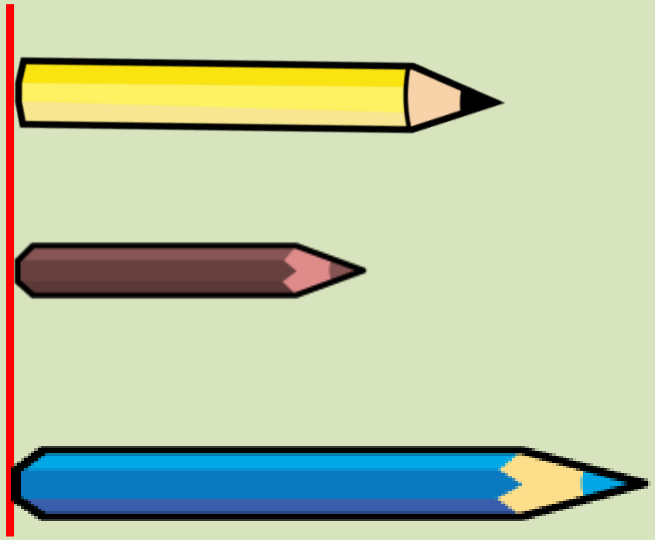

Have a think

longest

shortest

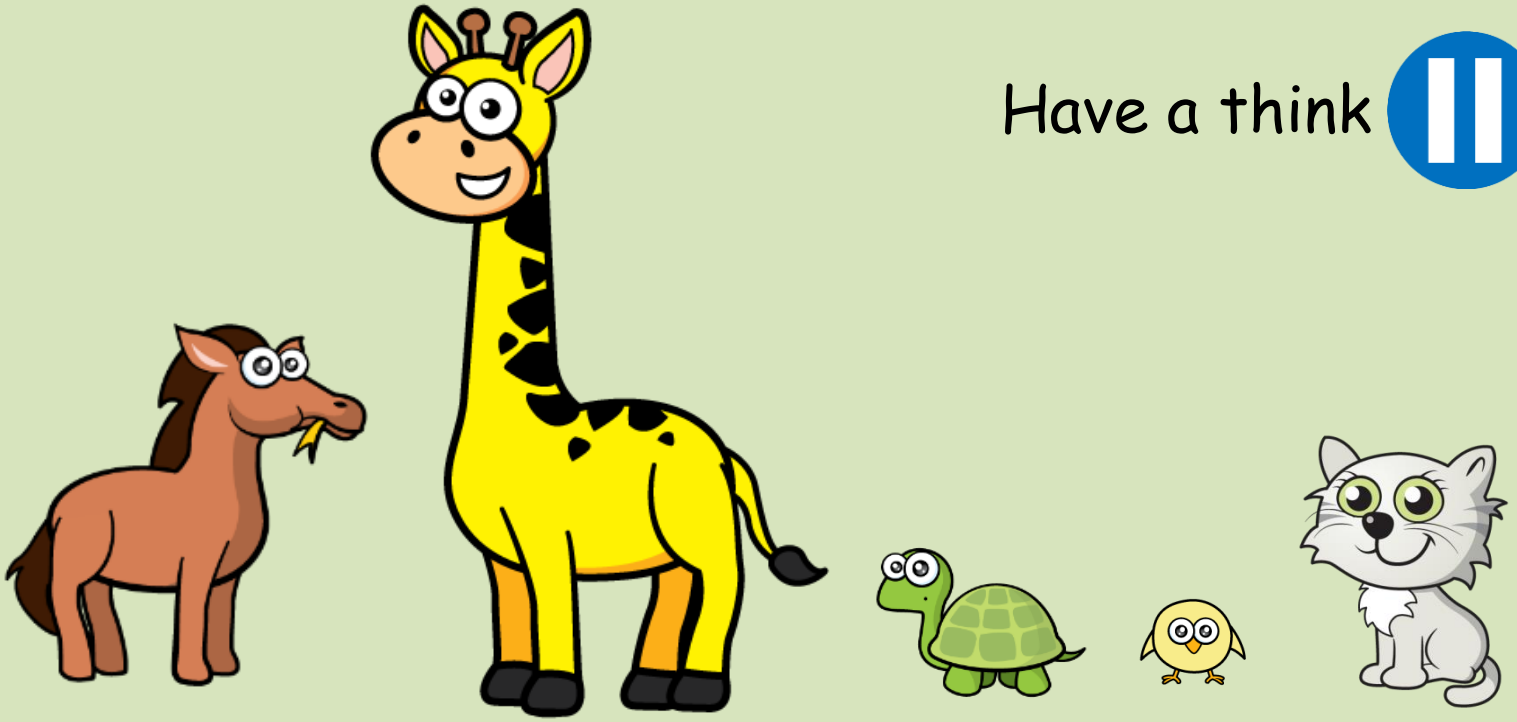

Have a think

The 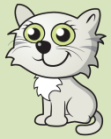 is taller than the 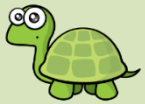 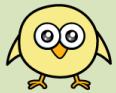

The 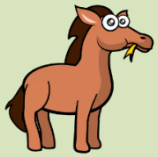 is shorter than the 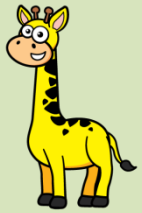

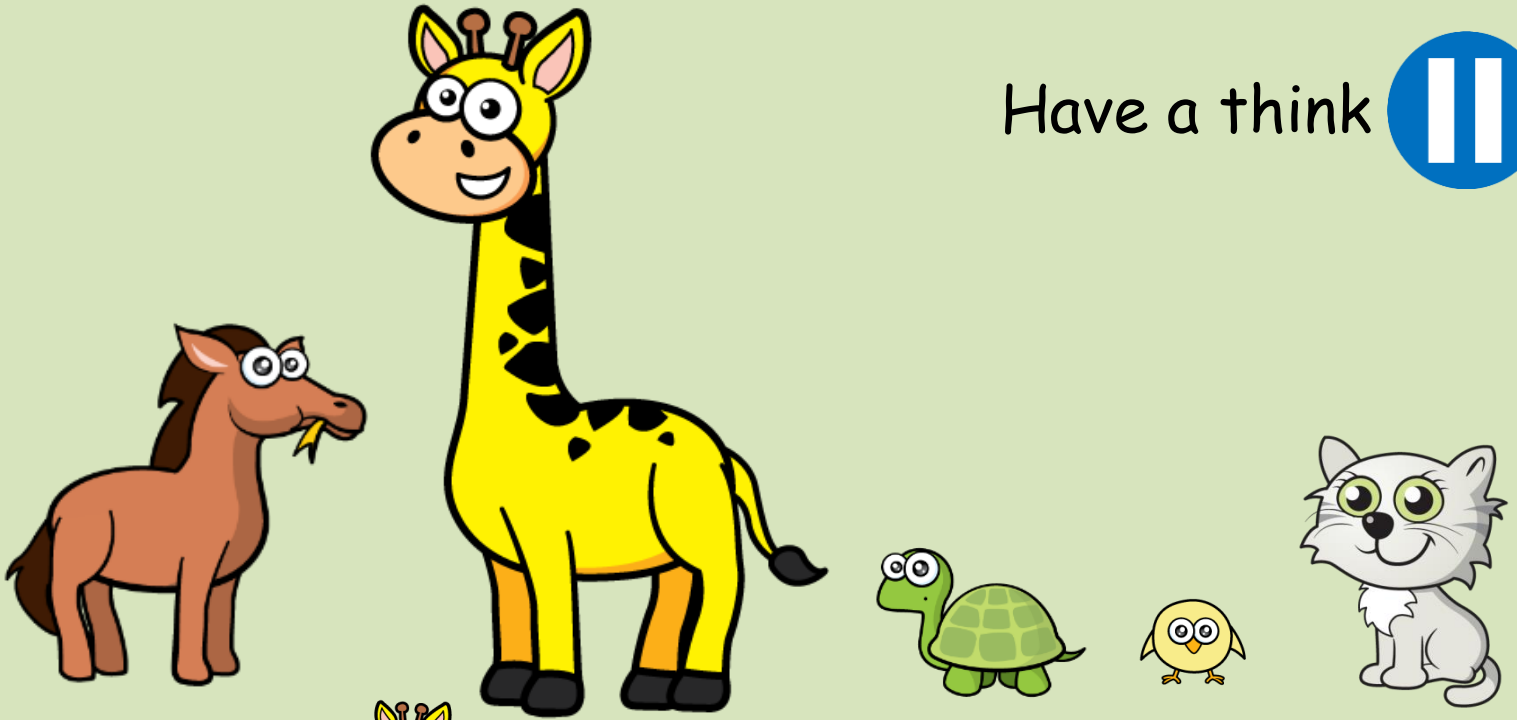

Have a think

The 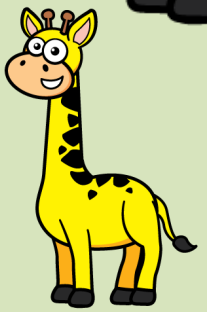 is the tallest .

The 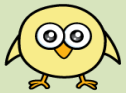 is the shortest .

Independent practise

Compare lengths and heights

1 a)

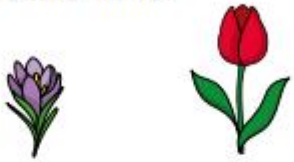

Tick the taller flower.

b)

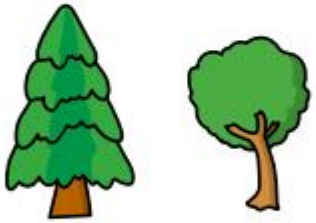

Tick the shorter tree.

c)

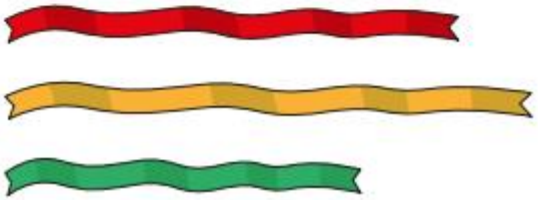

Tick the longest ribbon.

d)

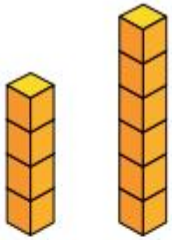

Tick the taller tower.

2 Complete the sentences.

A 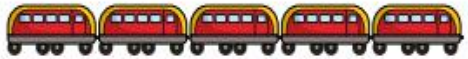

B 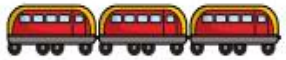

C 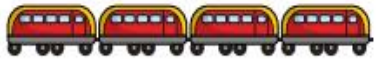

- C is longer than _____
- _____ is the longest train.
- _____ is the shortest train.

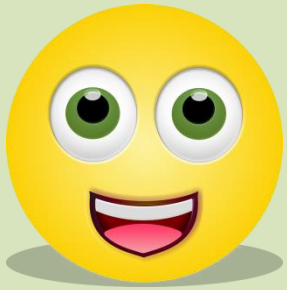

3 Complete the sentences.

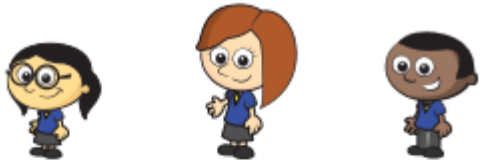

Annie Rosie Mo

a) _____ is the tallest.

b) Mo is taller than _____.

c) _____ is the shortest.

Compare the heights of your friends.

Plenary

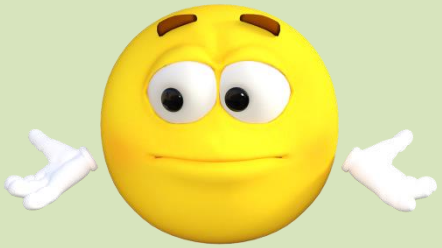

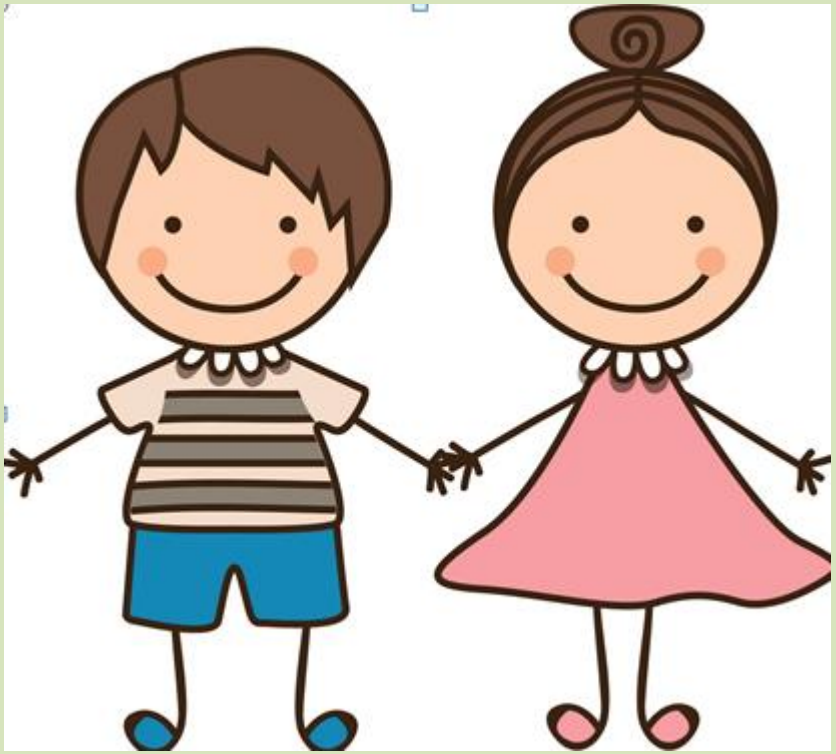

Mrs Bunting believes that the girl is taller than the boy. Is she correct? How do you know?