Good Morning
Year 2
Monday 1st March 2021

Term 4 Week 2

Time Table

Morning

- Tricky fingers
- Phonics/Spelling shed
- Maths
- Assembly (zoom recording)

- Break

- Zoom call check in 10.45am
- English

Afternoon

- Lunch

- Independent Reading/Read your spellings
- Foundation subject
- Times tables practice

- Home time

Tricky Fingers
8.40-9am

Get your fingers working!

- Play with some Lego or similar

Or

- Draw/colour a picture

- Sing and dance our “Wake up, Shake up” routine

Phonics 9-9.30am

Practise and learn these spellings from our **common exception** word list. They are on spelling shed to play there too.

https://www.spellingshed.com/en-gb/ **move, prove, improve, even, clothes, bath, path, plant**

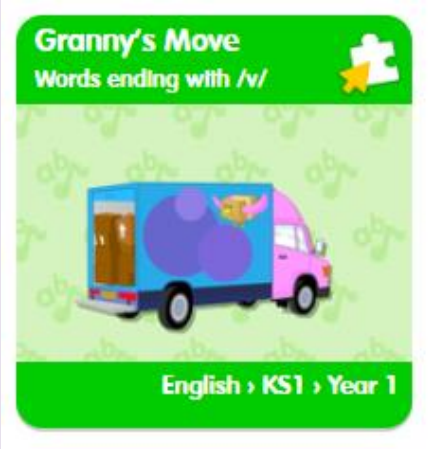

Log into Education City.
Your Pass word is on your blue sheet.
Find the class work section 'My City' that has been set for you.
Look for the Bee phonics icon
Term 4 Week 2 to recap phase 4 & 5 sounds.
Then select the Granny's move
Write down 5 words that use the 'v' spelling pattern.

Maths
9.30-10.15am

- Follow the link here for recording of Maths input
- Share recording with viewers:
- https://us02web.zoom.us/rec/share/aavhe4xIyZN1rafW2SdybXahX6bAwZia-X2V-IybKs3NTFHtjVa9krpETdSTq8Ll.TauQaVPgDEAiltzE

- The sheets are on the class website but you can just write your answers in the back of your home learning book.

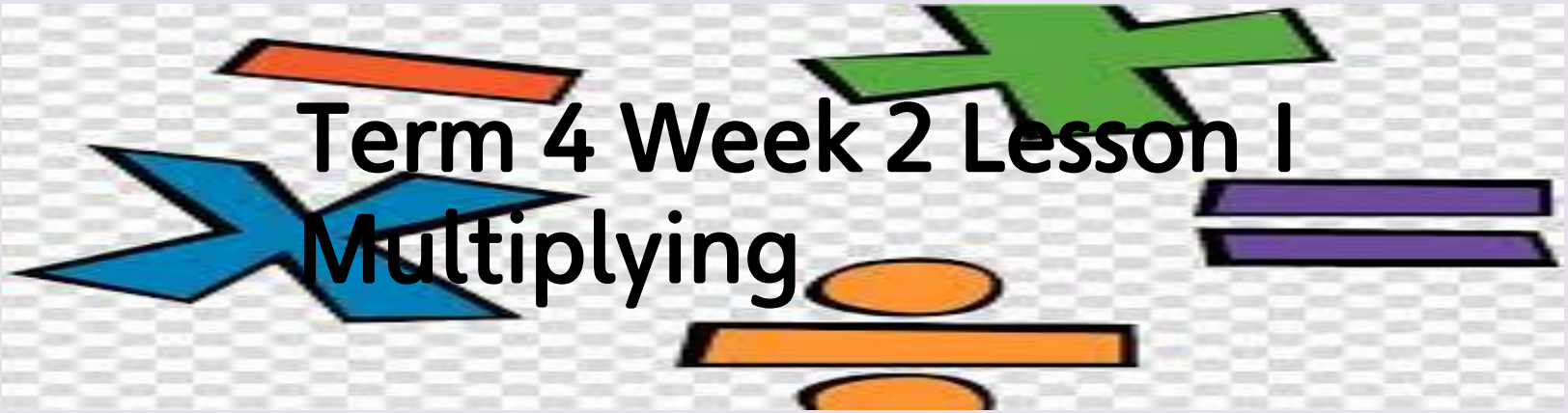

Term 4 Week 2 Lesson 1 Multiplying

WALT: use our multiplication skills

S2S I can

- recognise when I can multiply
- say my two times table
- use my two times table to solve problems

Starter: counting in two's
https://www.bbc.co.uk/bitesize/articles/z693rj6

- Do you notice a pattern?
- Are the numbers odd or even?
- Do we include 0?

Let’s look at this together.

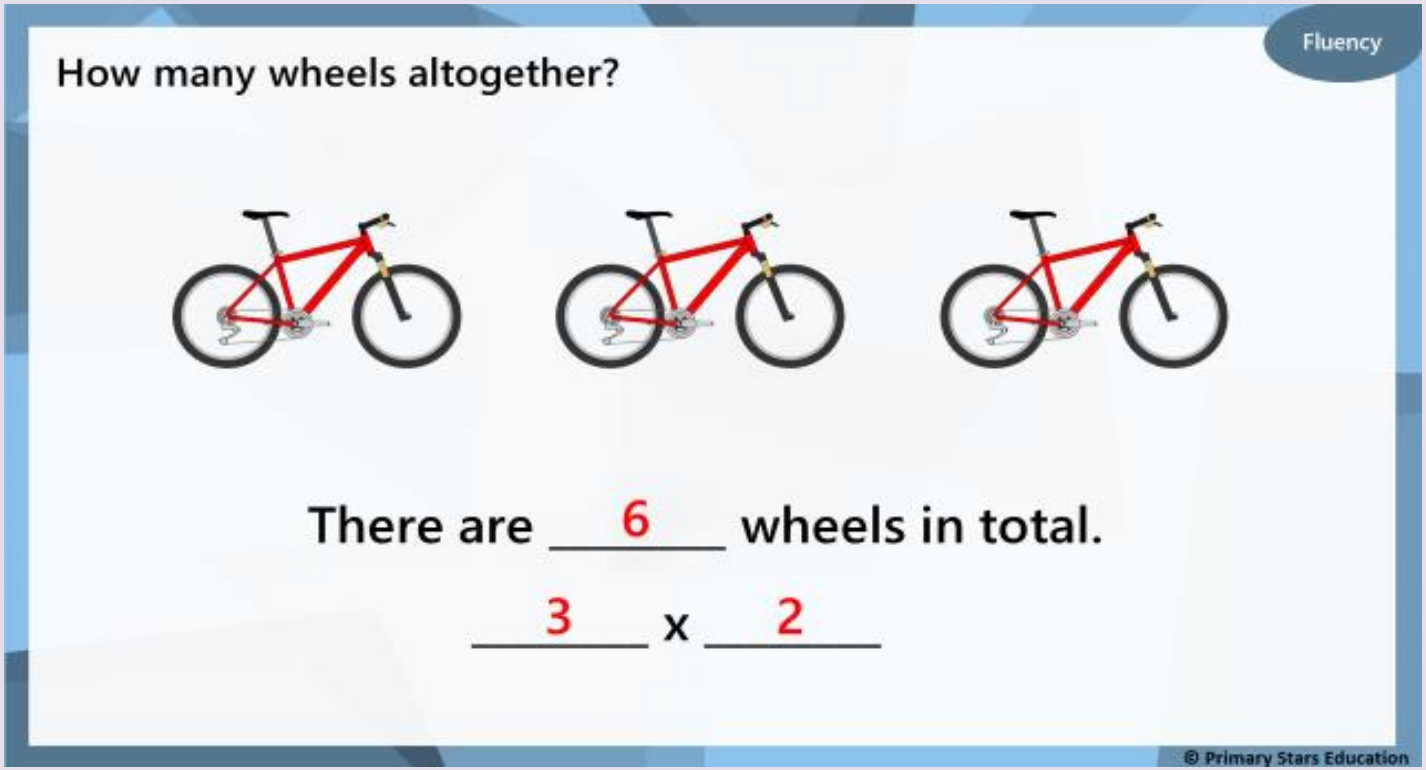

Let's look at this together.

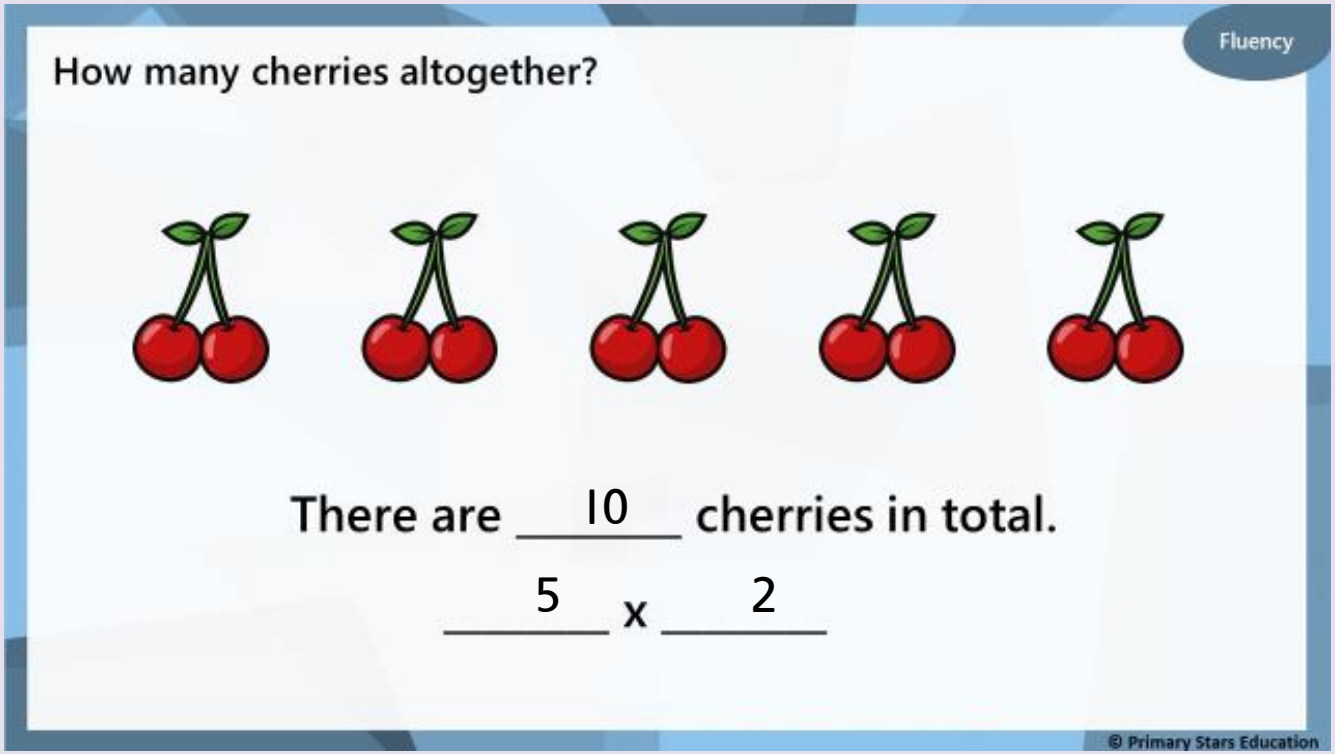

Write this on your white board.

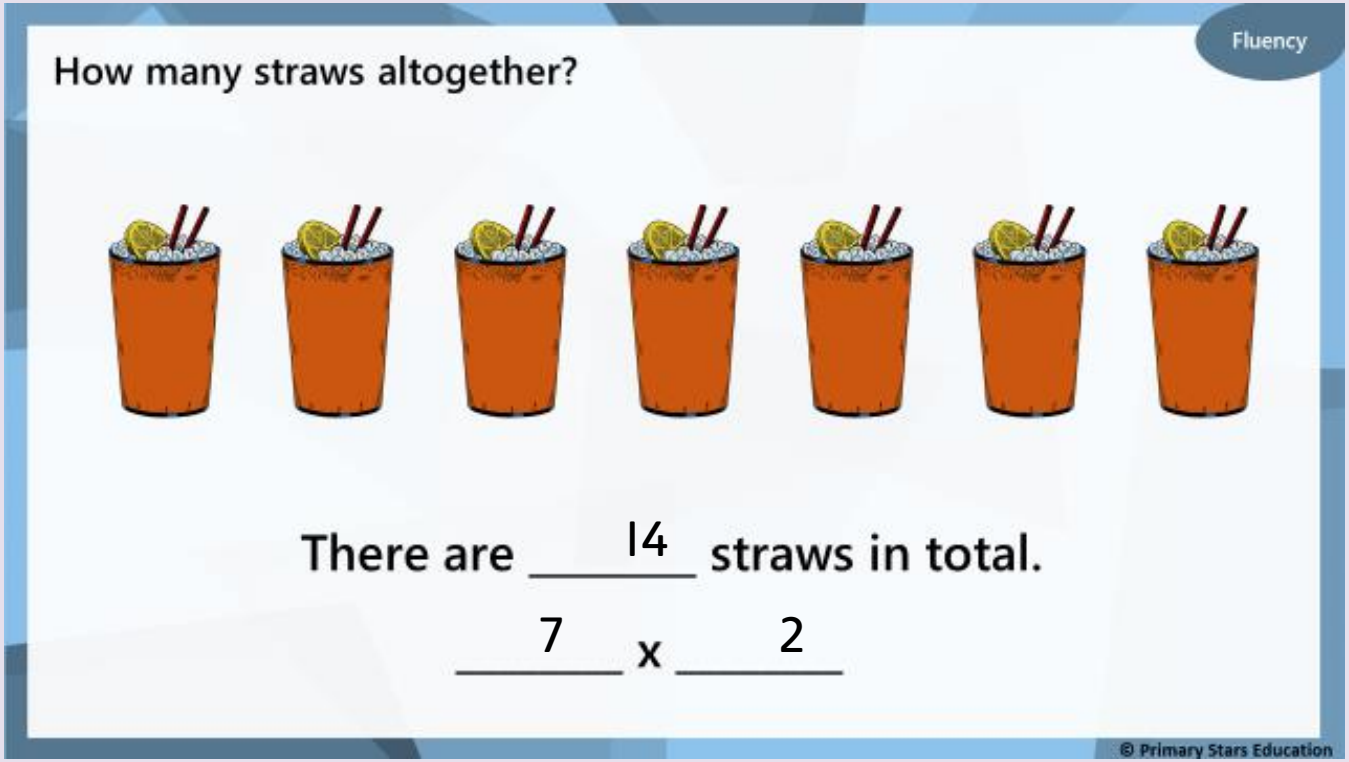

Fluency

Complete the number tracks.

2	4	6	8	10	12

8	10	12	14	16	18

14	16	18	20	22	24

10	12	14	16	18	20

© Primary Stars Education

Fluency

Match the number sentences to the correct answer.

8 x 2 =	12
5 x 2 =	20
6 x 2 =	14
10 x 2 =	16
7 x 2 =	10

© Primary Stars Education

Here is today's learning.

1 Count in 2s to calculate how many there are of each object.

a

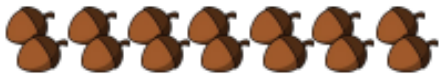

There are _____ acorns in total.

_____ x _____ = _____

b

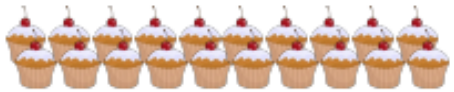

There are _____ cupcakes in total.

_____ x _____ = _____

c

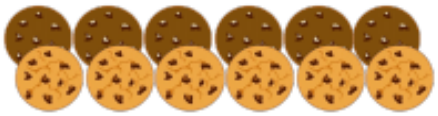

There are _____ cookies in total.

_____ x _____ = _____

d

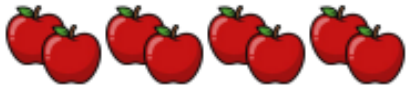

There are _____ apples in total.

_____ x _____ = _____

2 Complete the number tracks.

a

2	4		8		12

b

		16		20	

c

10		14			

d

	16			22	24

e

6					16

Fill the blanks.

a) 4 x _____ = 8

b) _____ x 2 = 20

c) 8 x 2 = _____

d) _____ x 2 = 10

Jack says that 10 x 2 = 22.

Is Jack correct?

Explain how you know. You may use equipment or pictures to help you.

_____

_____

Answers

a

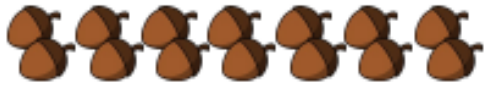

There are 14 acorns in total.

7 x 2 = 14

b

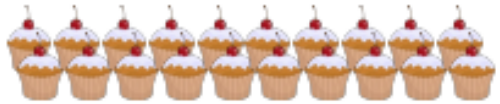

There are 20 cupcakes in total.

10 x 2 = 20

c

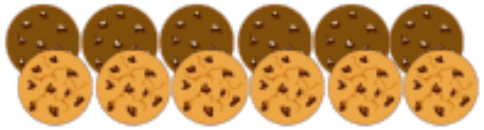

There are 12 cookies in total.

6 x 2 = 12

d

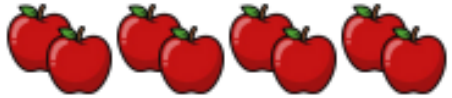

There are 8 apples in total.

4 x 2 = 8

2 Complete the number tracks.

a

2	4	6	8	10	12

b

12	14	16	18	20	22

c

10	12	14	16	18	20

d

14	16	18	20	22	24

e

6	8	10	12	14	16

Challenge

4 **a)** The answer is 12

What could the multiplication be?

_____

Compare answers with a partner.

© White Rose Maths 2019

Assembly

- **Watch Mrs Crittenden's assembly when the link comes through on School Dojo.**

Break
10.30-10.45am

- **Have a walk or play with some toys**
- **Have a drink of water and a fruit snack**

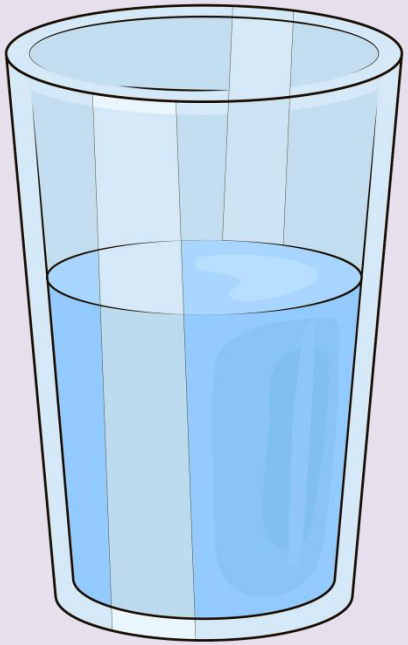

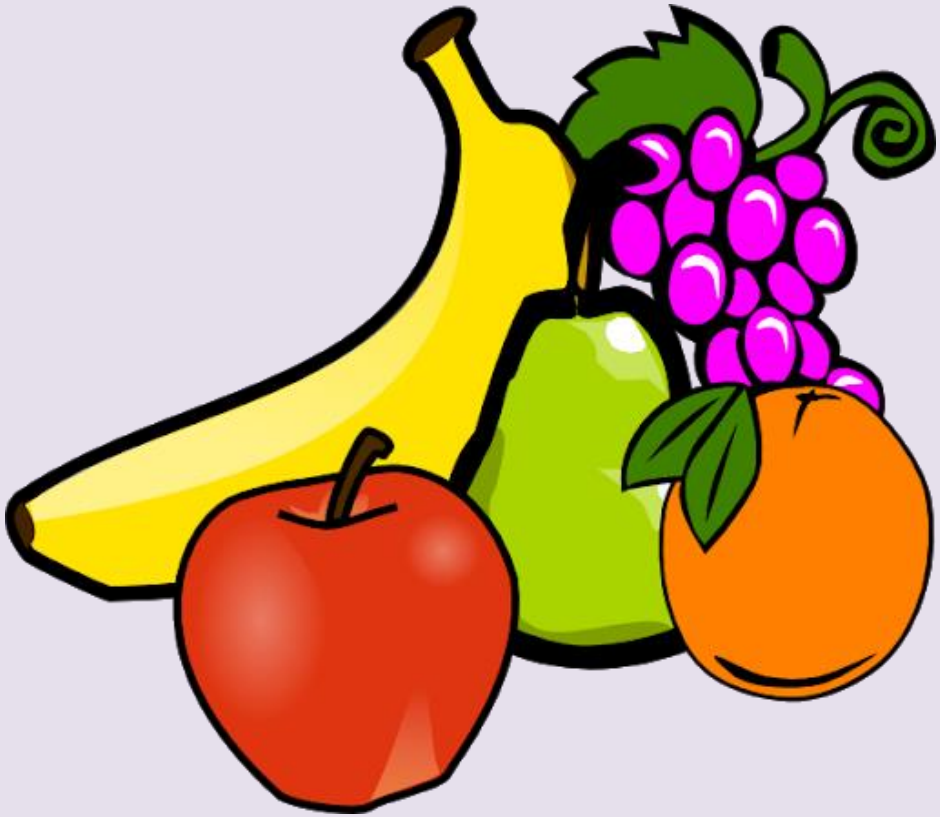

Zoom Call Check in 10.45-11am

- Hello Year 2 how are you doing today?
- Zoom link on parentmail

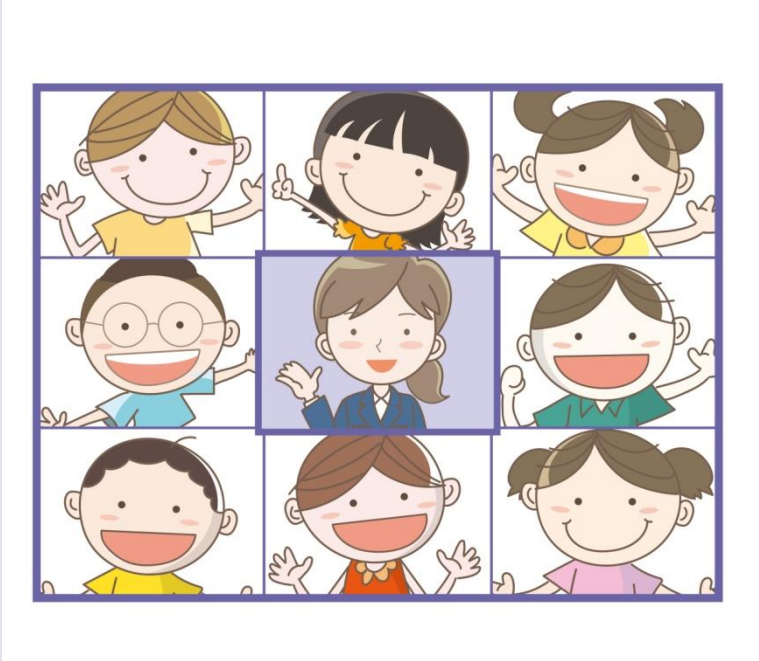

English
11am-12pm

English Input video :

Share recording with viewers:

https://us02web.zoom.us/rec/share/rtdqy7n_WLk-ty83qgGD_CGaawfa7AxBQ6xn-WxiuTtJAhn9JiUBciL_5-dWAFyS.HjTyZNbskEUuBxXS

Term 4

Monday 1st March 2021

WALT (we are learning to): use verbs

S2S (steps to success): I can

- say what verbs are
- give examples of verbs
- add ly to make adverbs

Log onto Education City

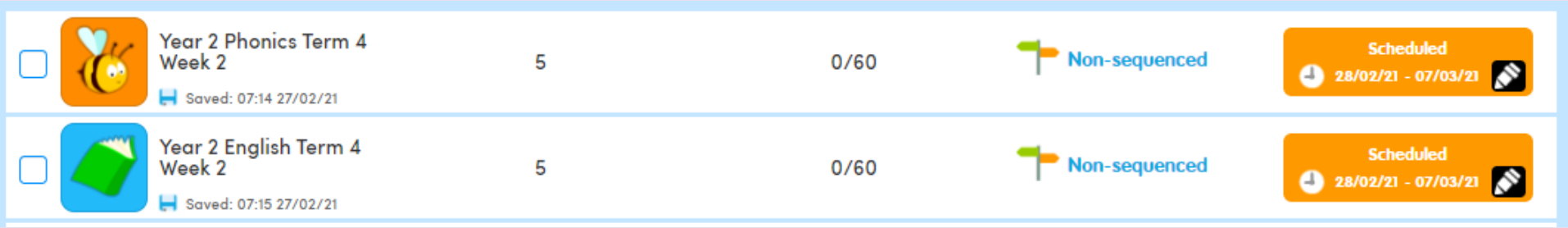

https://www.educationcity.com/

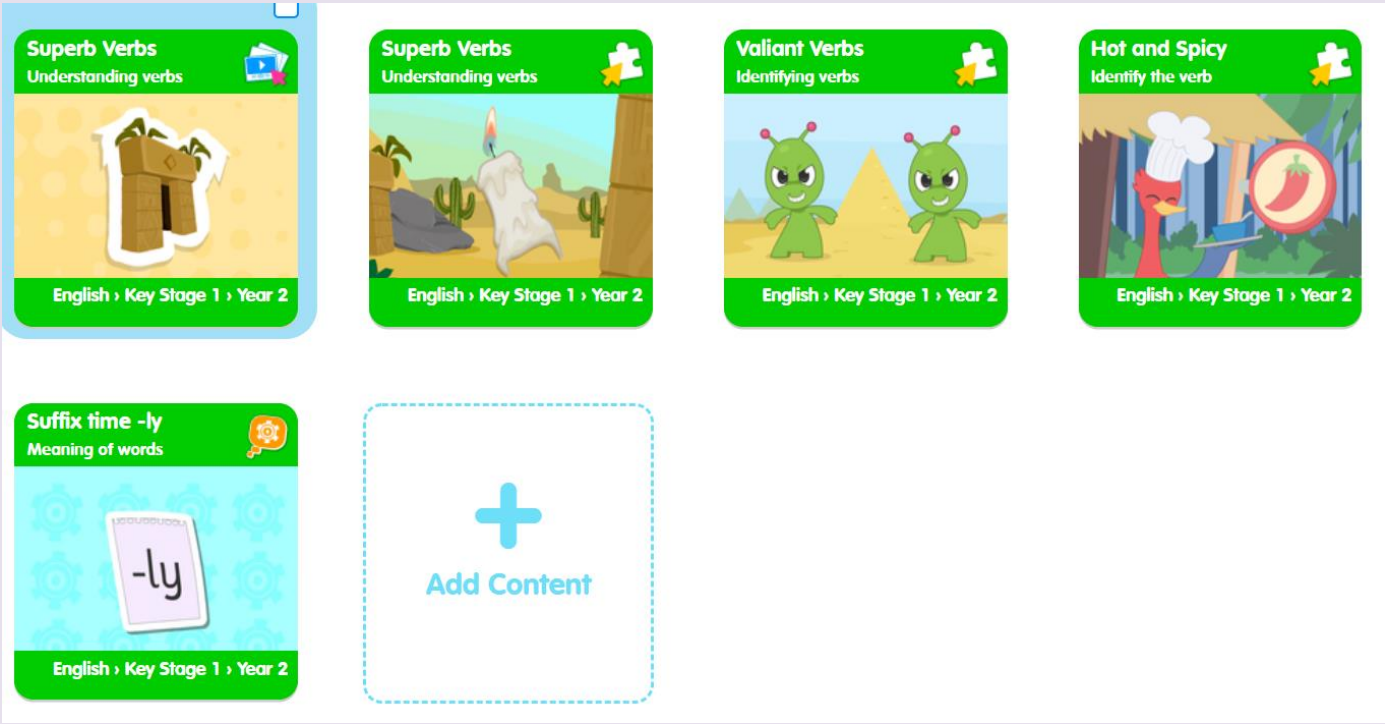

- Select English Term 4 week 2
- Then click on the activities to play them.

What is a verb?

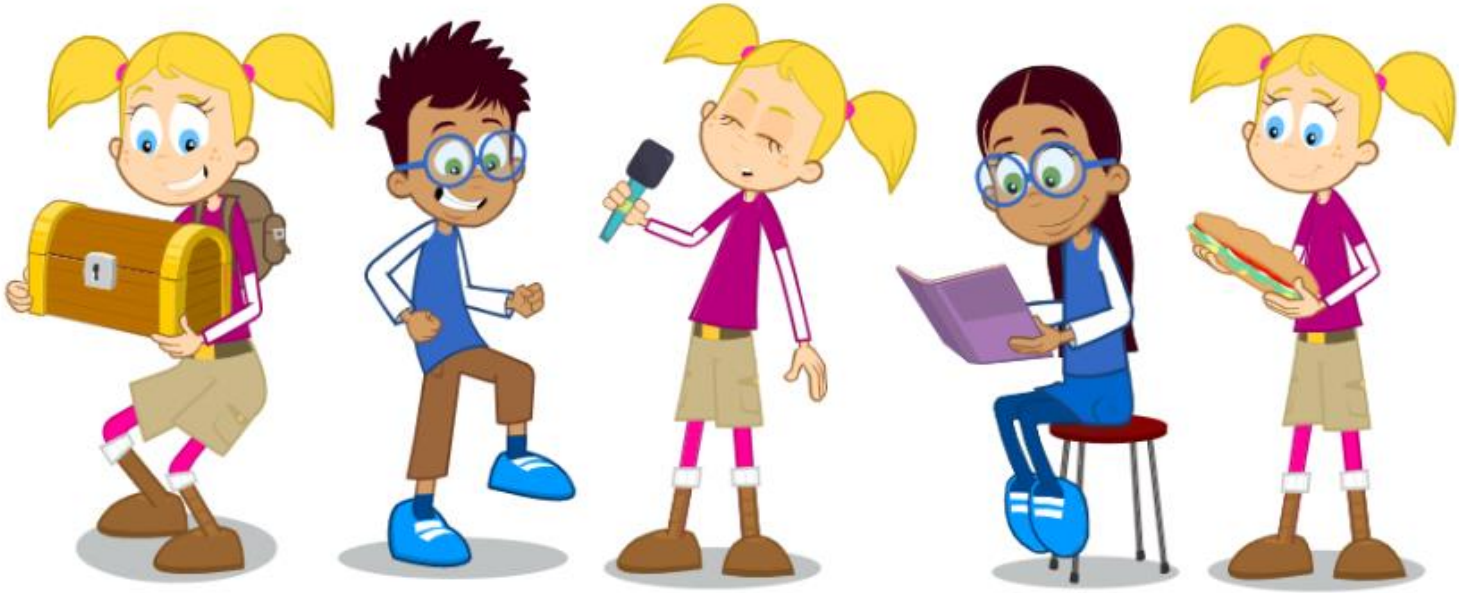

These are examples of verbs.

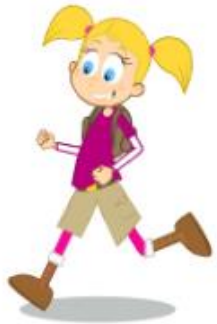

run

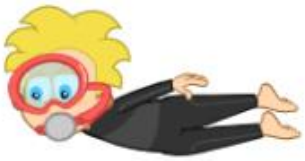

swims

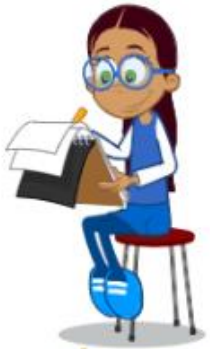

draws

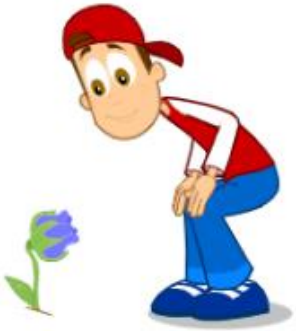

looking

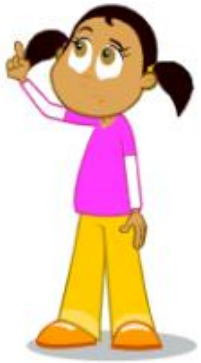

asked

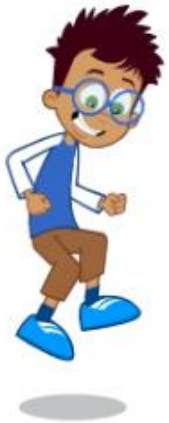

jump

Verbs can have different endings, but they are still verbs.

s	ing	ed
looks	looking	looked
jumps	jumping	jumped
asks	asking	asked

Verbs are really important and in every sentence.
You can have more than one verb in a sentence.

Verbs are in everything you read and everything you write. What verbs will you be using today?

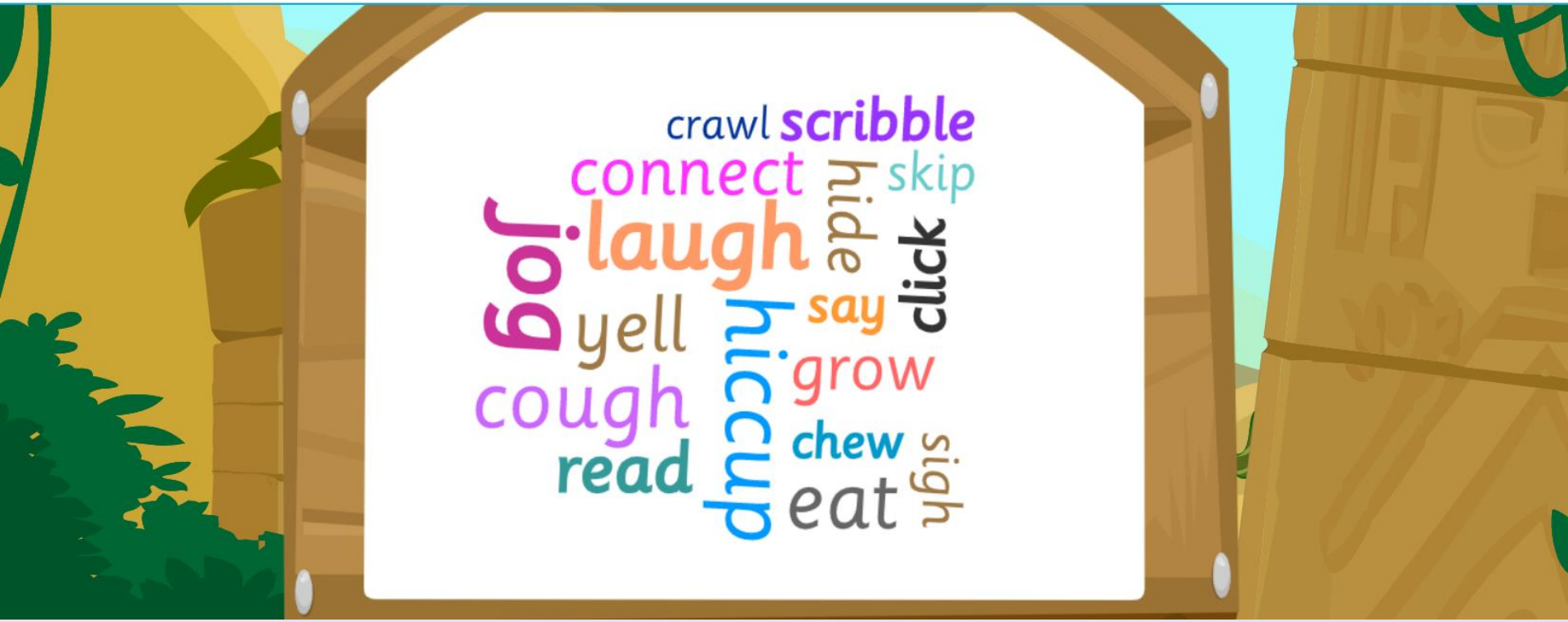

Words ending with ly are adverbs which add description to the verb.

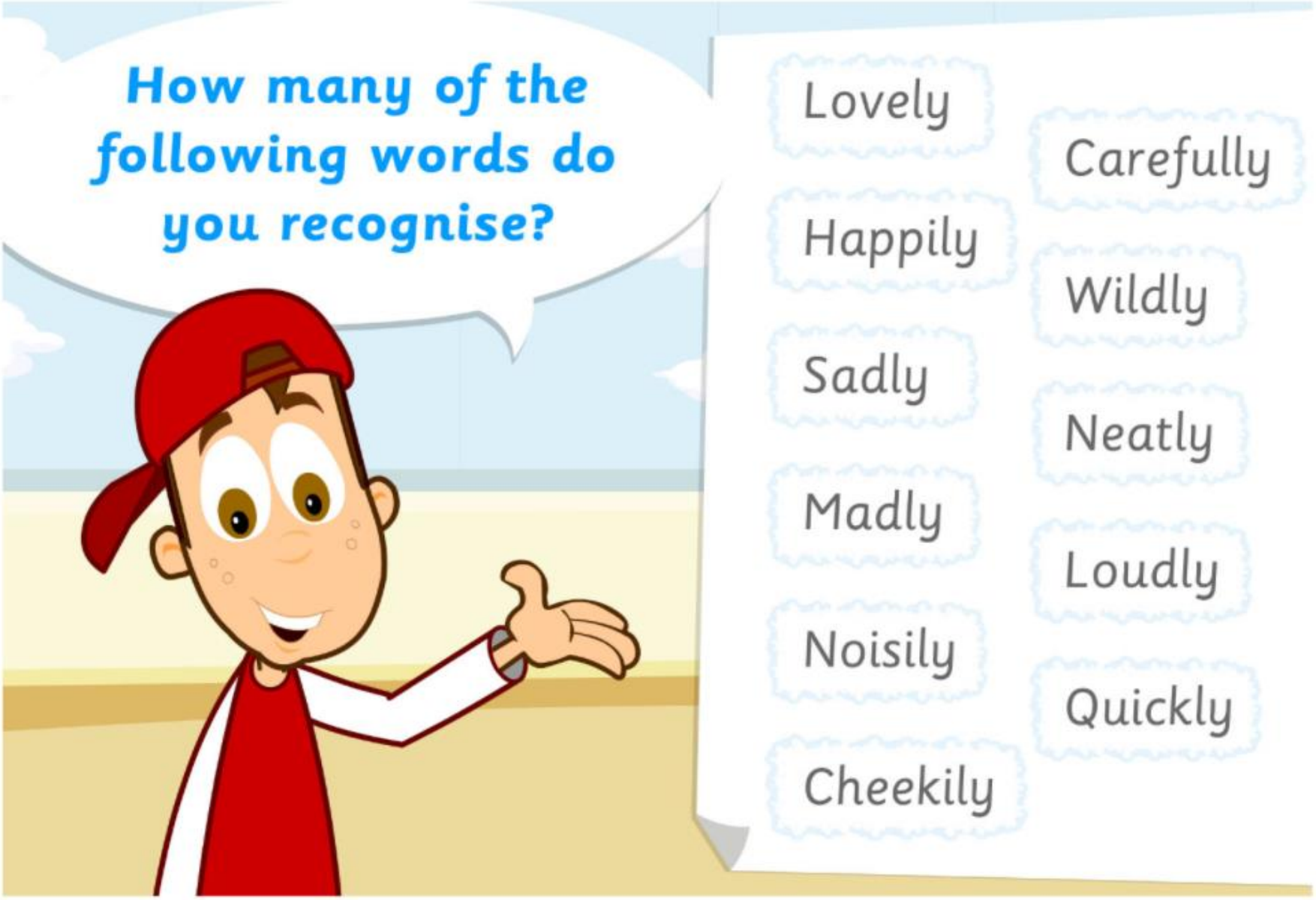

Tom plays happily with Sue

English Task

In your CGP text books

Complete Pages 4, 5 Verbs

Challenge 36 & 37 adding y & ly

Verbs

Verbs are **doing** and **being** words. push kiss am chase

The verb needs to **match** the **person** doing the action. → I **wait** here. He **waits** here.

① **Circle** the **verb** in each sentence below.

I talk to my gran. Dad runs every day.

She opens the door. I see my friends. We build a den.

②

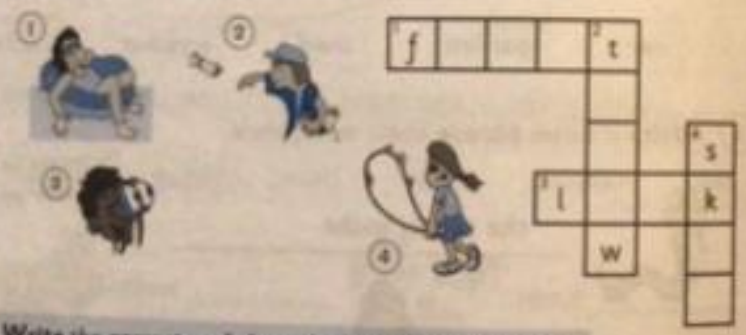

Use the **pictures** to **fill in** the crossword with **verbs**.

③ **Write** the **correct verb** from the boxes to fill the gaps.

go goes He _____ to the shops.

has have She _____ one sister.

is are They _____ six years old.

"I can identify and use **verbs**."

ing Verbs

Verbs with **ing** on the end show that something **is happening**, or **was happening**.

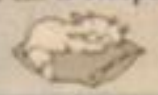

The cat **is sleeping**.

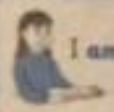

I **am reading**.

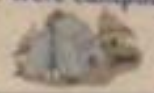

We **were camping**.

① **Draw lines** to complete these sentences with **ing verbs**.

My brother	are playing	an apple.
The girls	am eating	television.
I	is watching	outside.

② Write out these **ing verbs**.

miss + ing → missing call + ing → _____

cry + ing → _____ end + ing → _____

ask + ing → _____ fall + ing → _____

③ **Add ing** to these **verbs** then use them to **complete** the sentences.

buzz The bees are _____ around the flower.

sing I was _____ about fractions last week.

learn We are _____ a song about summer.

"I can identify and use **ing verbs** in a sentence."

Adding y

You can add **y** to some words to make **adjectives**.
Use the same rules as adding **ed**.

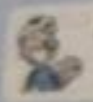

dirt + y
dirty

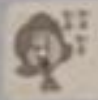

noise + y
noisy

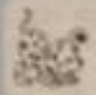

spot + y
spotty

1 **Draw lines** to show **how** to add a **y** to the end of these words.

shine itch **just add y** dust scare

nut **remove the e, then add y** luck

ice **double the last letter, then add y** fun

2 **Add** a **y** to the end of the words in the **box** to describe the pictures.

breeze sun storm

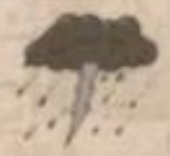

_____

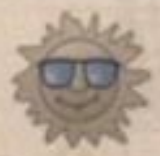

_____

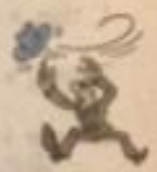

_____

3 **Add y** to these words.

taste greed run salt

_____ _____ _____ _____

"I can add the letter **y** to the end of words."

© CGP — Not to be photocopied

Adding ly

You can add **ly** to some words to make **adverbs**.
If a word already ends in **y**, change the **y** to an **i**, then add **ly**.

tight + ly

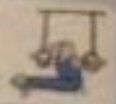

He holds on tightly.

hungry + ly

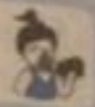

She eats hungrily.

1

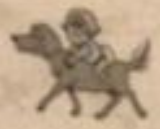

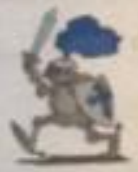

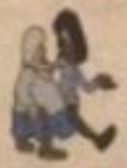

Add ly to the words in the boxes to **complete** the sentences.

nice Molly plays _____ with Bob.

brave The knight fought _____.

kind Afia _____ helps the woman.

2 **Circle** the words that are spelt **correctly**.
Write out the **wrong** words so they are correct.

badly closely _____

heavyly lazyly _____

easyly slowly _____

"I can add **ly** to the end of words."

© CGP — Not to be photocopied

Lunch

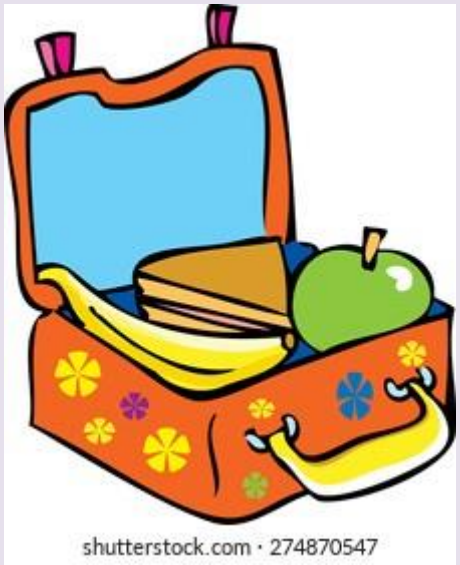

12-1pm

- **Have a walk, draw a picture or play with some toys**
- **What will you eat for lunch today?**

Reading and Story time
1-1.30pm

- Own independent Reading 1pm-1.15pm
- Follow the link below and listen to a story.
- Owl Babies
- https://vimeo.com/55971653

Science

1:30-2.30pm

- Follow the link below to the interactive lesson on materials.
- https://classroom.thenational.academy/lessons/which-material-is-the-stretchiest-c9jp8e

- **Lesson 3 (Our 2nd lesson)**
- **Which material is stretchiest?**
- Follow the lesson and complete the tasks.
- What you have learnt today about Materials?
- There is also a start and end quiz too.

Wb 1.3.21 Science

WALT investigate

S2S I can

- say what elasticity is
- test elasticity
- order objects by elasticity

least stretchy

stretchiest

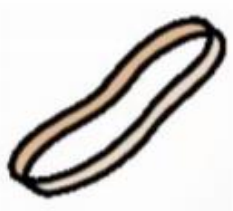

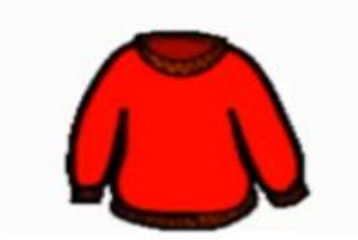

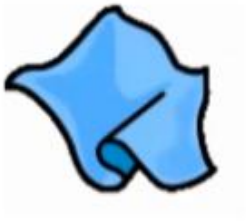

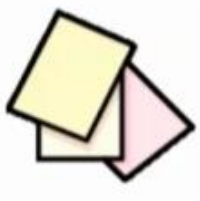

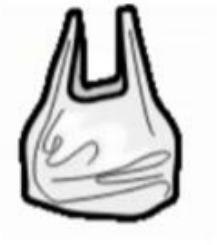

Cut out the pictures and put them in the right order, from least stretchy to stretchiest.

Times tables Maths

- Times tables Coconut multiples
- click here 1
- week 1: x2 x5 x10

Home time
3pm

- I hope you had a wonderful day ☺
- Enjoy your time at home
- Thank you for sending your learning on Class Dojo.

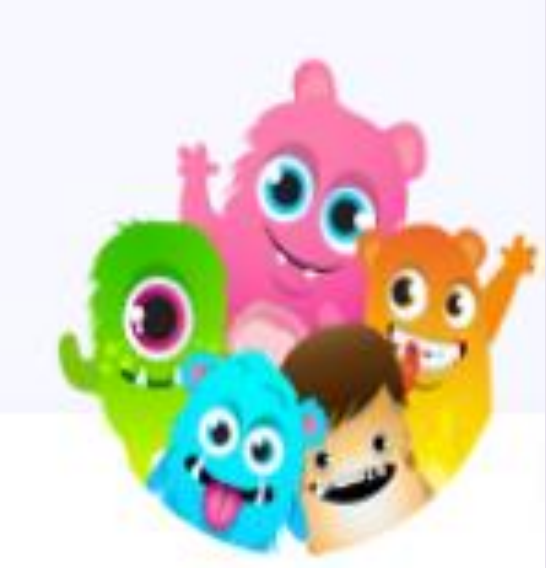

- See you tomorrow

- Year 2 Team ☺