Wb 1.3.21 maths Lesson 2

WALT: use our multiplication skills

S2S I can

- recognise when I can multiply
- say my five times table
- use my five times table to solve problems

1 Count in 5s to calculate how many in total.

a

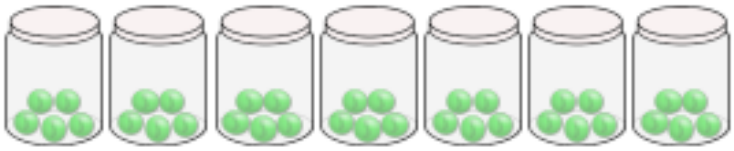

_____ x 5 = _____

b

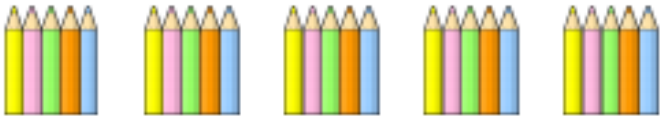

_____ x 5 = _____

c

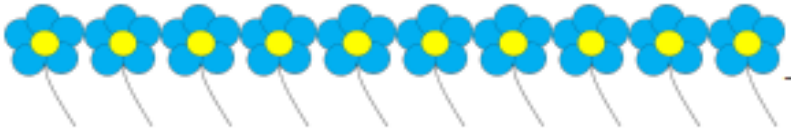

_____ x 5 = _____

d

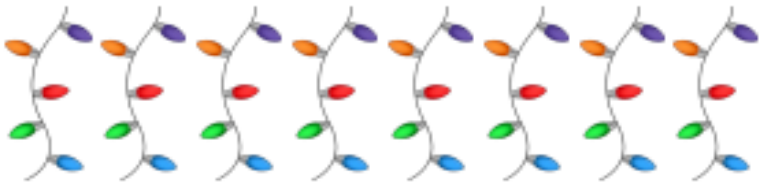

_____ x 5 = _____

e

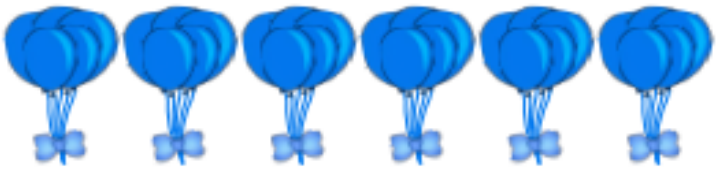

_____ x 5 = _____

2

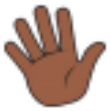

Answer the following questions.

a) How many hands are there if there are 25 fingers? _____ x 5 = 25

b) How many hands are there if there are 35 fingers? _____ x 5 = 35

c) How many hands are there if there are 15 fingers? _____ x 5 = 15

d) How many hands are there if there are 45 fingers? _____ x 5 = 45